Valentine's Day - Tally Marks

Name _____

Score _____

VD:14

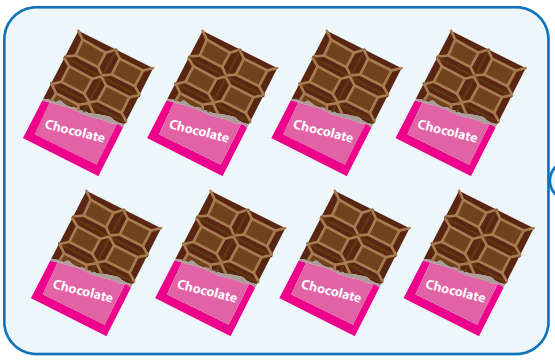

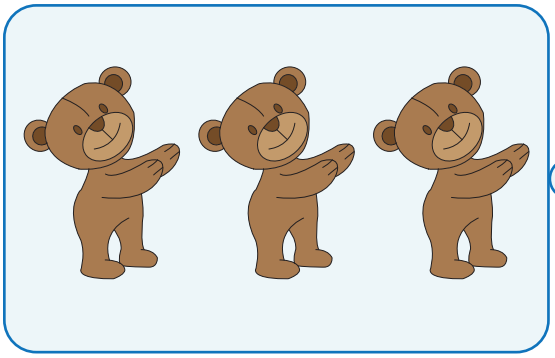

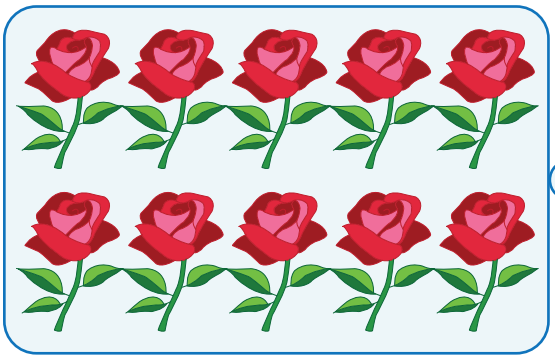

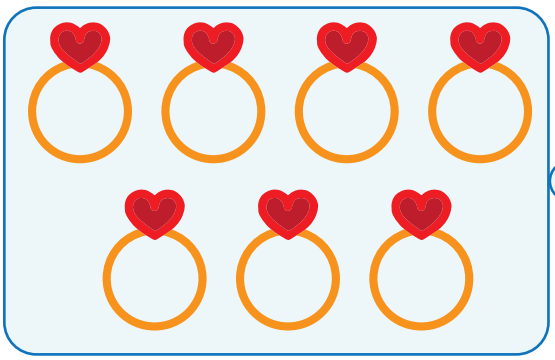

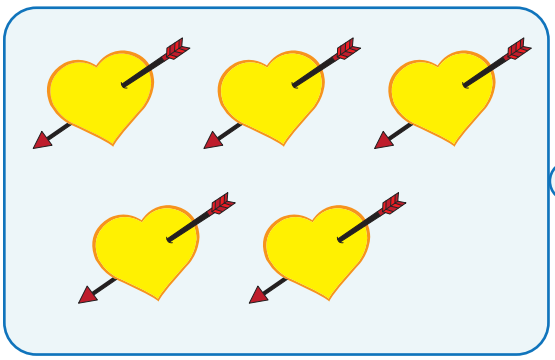

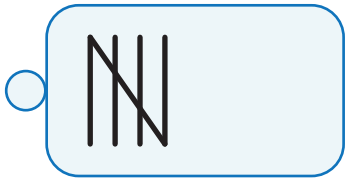

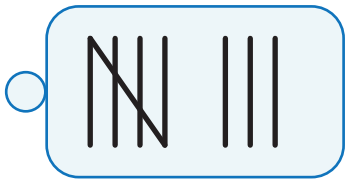

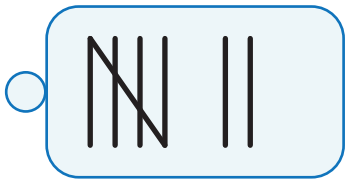

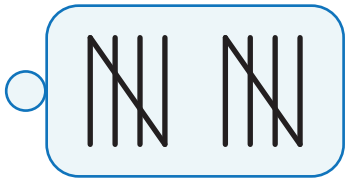

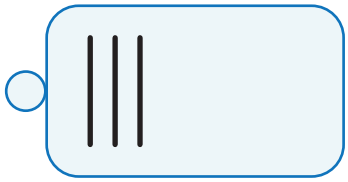

Count the number of pictures and match them with the tally marks.

Valentine's Day - Tally Marks

Name _____

Score _____

Answer key

VD:14

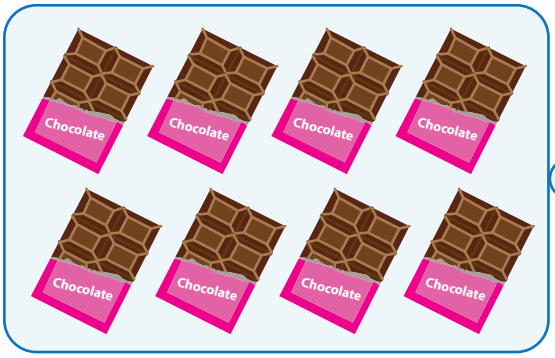

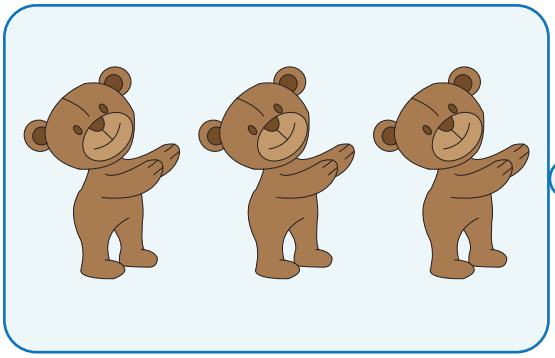

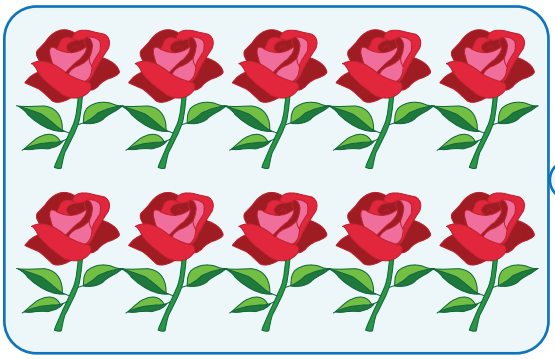

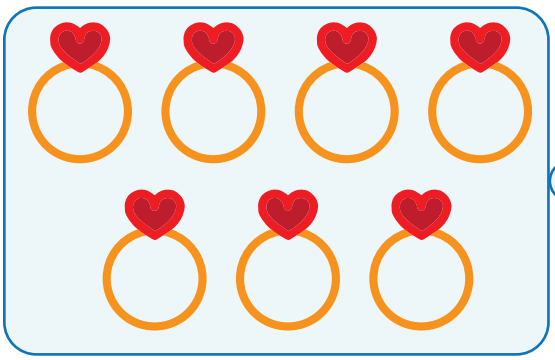

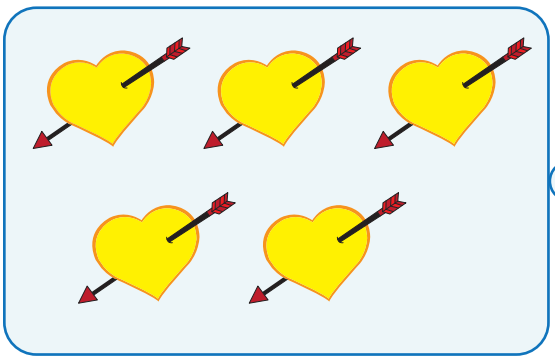

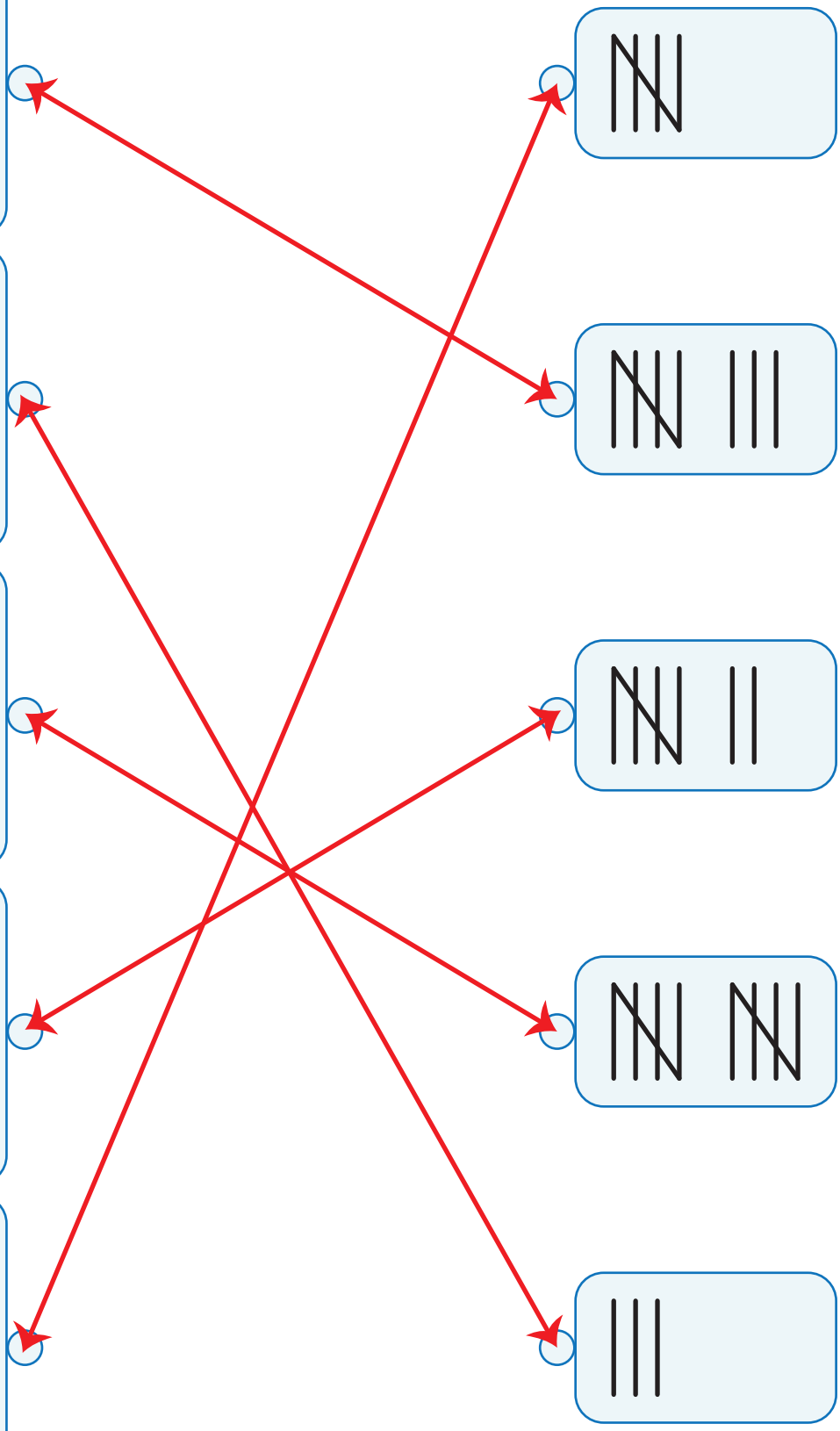

Count the number of pictures and match them with the tally marks.