Valentine's Day - Missing Numbers

Name _____

Score _____

VD:09

Fill in the missing numbers in each problem.

1)

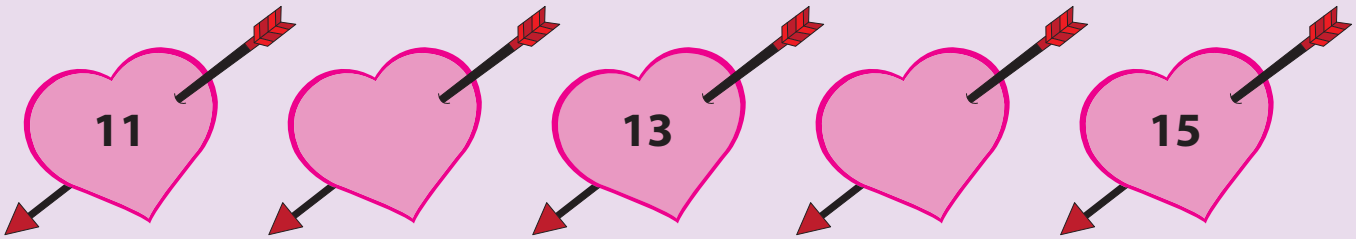

2)

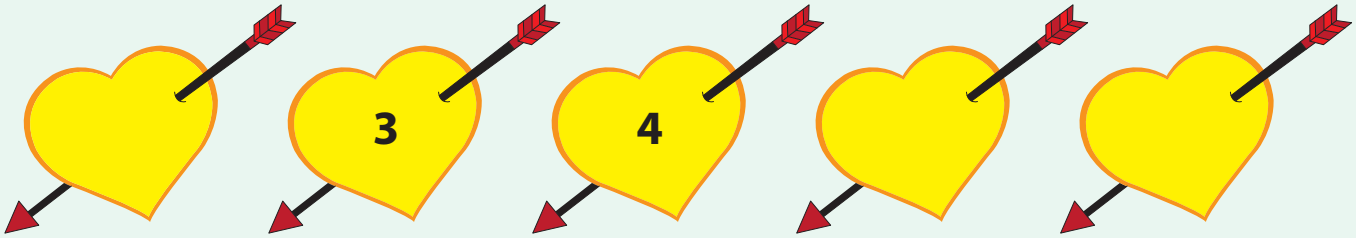

3)

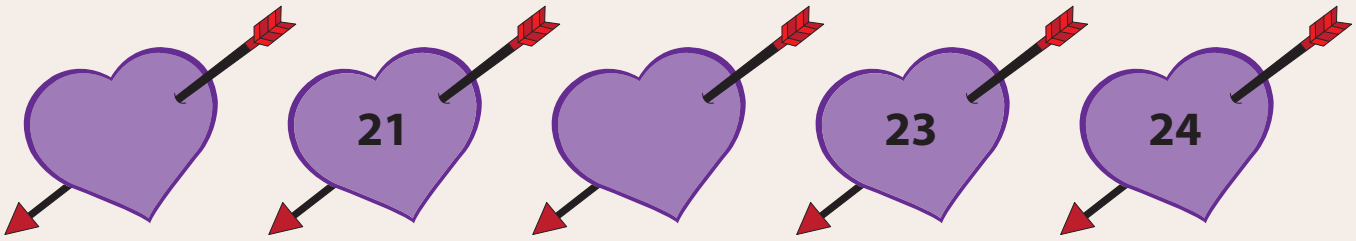

4)

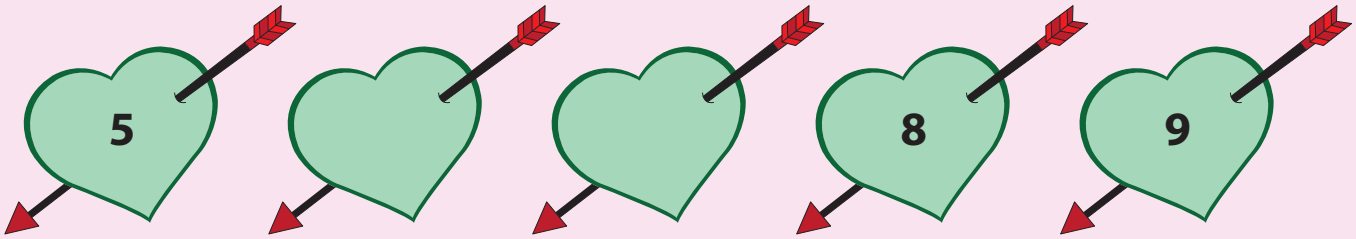

5)

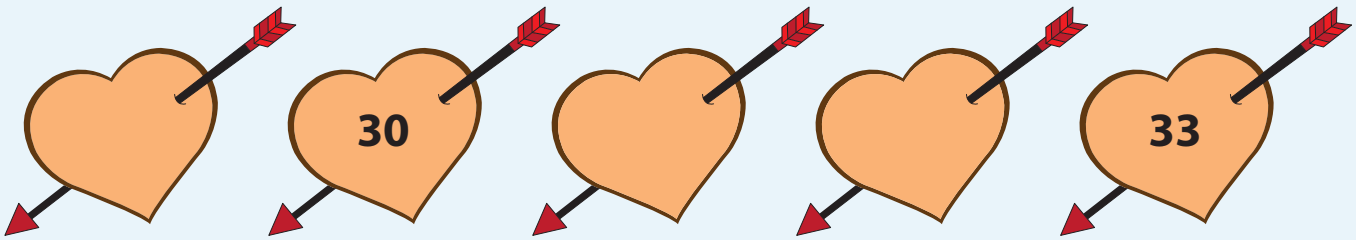

Valentine's Day - Missing Numbers

Name _____

Score _____

Answer key

VD:09

Fill in the missing numbers in each problem.

1) 11 12 13 14 15

2) 2 3 4 5 6

3) 20 21 22 23 24

4) 5 6 7 8 9

5) 29 30 31 32 33