TYPES OF FRACTIONS

Name _____

Score _____

TF:08

Represent the colored part using fractions and check what fractions they are.
(Hint: Mixed fractions can be converted into improper fractions)

Shapes	Proper Fractions	Improper Fractions	Mixed Fractions
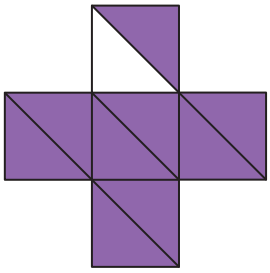	$\frac{9}{10}$		
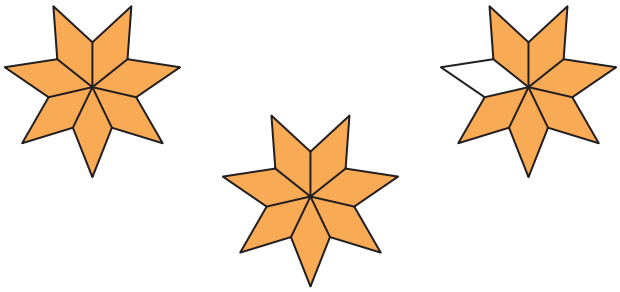			
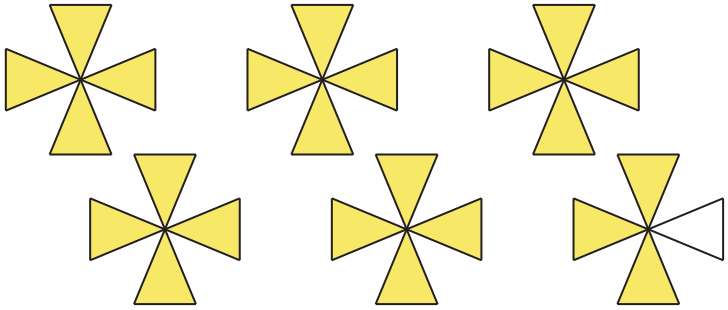			
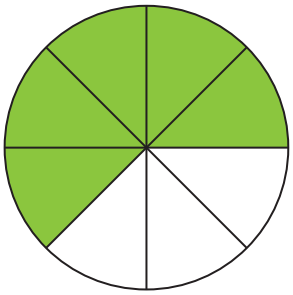			
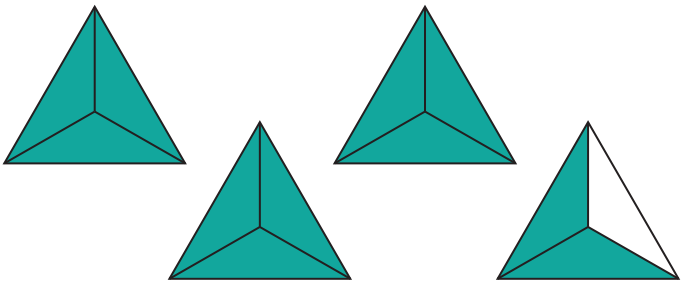			

TYPES OF FRACTIONS

Name _____

Score _____

Answer key

TF:08

Represent the colored part using fractions and check what fractions they are.
(Hint: Mixed fractions can be converted into improper fractions)

Shapes	Proper Fractions	Improper Fractions	Mixed Fractions
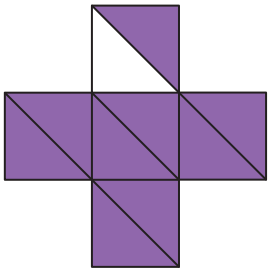	$\frac{9}{10}$		
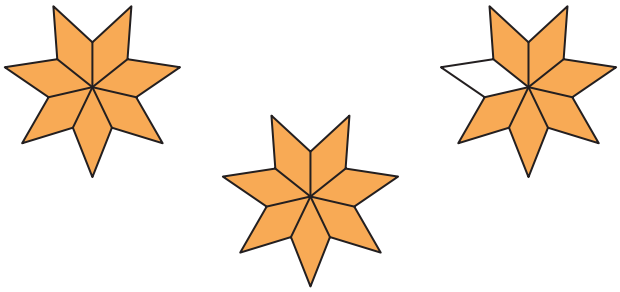		$\frac{20}{7}$	$2\frac{6}{7}$
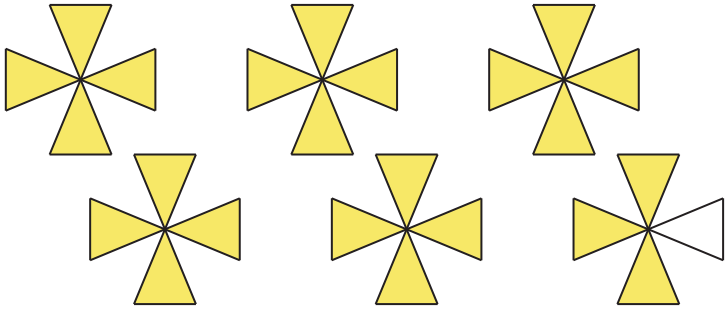		$\frac{23}{4}$	$5\frac{3}{4}$
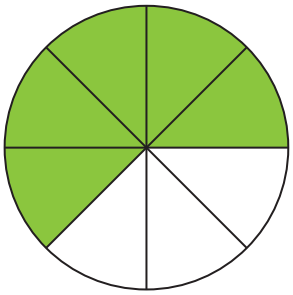	$\frac{5}{8}$		
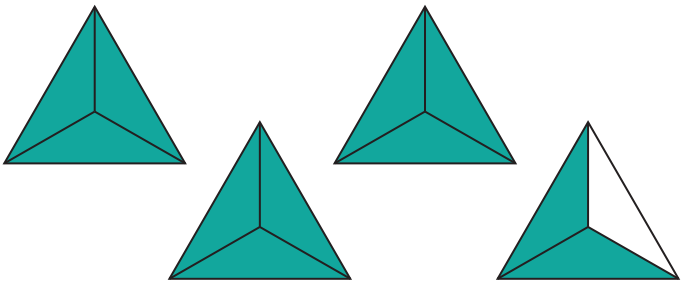		$\frac{11}{3}$	$3\frac{2}{3}$