TYPES OF FRACTIONS

Name _____

Score _____

TF:07

Represent the colored part using fractions and check what fractions they are.
(Hint: Mixed fractions can be converted into improper fractions)

Shapes	Proper Fractions	Improper Fractions	Mixed Fractions
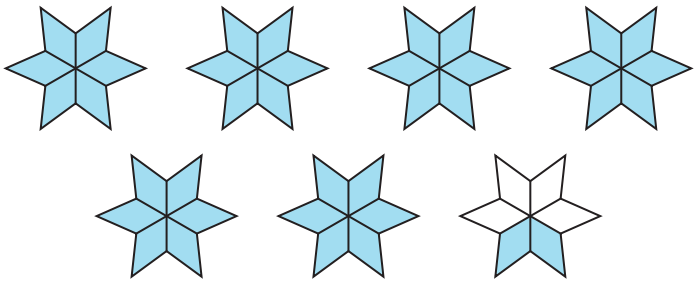		$\frac{38}{6}$	$6\frac{2}{6}$
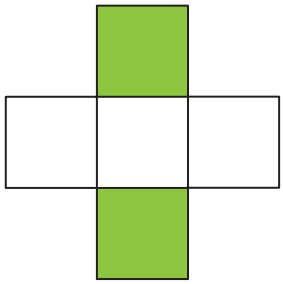			
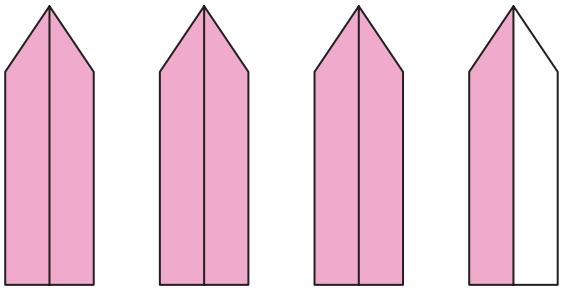			
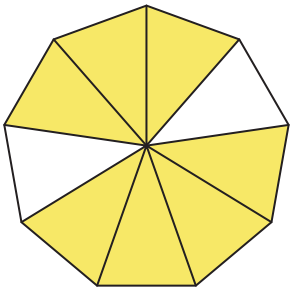			
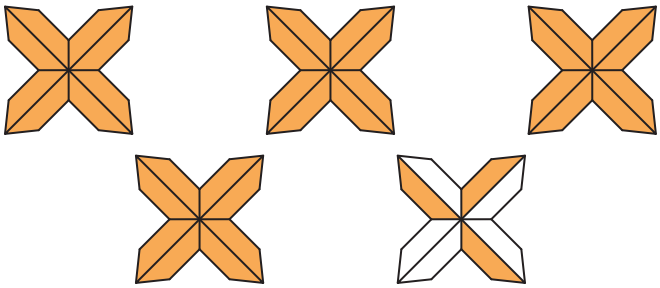			

TYPES OF FRACTIONS

Name _____

Score _____

Answer key

TF:07

Represent the colored part using fractions and check what fractions they are.
(Hint: Mixed fractions can be converted into improper fractions)

Shapes	Proper Fractions	Improper Fractions	Mixed Fractions
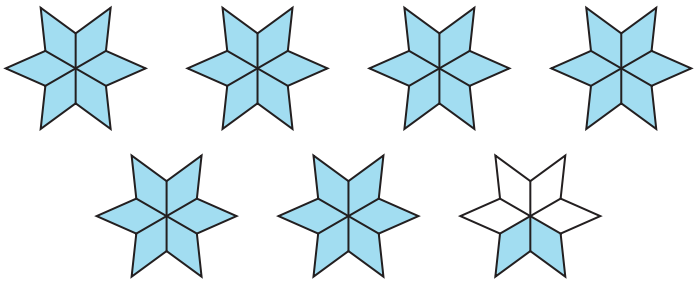		$\frac{38}{6}$	$6\frac{2}{6}$
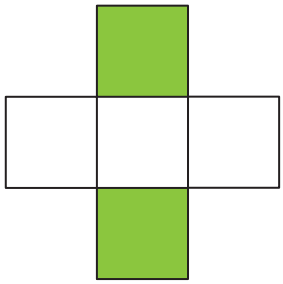	$\frac{2}{5}$		
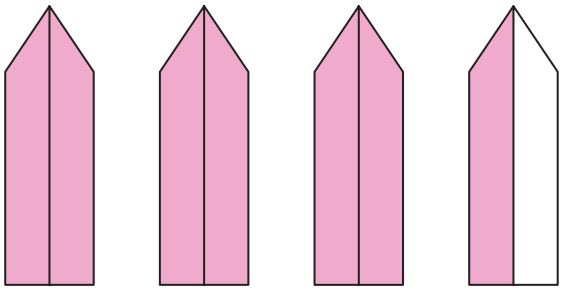		$\frac{7}{2}$	$3\frac{1}{2}$
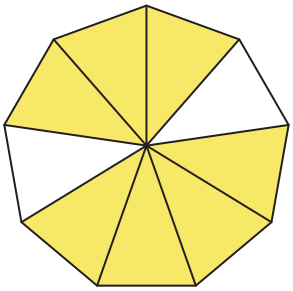	$\frac{7}{9}$		
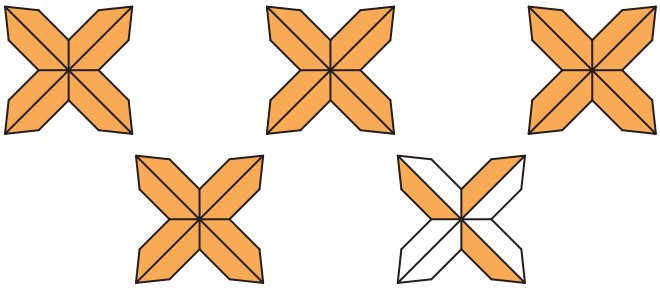		$\frac{35}{8}$	$4\frac{3}{8}$