FACES, VERTICES & EDGES

Name _____

Score _____

TD30

Write all the possible answer.

Shapes	Names	Faces	Vertices	Edges
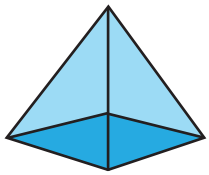				
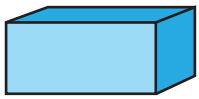				
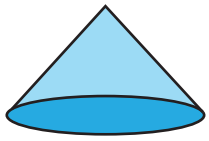				
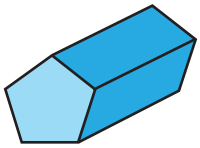				
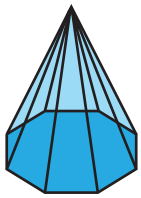				

FACES, VERTICES & EDGES

Name _____

Score _____

Answer key

TD30

Write all the possible answer.

Shapes	Names	Faces	Vertices	Edges
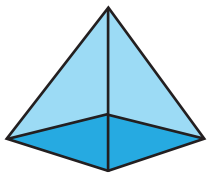	Square pyramid	5	5	8
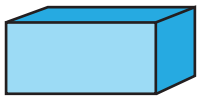	Cuboid	6	8	12
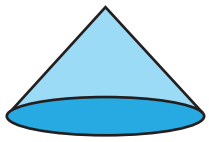	Cone	1	1	1
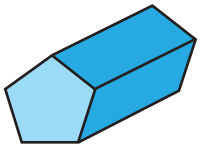	Pentagonal prism	7	10	15
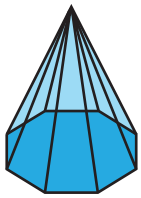	Octagonal pyramid	9	9	16