FACES, VERTICES & EDGES

Name _____

Score _____

TD29

Write all the possible answer.

Shapes	Names	Faces	Vertices	Edges
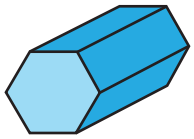				
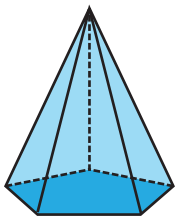				
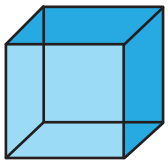				
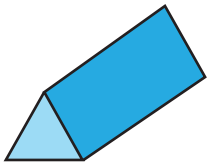				
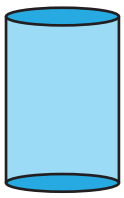				

FACES, VERTICES & EDGES

Name _____

Score _____

Answer key

TD29

Write all the possible answer.

Shapes	Names	Faces	Vertices	Edges
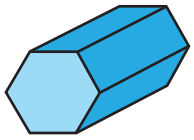	Hexagonal prism	8	12	18
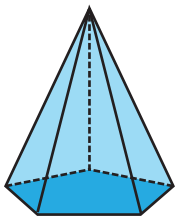	Pentagonal pyramid	6	6	10
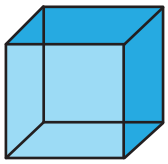	Cube	6	8	12
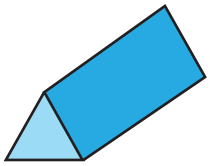	Triangular prism	5	6	9
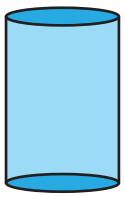	Cylinder	2	No	2