Turkey Addition

Name _____

Score _____

TD:13

Look at each turkey and find the sum.

1)

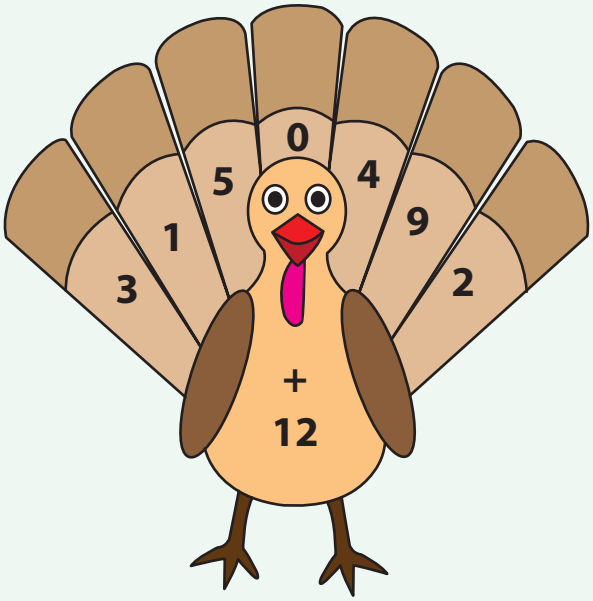

2)

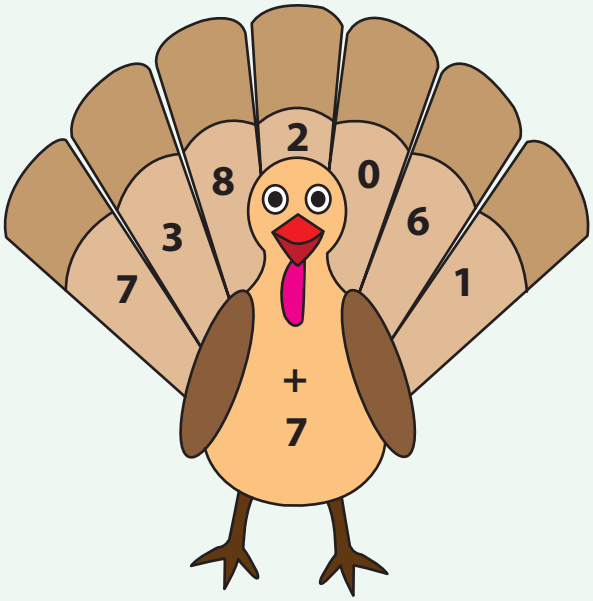

3)

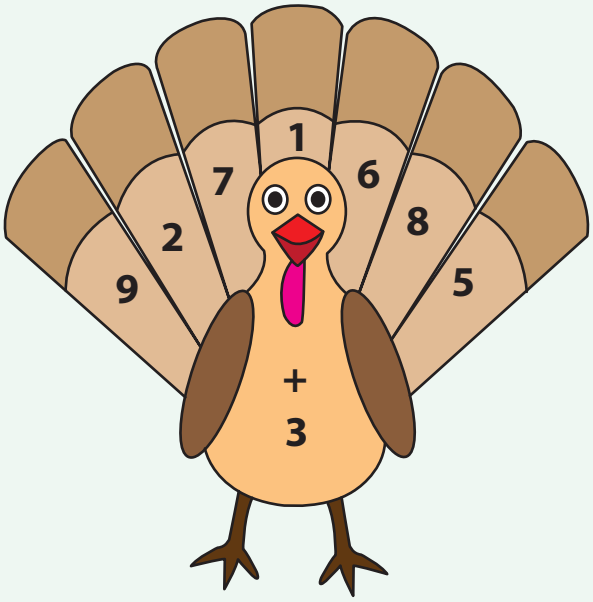

4)

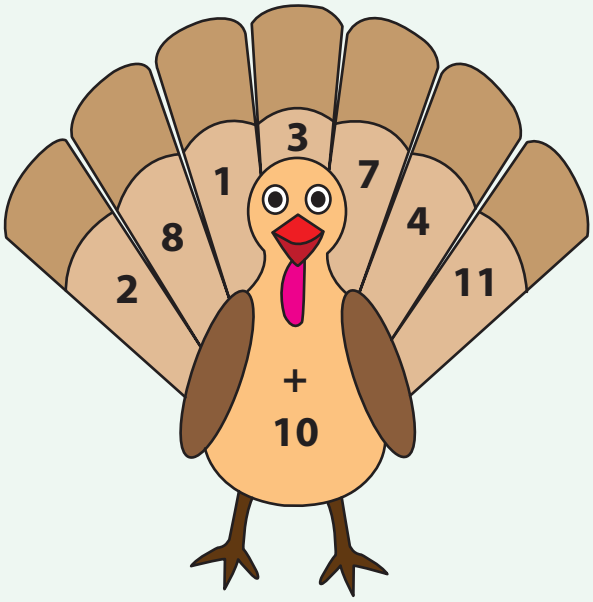

Turkey Addition

Answer key

Name _____

Score _____

TD:13

Look at each turkey and find the sum.

1)

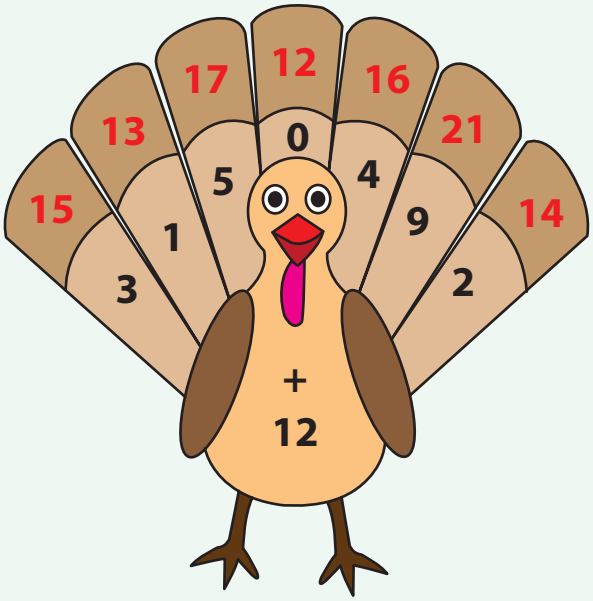

2)

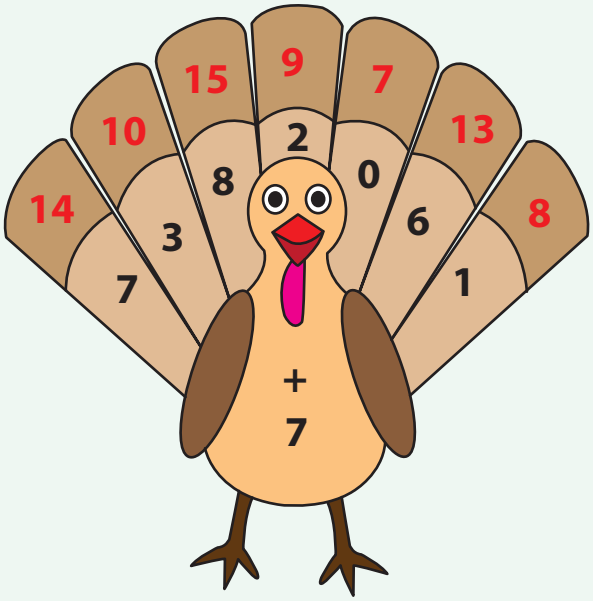

3)

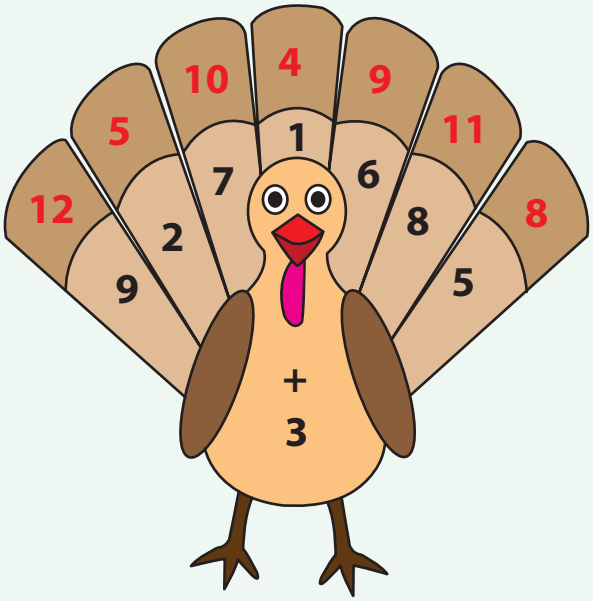

4)

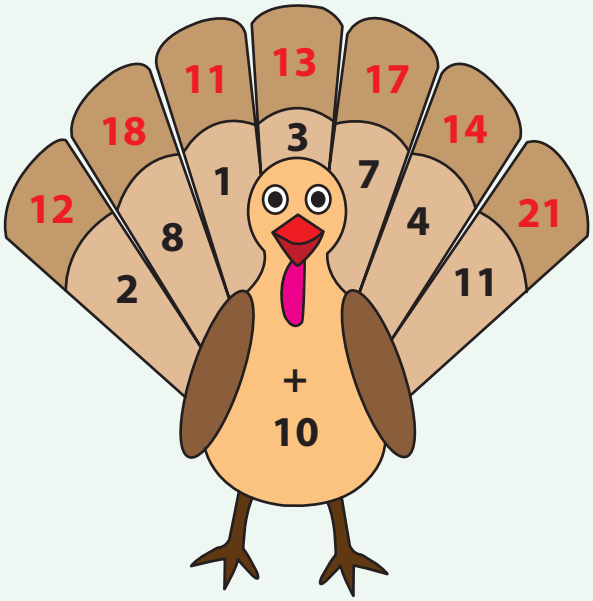