Counting Pictures

Name _____

Score _____

TD:07

Count the pictures and circle the number.

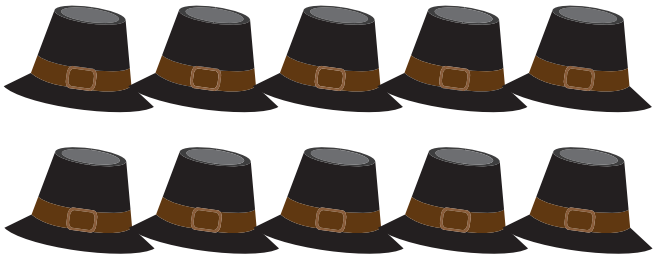

12 10 11

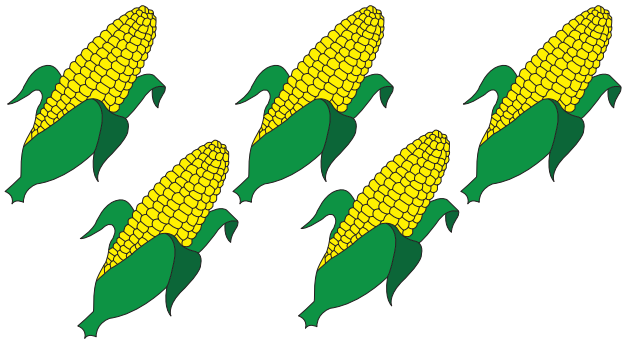

4 6 5

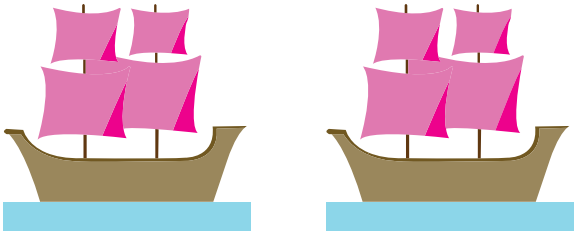

2 5 3

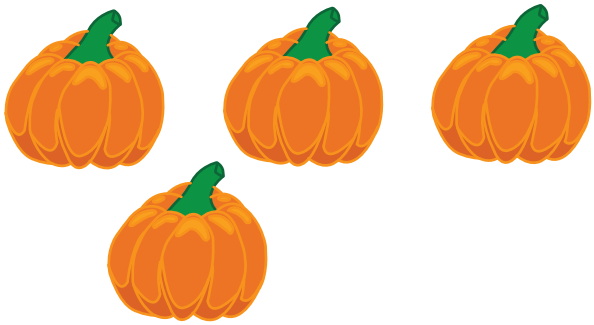

5 4 8

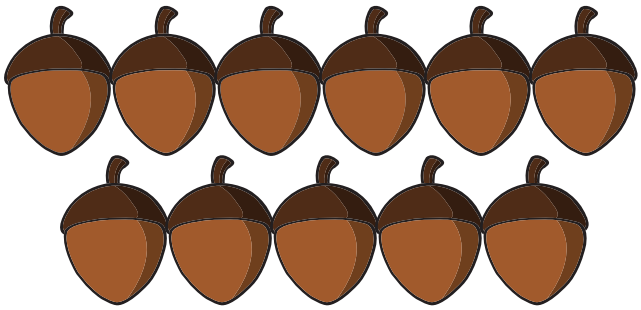

10 13 11

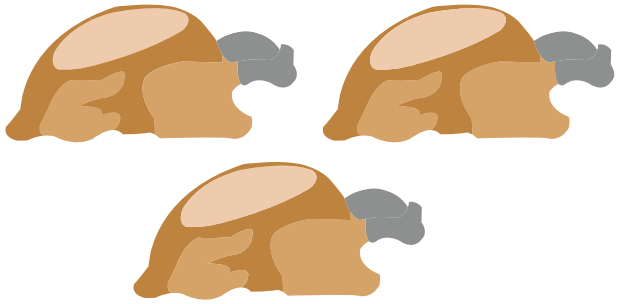

3 1 2

Counting Pictures

Answer key

Name _____

Score _____

TD:07

Count the pictures and circle the number.

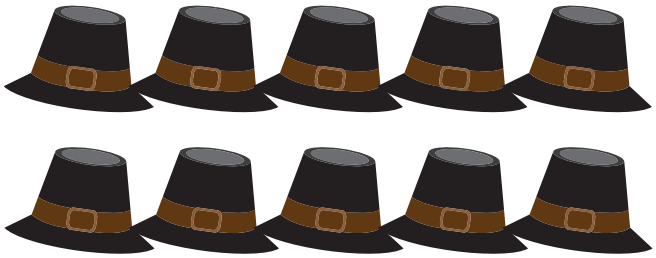

12 **10** 11

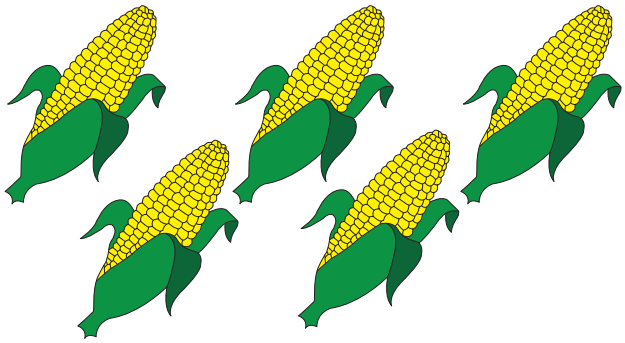

4 6 **5**

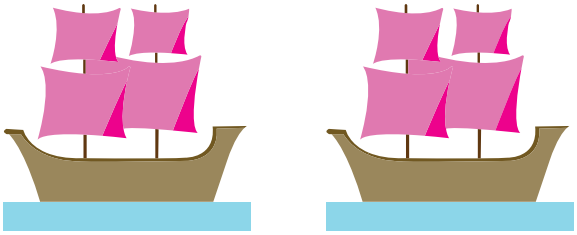

2 5 3

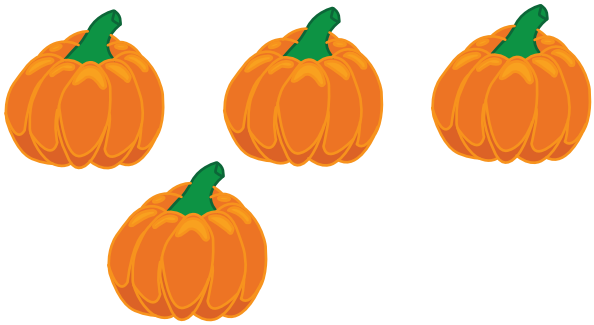

5 **4** 8

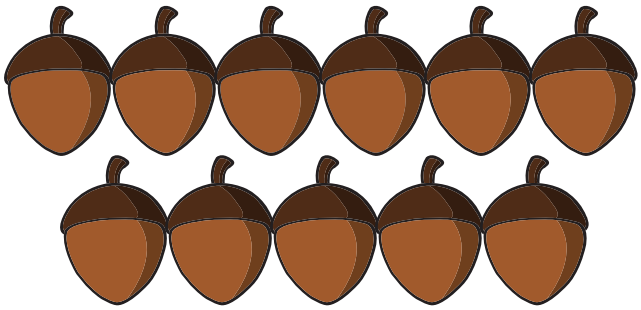

10 13 **11**

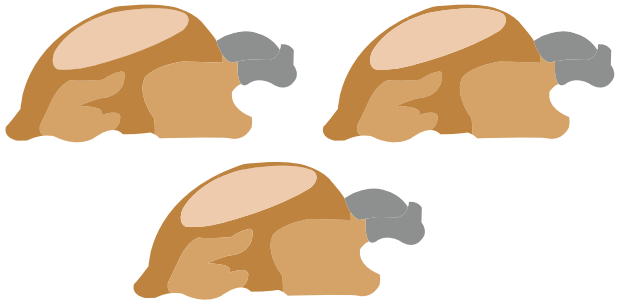

3 1 2