SYMMETRY

Name _____

Score _____

SY:10

Draw the lines of symmetry for the objects shown below.

1)

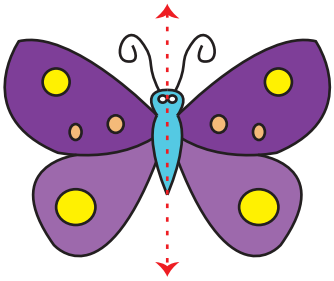

2)

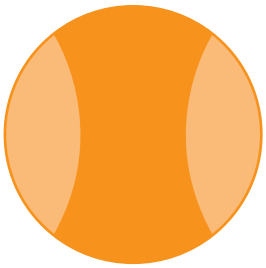

3)

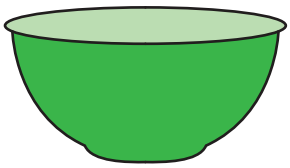

4)

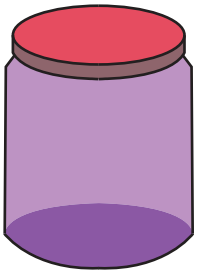

5)

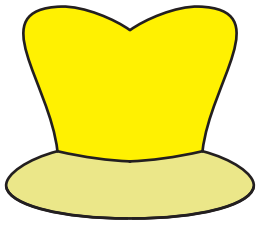

6)

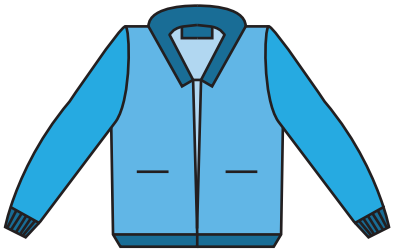

7)

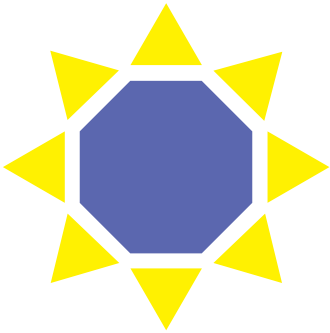

8)

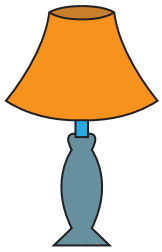

SYMMETRY

Name _____

Score _____

Answer key

SY:10

Draw the lines of symmetry for the objects shown below.

1)

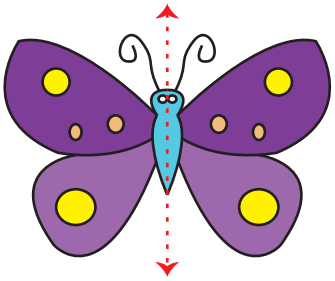

2)

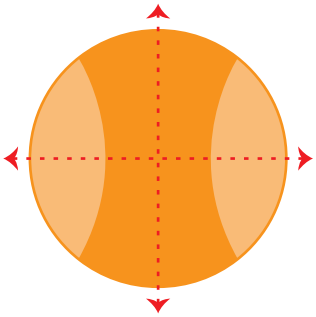

3)

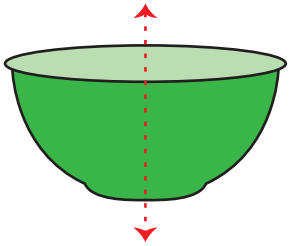

4)

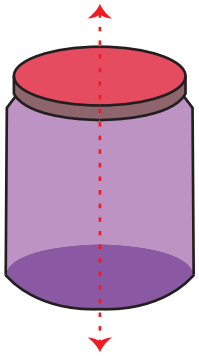

5)

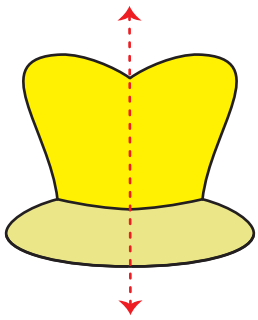

6)

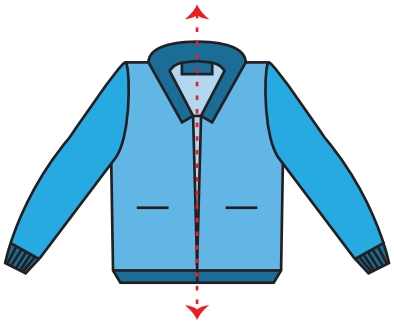

7)

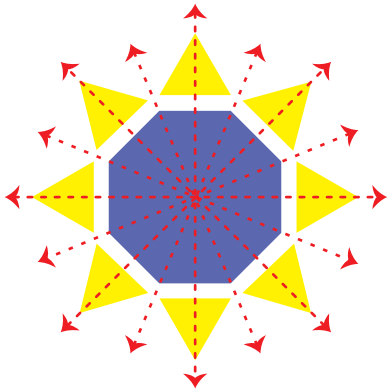

8)

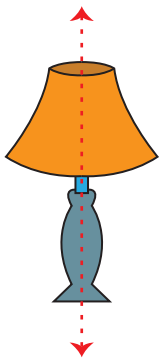