SYMMETRY

Name _____

Score _____

SY:07

Mention the number of all possible lines of symmetry for the following shapes.

1)

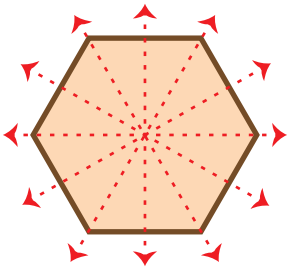

6

2)

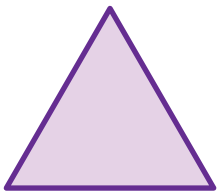

3)

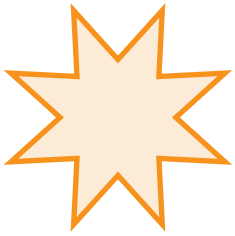

4)

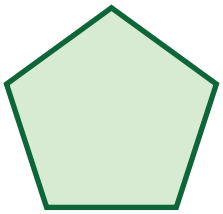

5)

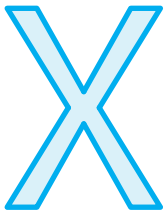

6)

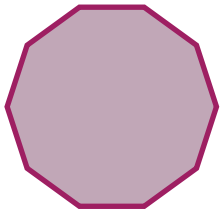

7)

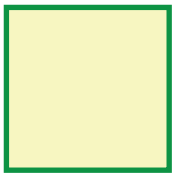

8)

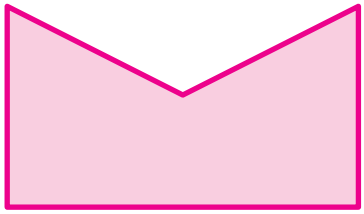

SYMMETRY

Name _____

Score _____

Answer key

SY:07

Mention the number of all possible lines of symmetry for the following shapes.

1) 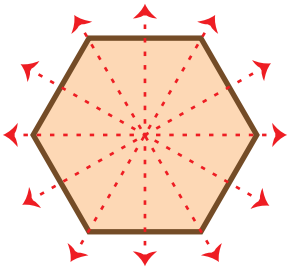

6

2) 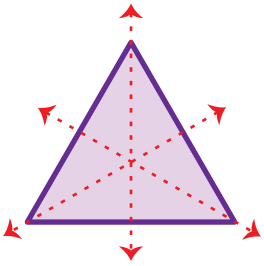

3

3) 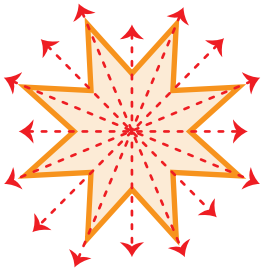

8

4) 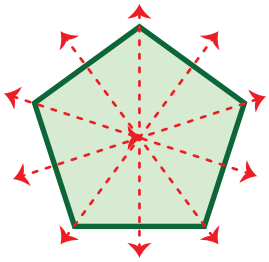

5

5) 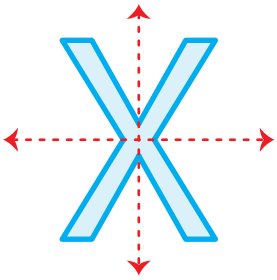

2

6) 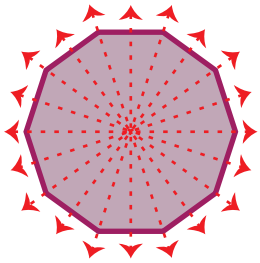

10

7) 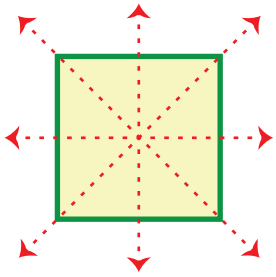

4

8) 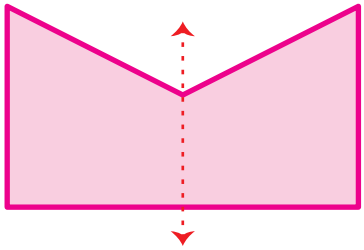

1