SYMMETRY

Name _____

Score _____

SY:05

Draw lines of symmetry for the symmetrical shapes below.

1)

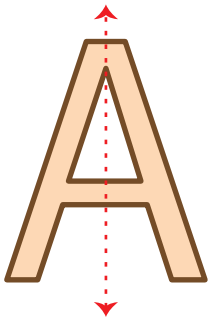

2)

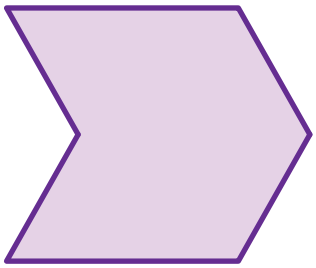

3)

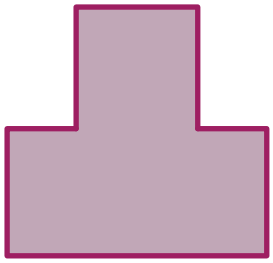

4)

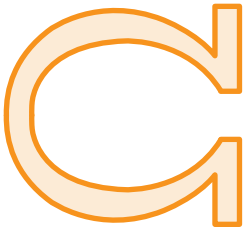

5)

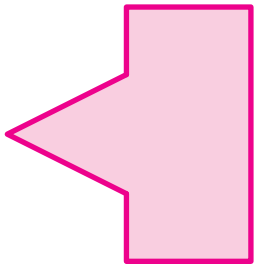

6)

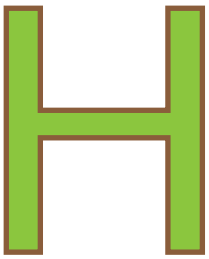

7)

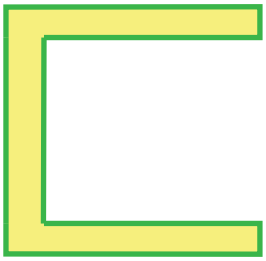

8)

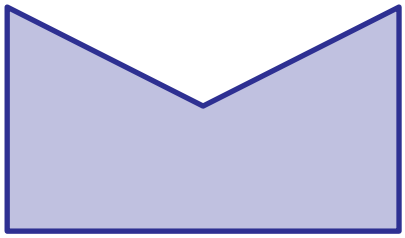

SYMMETRY

Answer key

Name _____

Score _____

SY:05

Draw lines of symmetry for the symmetrical shapes below.

1)

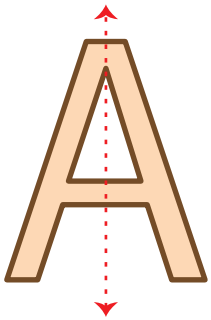

2)

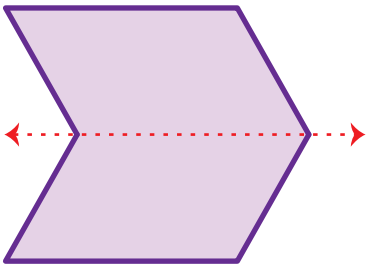

3)

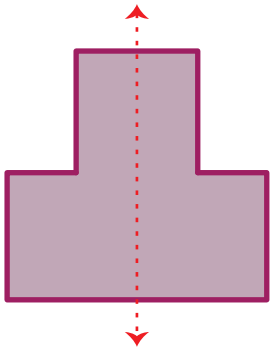

4)

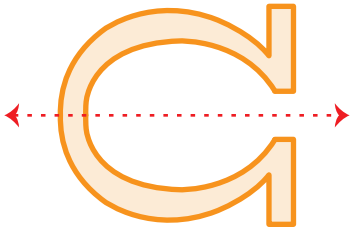

5)

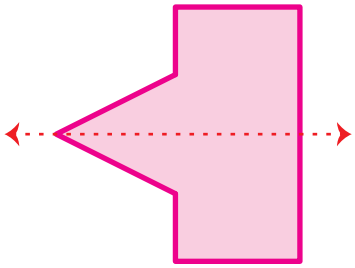

6)

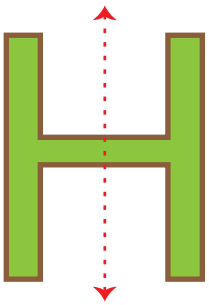

7)

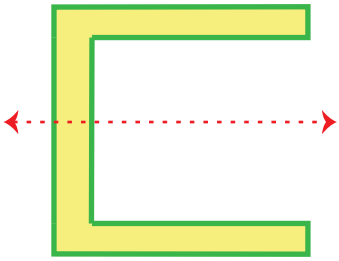

8)

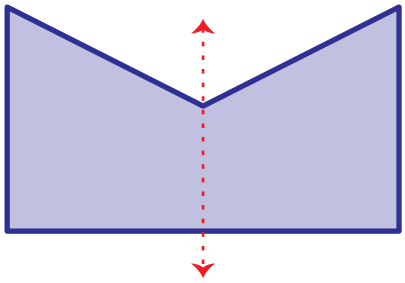