Subtraction using Shapes

Name _____

Score _____

SS:III:14

Count the shapes, write the count on the boxes given below and subtract .

1)

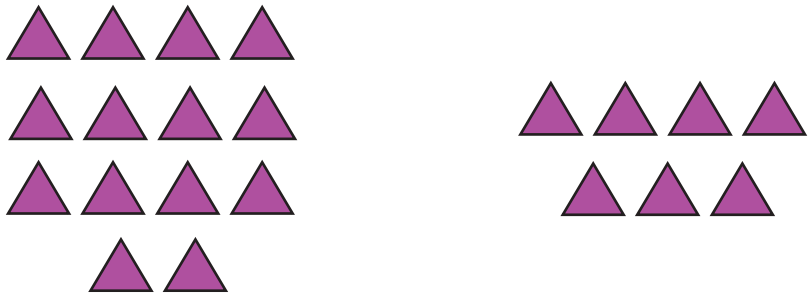

_ _ =

2)

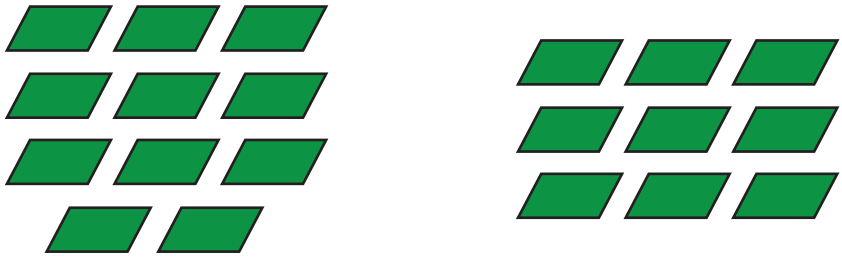

_ _ =

3)

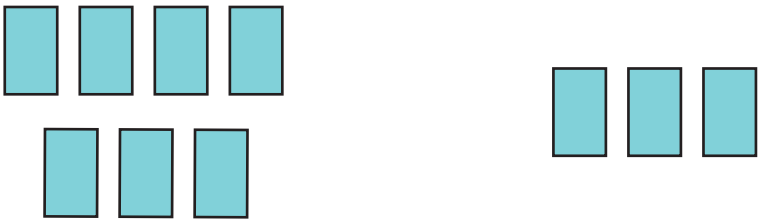

_ _ =

4)

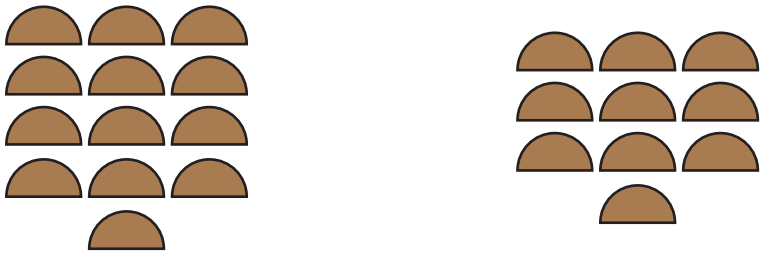

_ _ =

Name _____

Subtraction using Shapes

Score _____

Answer key

SS:III:14

Count the shapes, write the count on the boxes given below and subtract .

1)

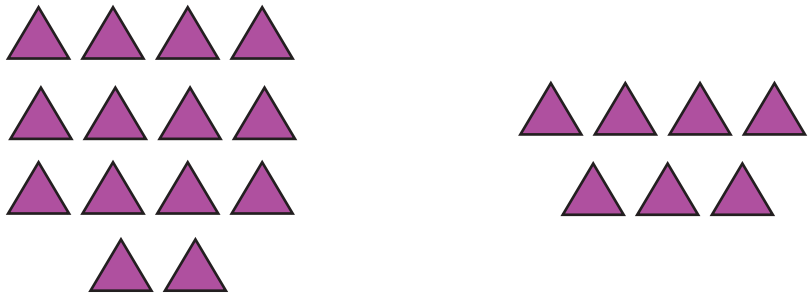

14 – 7 = 7

2)

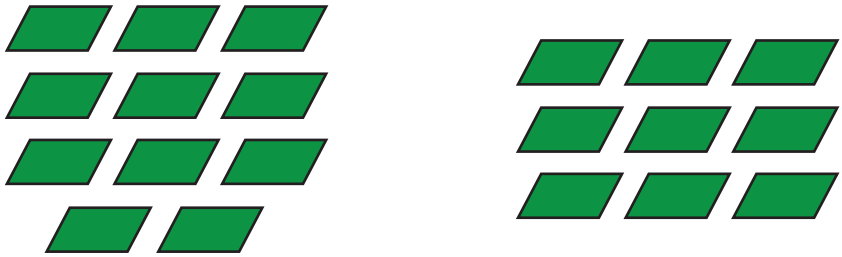

11 – 9 = 2

3)

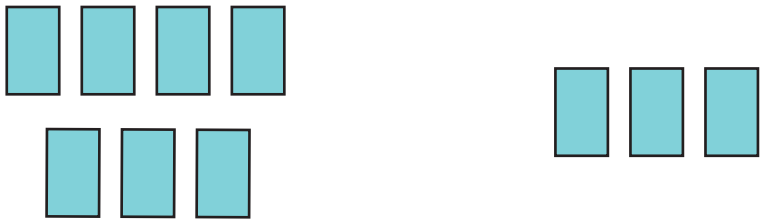

7 – 3 = 4

4)

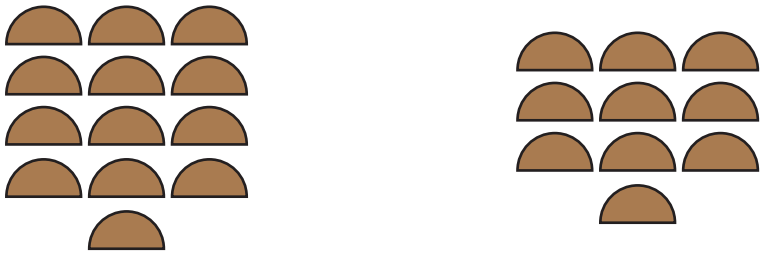

13 – 10 = 3