Saint Patrick Day - Symmetry

Name _____

Score _____

SP:14

Observe the dotted line on each image and write whether the line is symmetry or not.

1)

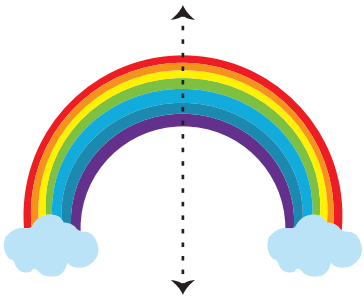

_____

2)

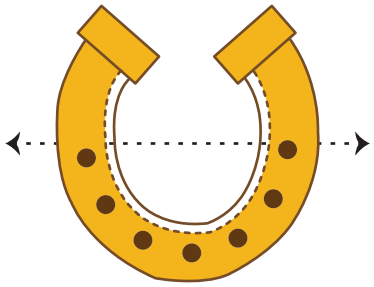

_____

3)

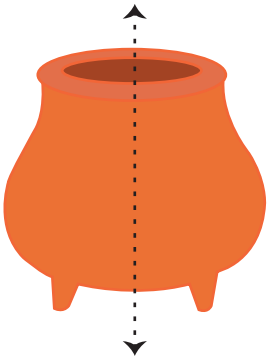

_____

4)

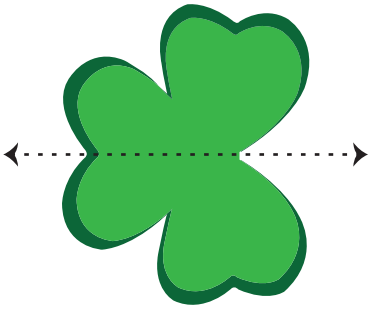

_____

5)

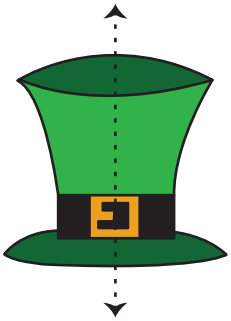

_____

6)

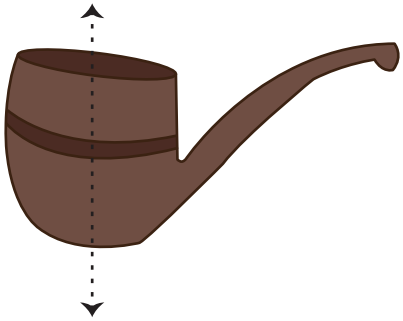

_____

Saint Patrick Day - Symmetry

Name _____

Score _____

Answer key

SP:14

Observe the dotted line on each image and write whether the line is symmetry or not.

1)

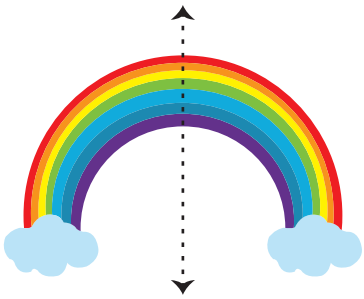

Symmetry

2)

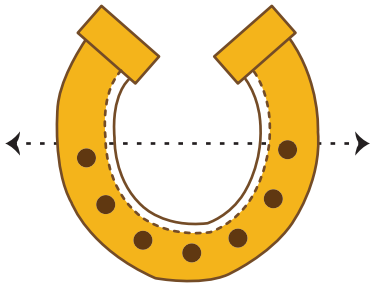

Not a symmetry

3)

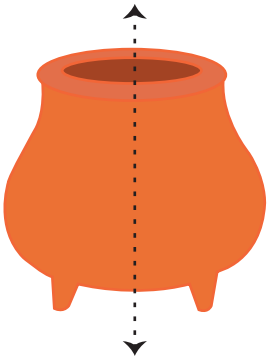

Symmetry

4)

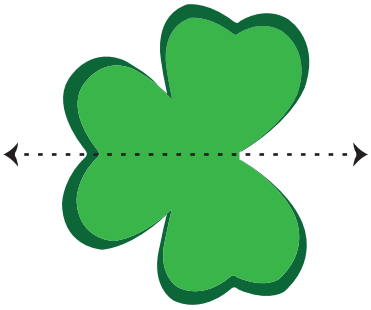

Symmetry

5)

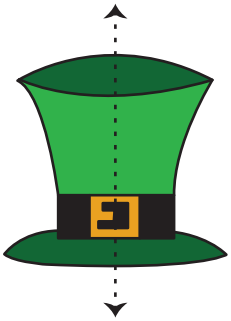

Not a symmetry

6)

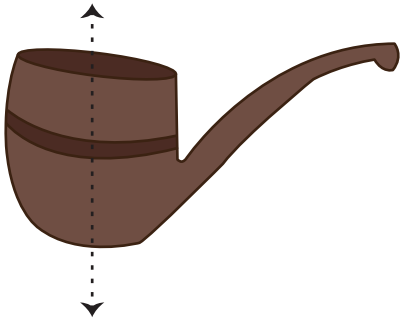

Not a symmetry