Squaring Numbers

Name _____

Score _____

SC:08

Square the numbers given below.

1) $\left(\frac{2}{3}\right)^2$ _____

2) $\left(\frac{10}{7}\right)^2$ _____

3) $\left(\frac{5}{4}\right)^2$ _____

4) $\left(\frac{1}{12}\right)^2$ _____

5) $\left(\frac{1}{5}\right)^2$ _____

6) $\left(\frac{11}{13}\right)^2$ _____

Match the following.

1) 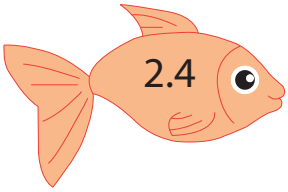

2) 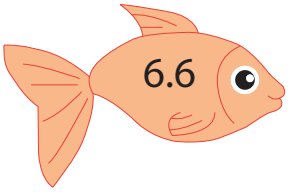

3) 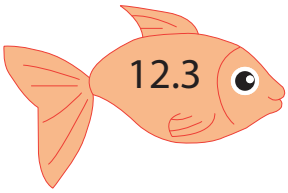

4) 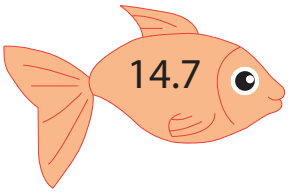

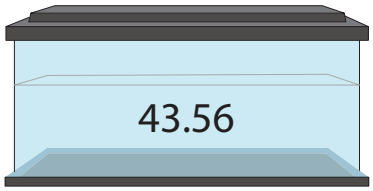

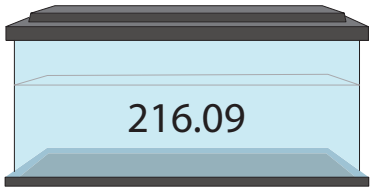

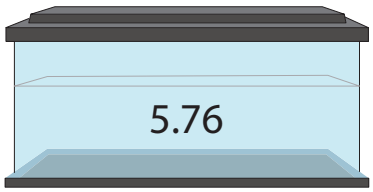

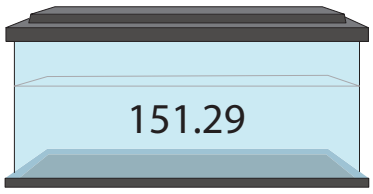

Squaring Numbers

Name _____

Score _____

Answer key

SC:08

Square the numbers given below.

1) $\left(\frac{2}{3}\right)^2$

$\frac{4}{9}$

2) $\left(\frac{10}{7}\right)^2$

$\frac{100}{49}$

3) $\left(\frac{5}{4}\right)^2$

$\frac{25}{16}$

4) $\left(\frac{1}{12}\right)^2$

$\frac{1}{144}$

5) $\left(\frac{1}{5}\right)^2$

$\frac{1}{25}$

6) $\left(\frac{11}{13}\right)^2$

$\frac{121}{169}$

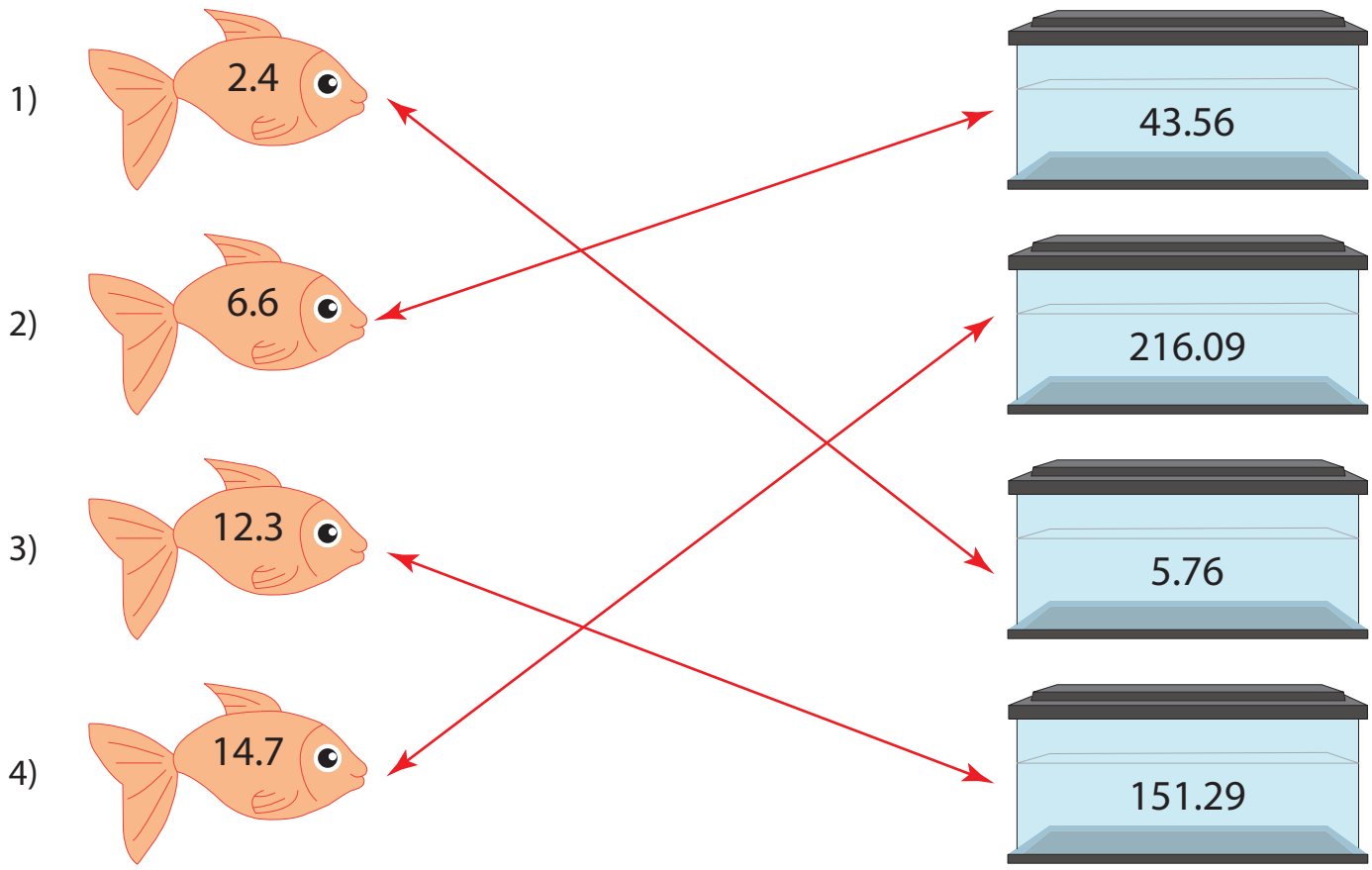

Match the following.