Rectangles

Name _____

Score _____

RT:12

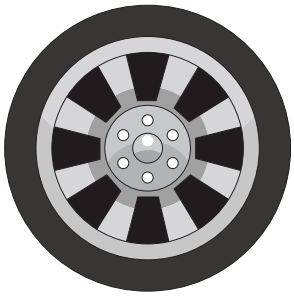

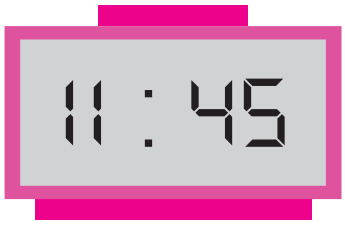

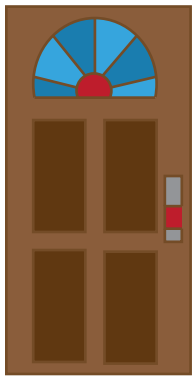

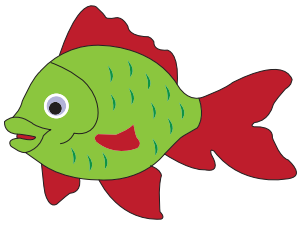

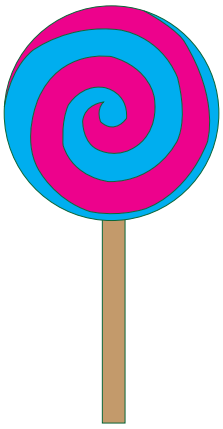

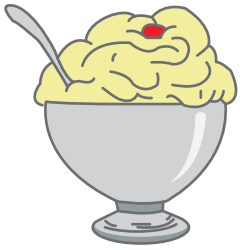

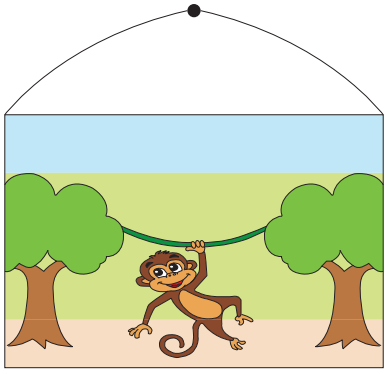

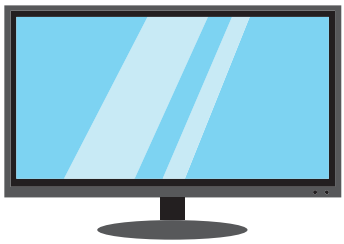

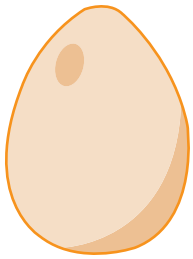

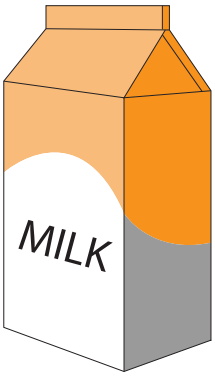

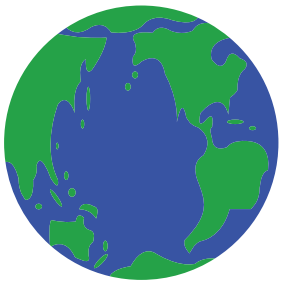

Circle all the objects which are in a rectangle shape.

Rectangles

Answer key

Name _____

Score _____

RT:12

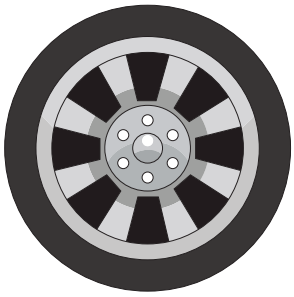

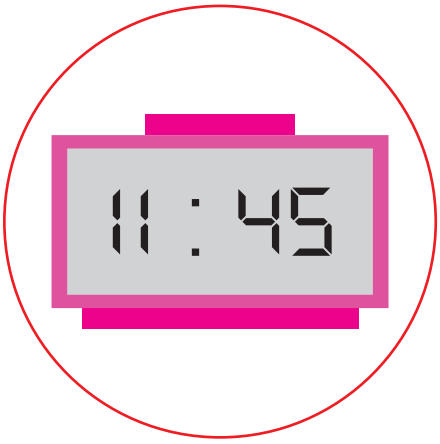

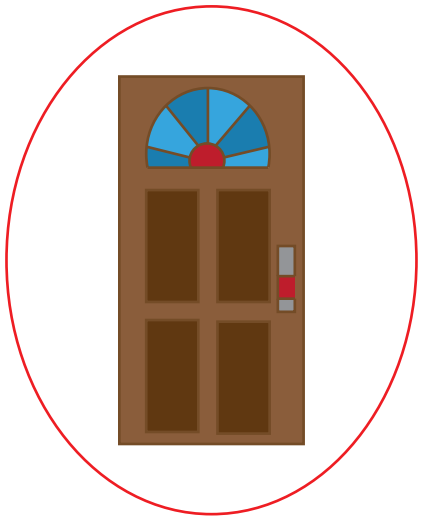

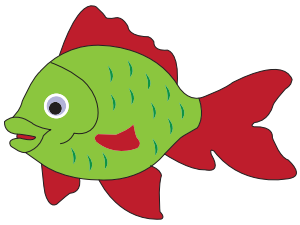

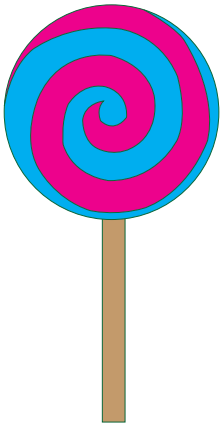

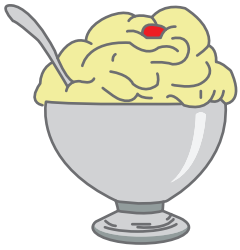

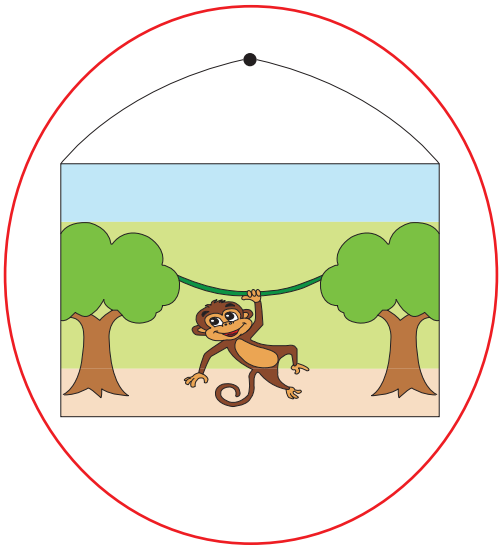

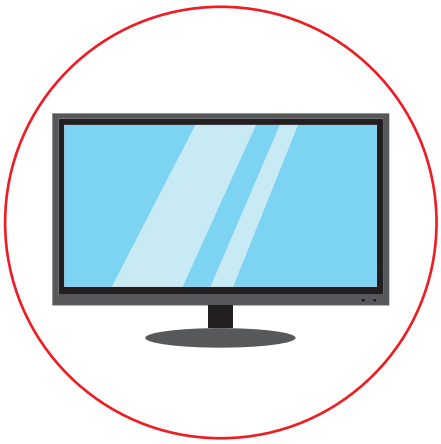

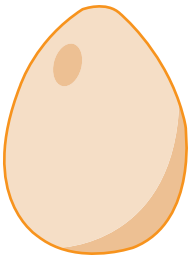

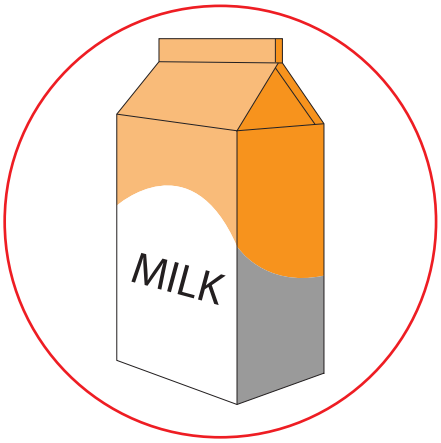

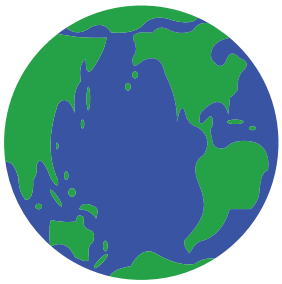

Circle all the objects which are in a rectangle shape.