# Above and Below

Name _____

Score _____

PW:26

1)

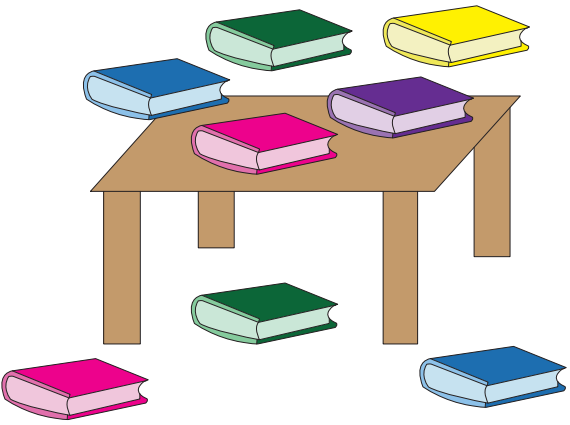

How many books are above the table?

2)

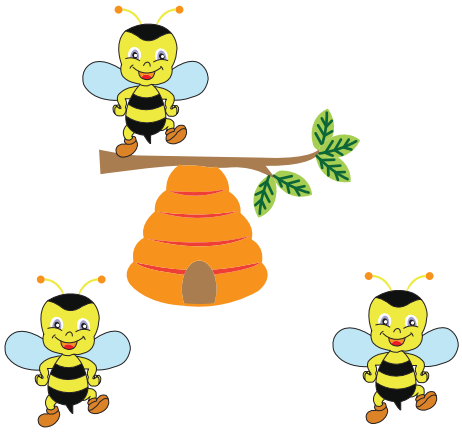

How many honeybees are below the beehive?

3)

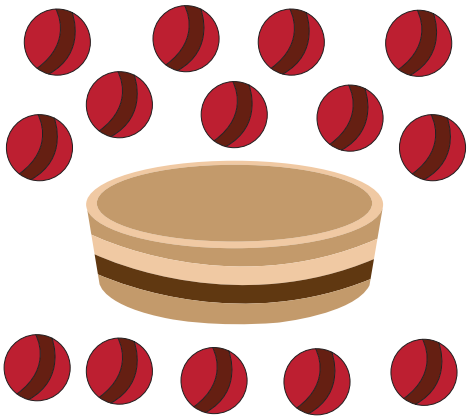

How many balls are above the basket?

4)

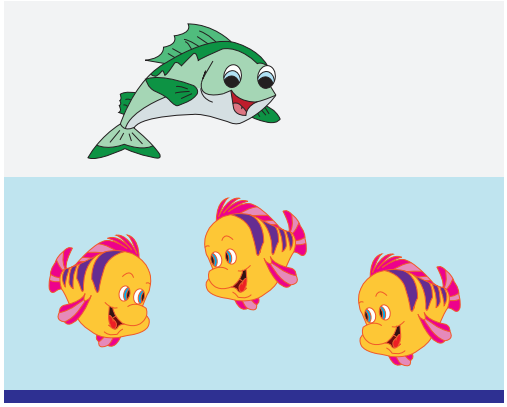

How many fish are below the water?

# Above and Below

Name _____

Score _____

## Answer key

PW:26

1)

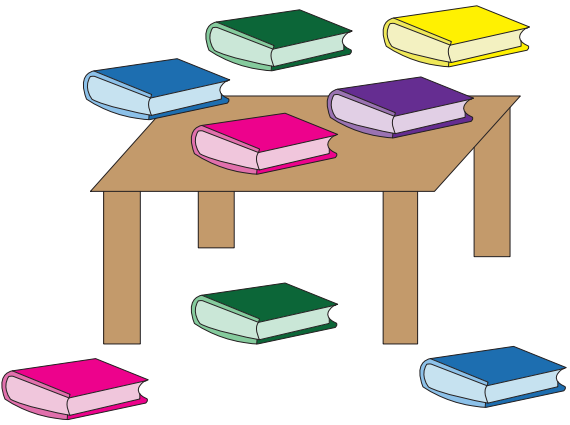

How many books are above the table?

**5 books**

2)

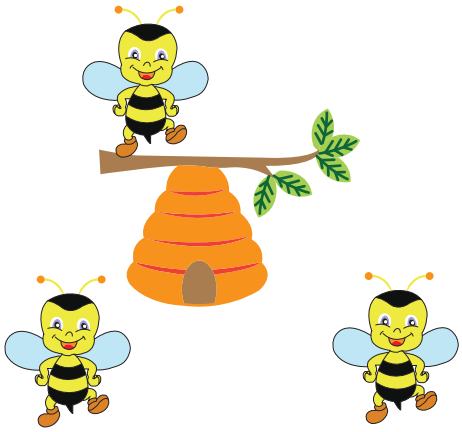

How many honeybees are below the beehive?

**2 honeybees**

3)

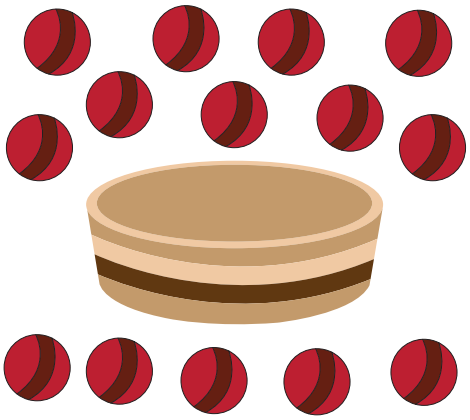

How many balls are above the basket?

**9 balls**

4)

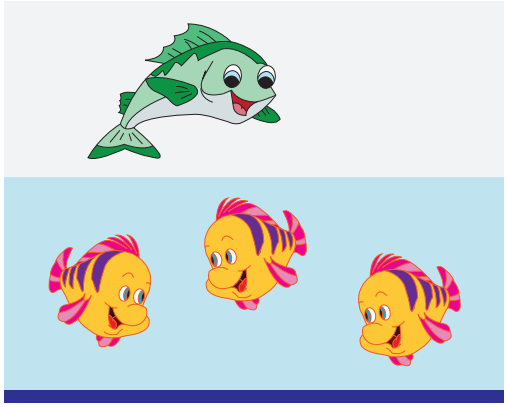

How many fish are below the water?

**3 fish**