Inside and Outside

Name _____

Score _____

PW:01

Look at the picture and choose the appropriate option that describes the position of objects.

1)

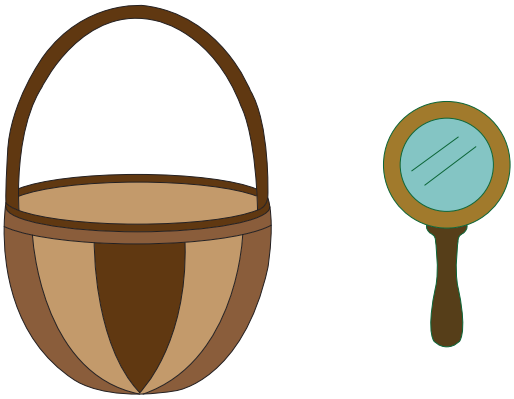

○ Inside ○ Outside

2)

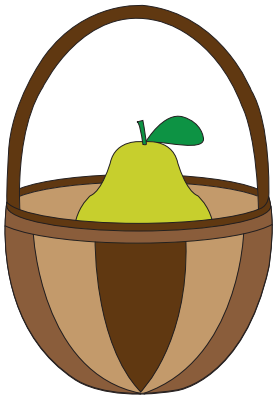

○ Inside ○ Outside

3)

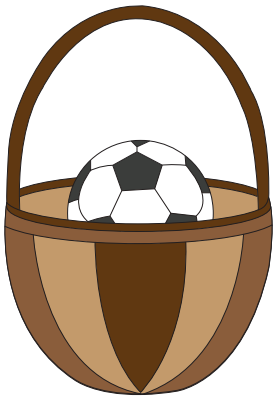

○ Inside ○ Outside

4)

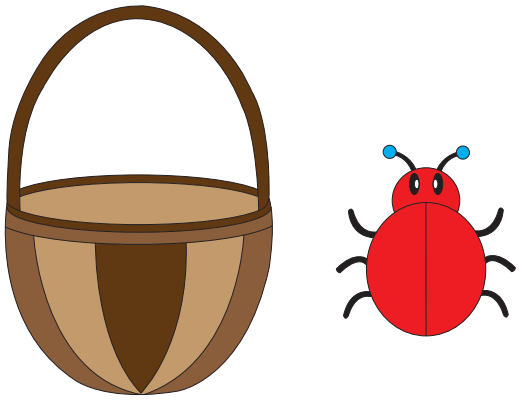

○ Inside ○ Outside

5)

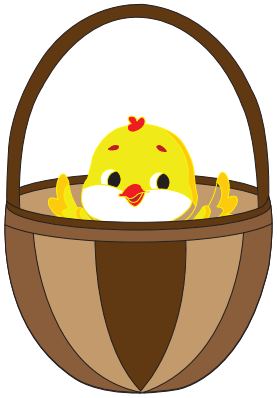

○ Inside ○ Outside

6)

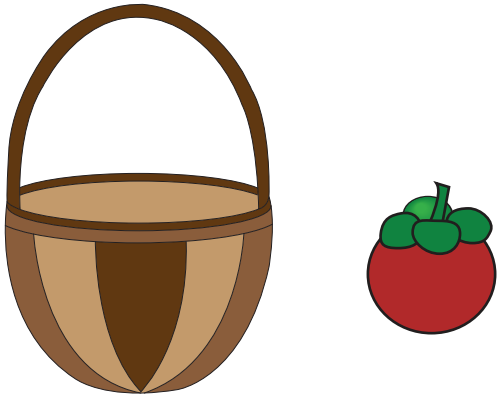

○ Inside ○ Outside

Inside and Outside

Answer key

Name _____

Score _____

PW:01

Look at the picture and choose the appropriate option that describes the position of objects.

1)

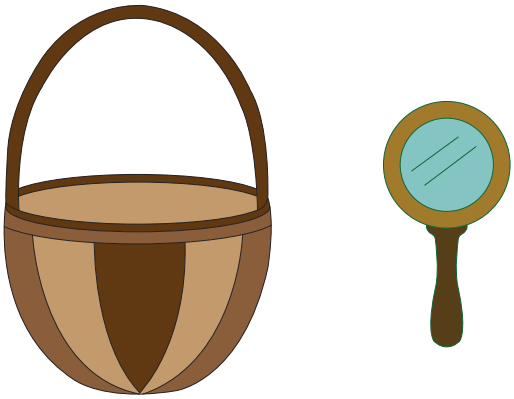

○ Inside ✓ Outside

2)

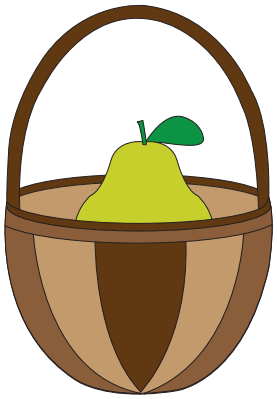

✓ Inside ○ Outside

3)

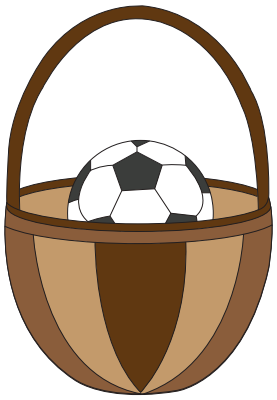

✓ Inside ○ Outside

4)

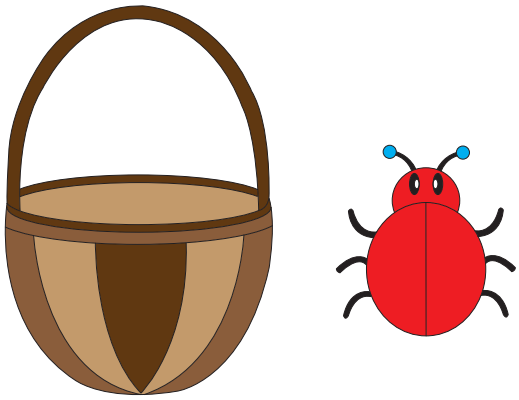

○ Inside ✓ Outside

5)

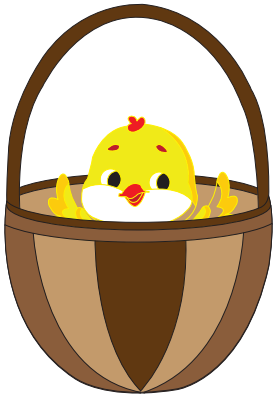

✓ Inside ○ Outside

6)

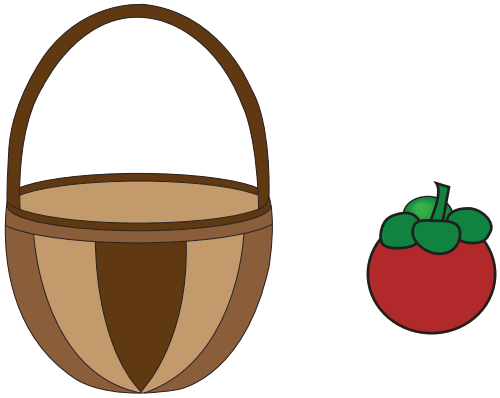

○ Inside ✓ Outside