PLACE VALUE

Name _____

Score _____

PV:I:50

Count the ones and tens value to fill in the blanks.

1) 10 10 10 10 10 10 10 10 10 7 = _____

2) 10 10 10 10 2 = _____

3) 10 10 10 10 10 10 10 10 10 10 6 = _____

4) 10 10 10 10 10 10 9 = _____

5) 10 10 10 10 10 1 = _____

6) 10 10 10 10 10 10 10 10 10 5 = _____

7) 10 10 8 = _____

8) 10 10 10 10 10 10 10 10 3 = _____

9) 10 4 = _____

10) 10 10 10 5 = _____

PLACE VALUE

Answer key

Name _____

Score _____

PV:I:50

Count the ones and tens value to fill in the blanks.

1) 10 10 10 10 10 10 10 10 10 7 = **87**

2) 10 10 10 10 2 = **42**

3) 10 10 10 10 10 10 10 10 10 10 6 = **96**

4) 10 10 10 10 10 10 9 = **69**

5) 10 10 10 10 10 1 = **51**

6) 10 10 10 10 10 10 10 10 10 10 5 = **85**

7) 10 10 8 = **28**

8) 10 10 10 10 10 10 10 10 3 = **73**

9) 10 4 = **14**

10) 10 10 10 5 = **35**