PLACE VALUE

Name _____

Score _____

PV:I:49

Count the ones and tens value to fill in the blanks.

1) 10 10 10 10 10 5 = _____

2) 10 7 = _____

3) 10 10 10 1 = _____

4) 10 10 10 10 10 10 10 10 10 3 = _____

5) 10 10 6 = _____

6) 10 10 10 10 10 10 10 10 10 8 = _____

7) 10 10 10 10 10 10 10 10 2 = _____

8) 10 5 = _____

9) 10 10 10 10 9 = _____

10) 10 10 10 10 10 10 10 10 4 = _____

PLACE VALUE

Answer key

Name _____

Score _____

PV:I:49

Count the ones and tens value to fill in the blanks.

1) 10 10 10 10 10 5 = **55**

2) 10 7 = **17**

3) 10 10 10 1 = **31**

4) 10 10 10 10 10 10 10 10 10 3 = **83**

5) 10 10 6 = **26**

6) 10 10 10 10 10 10 10 10 10 10 8 = **98**

7) 10 10 10 10 10 10 10 10 2 = **62**

8) 10 5 = **15**

9) 10 10 10 10 9 = **49**

10) 10 10 10 10 10 10 10 10 4 = **74**