MATCHING

Name _____

Score _____

PV:I:36

Count the number of blocks in each place and match the following.

1) 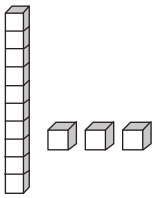 • • 51

2) 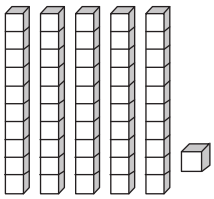 • • 97

3) 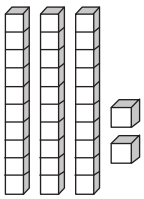 • • 13

4) 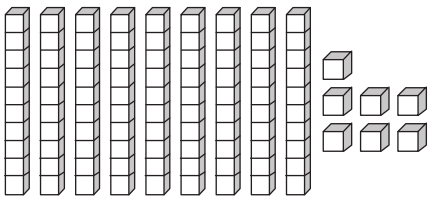 • • 75

5) 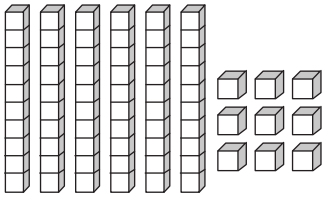 • • 32

6) 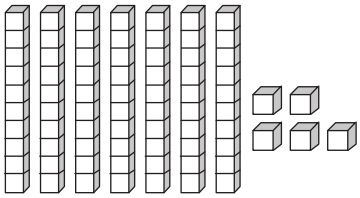 • • 69

MATCHING

Answer key

Name _____

Score _____

PV:I:36

Count the number of blocks in each place and match the following.

1) 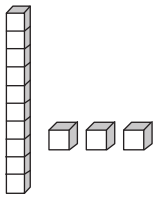

2) 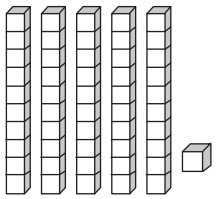

3) 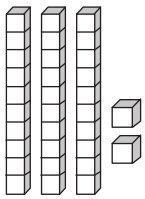

4) 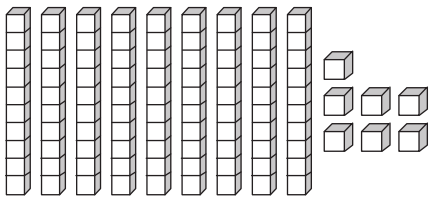

5) 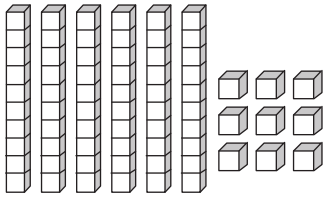

6) 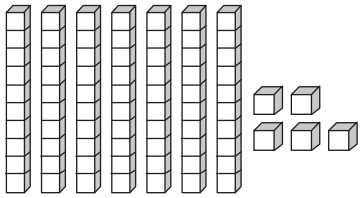

51

97

13

75

32

69