MATCHING

Name _____

Score _____

PV:I:35

Count the number of blocks in each place and match the following.

1) 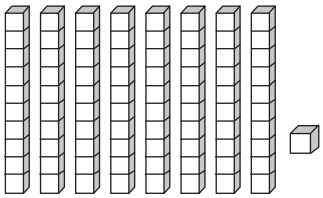

2) 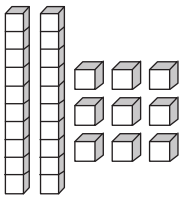

3) 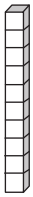

4) 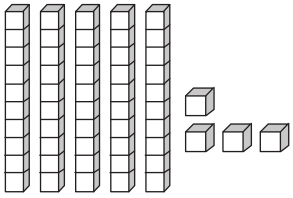

5) 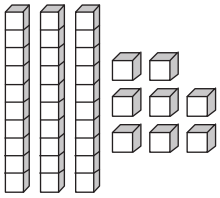

6) 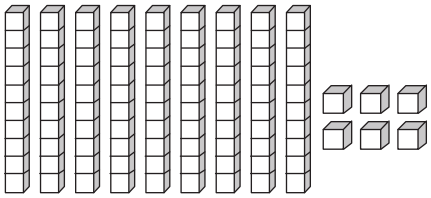

- 29
- 54
- 81
- 38
- 96
- 10

MATCHING

Answer key

Name _____

Score _____

PV:I:35

Count the number of blocks in each place and match the following.

1) 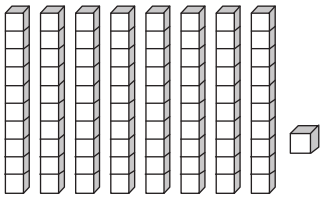

2) 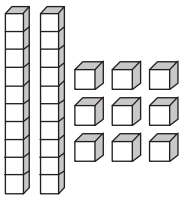

3) 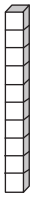

4) 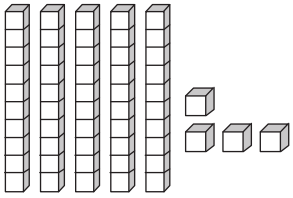

5) 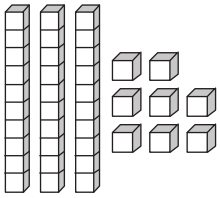

6) 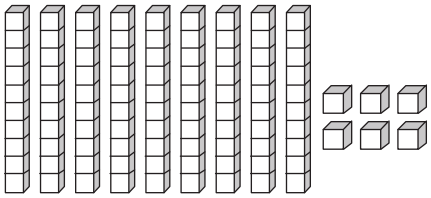

29

54

81

38

96

10