MATCHING

Name _____

Score _____

PV:I:34

Count the number of blocks in each place and match the following.

1) 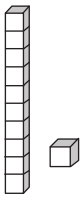 • • 74

2) 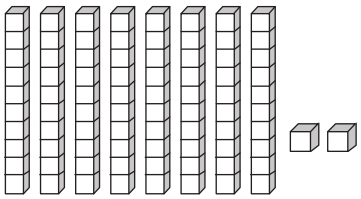 • • 30

3) 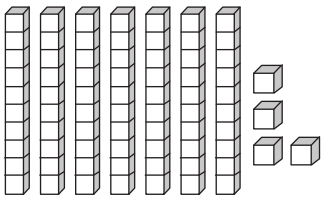 • • 68

4) 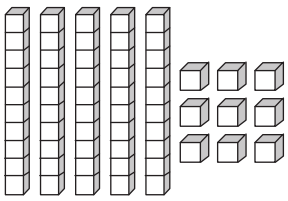 • • 11

5) 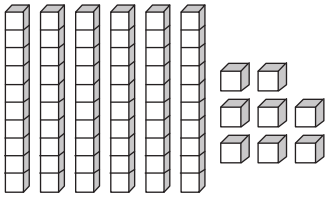 • • 59

6) 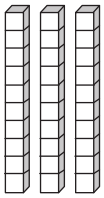 • • 82

MATCHING

Answer key

Name _____

Score _____

PV:I:34

Count the number of blocks in each place and match the following.

1) 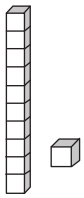

2) 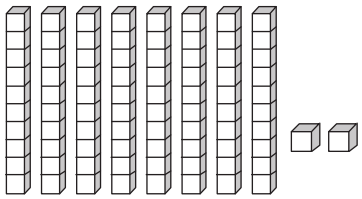

3) 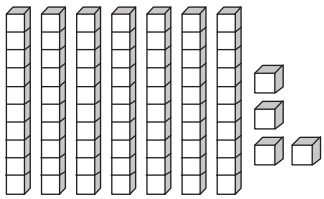

4) 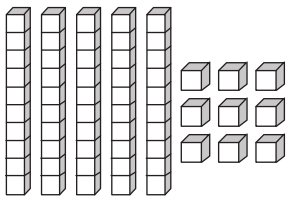

5) 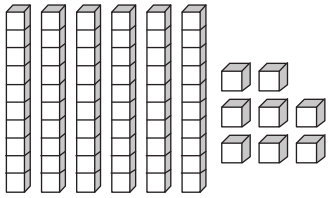

6) 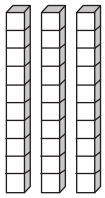

74

30

68

11

59

82