PERIMETER OF TRIANGLES

Name _____

Score _____

PT:08

Find the perimeter of each triangle.

1)

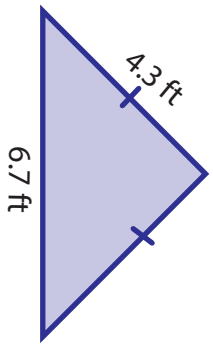

Perimeter = _____

2)

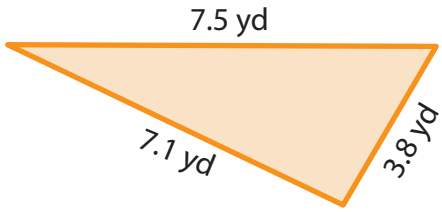

Perimeter = _____

3)

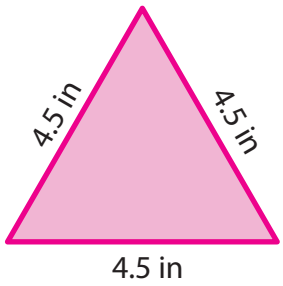

Perimeter = _____

4)

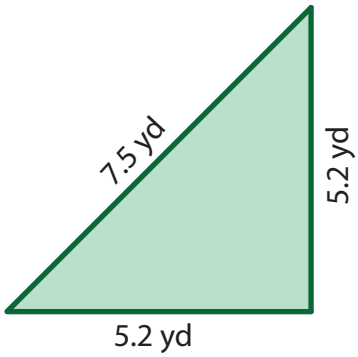

Perimeter = _____

5)

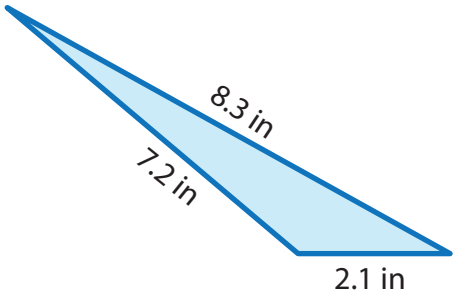

Perimeter = _____

6)

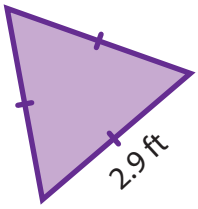

Perimeter = _____

The length of the sides of triangles are given. Find the perimeter.

1) 2.4 in, 6.3 in, 5.2 in

_____

2) 3.8 ft, 3.8 ft, 3.8 ft

_____

PERIMETER OF TRIANGLES

Name _____

Score _____

Answer key

PT:08

Find the perimeter of each triangle.

1)

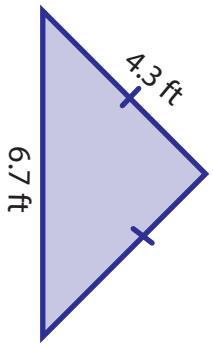

Perimeter = **15.3 ft**

2)

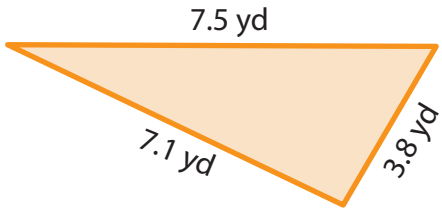

Perimeter = **18.4 yd**

3)

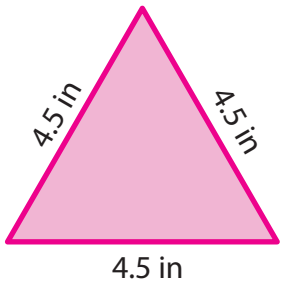

Perimeter = **13.5 in**

4)

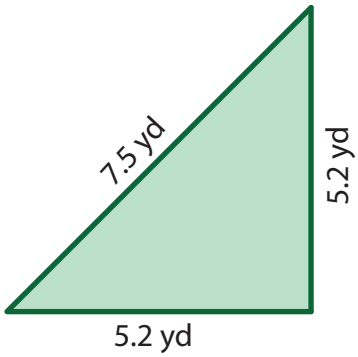

Perimeter = **17.9 yd**

5)

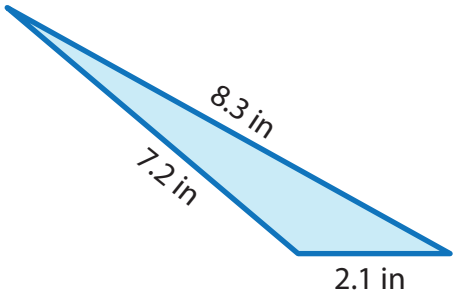

Perimeter = **17.6 in**

6)

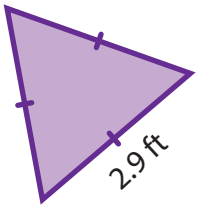

Perimeter = **8.7 ft**

The length of the sides of triangles are given. Find the perimeter.

1) 2.4 in, 6.3 in, 5.2 in

13.9 in

2) 3.8 ft, 3.8 ft, 3.8 ft

11.4 ft