Pattern - Shapes

Name _____

Score _____

PS:20

Draw the shape to complete the pattern.

1) 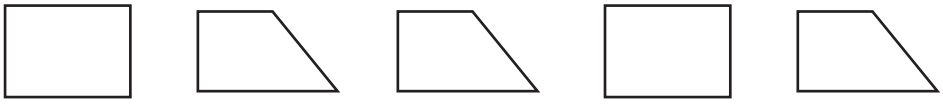 _____

2) 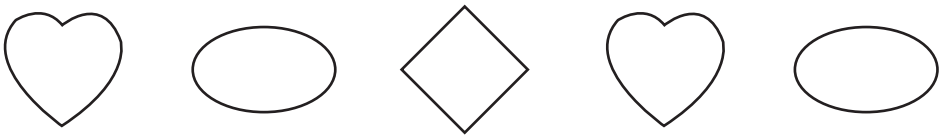 _____

3) 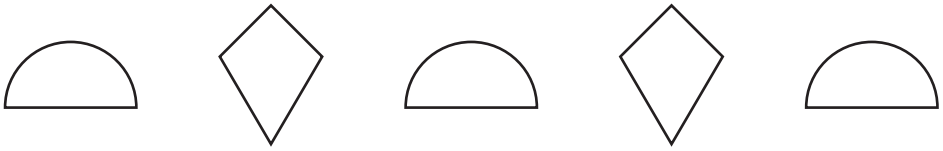 _____

4) 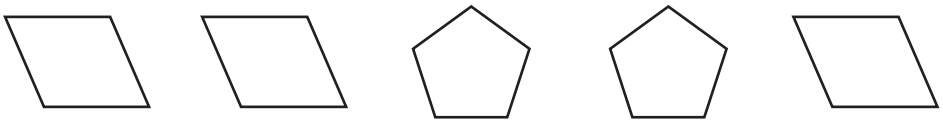 _____

5) 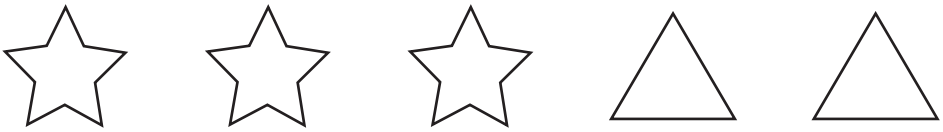 _____

6) 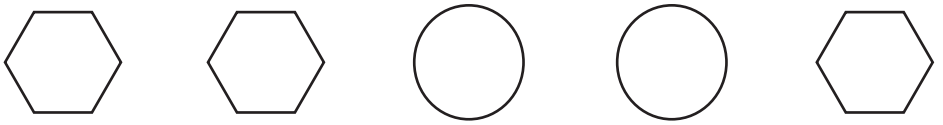 _____

Pattern - Shapes

Name _____

Score _____

Answer key

PS:20

Draw the shape to complete the pattern.

1) 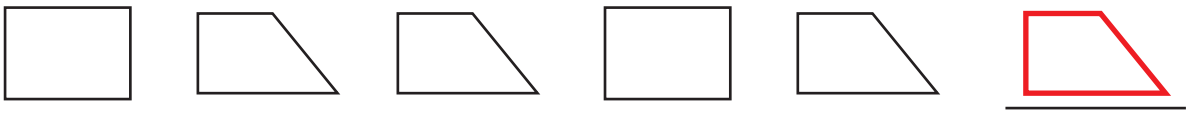

2) 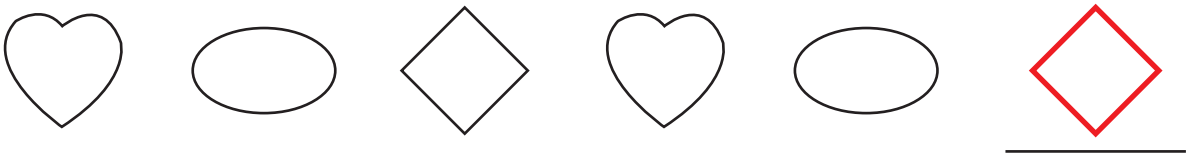

3) 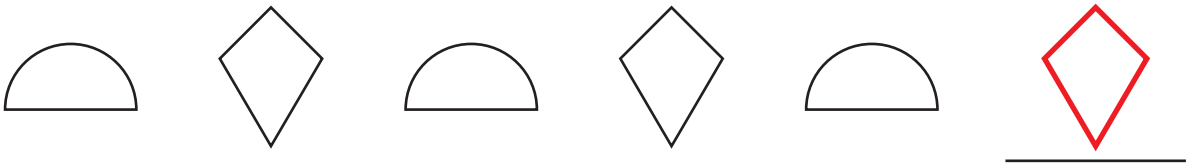

4) 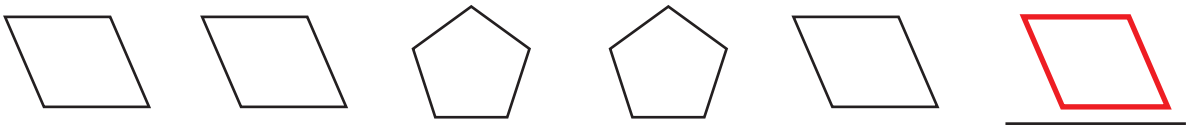

5) 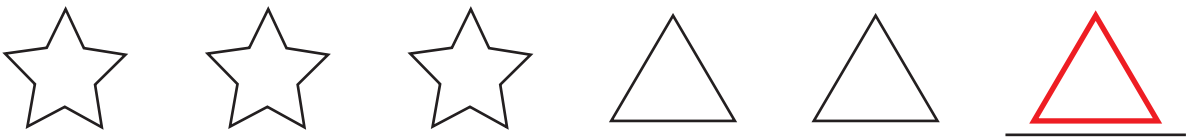

6) 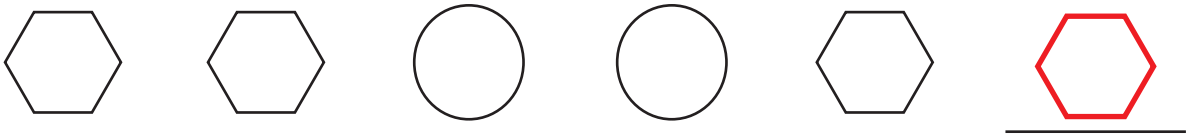