Perimeter of Rectangles

Name _____

Score _____

PR:06

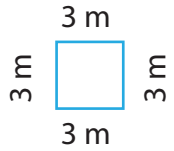

Find the perimeter of each rectangle.

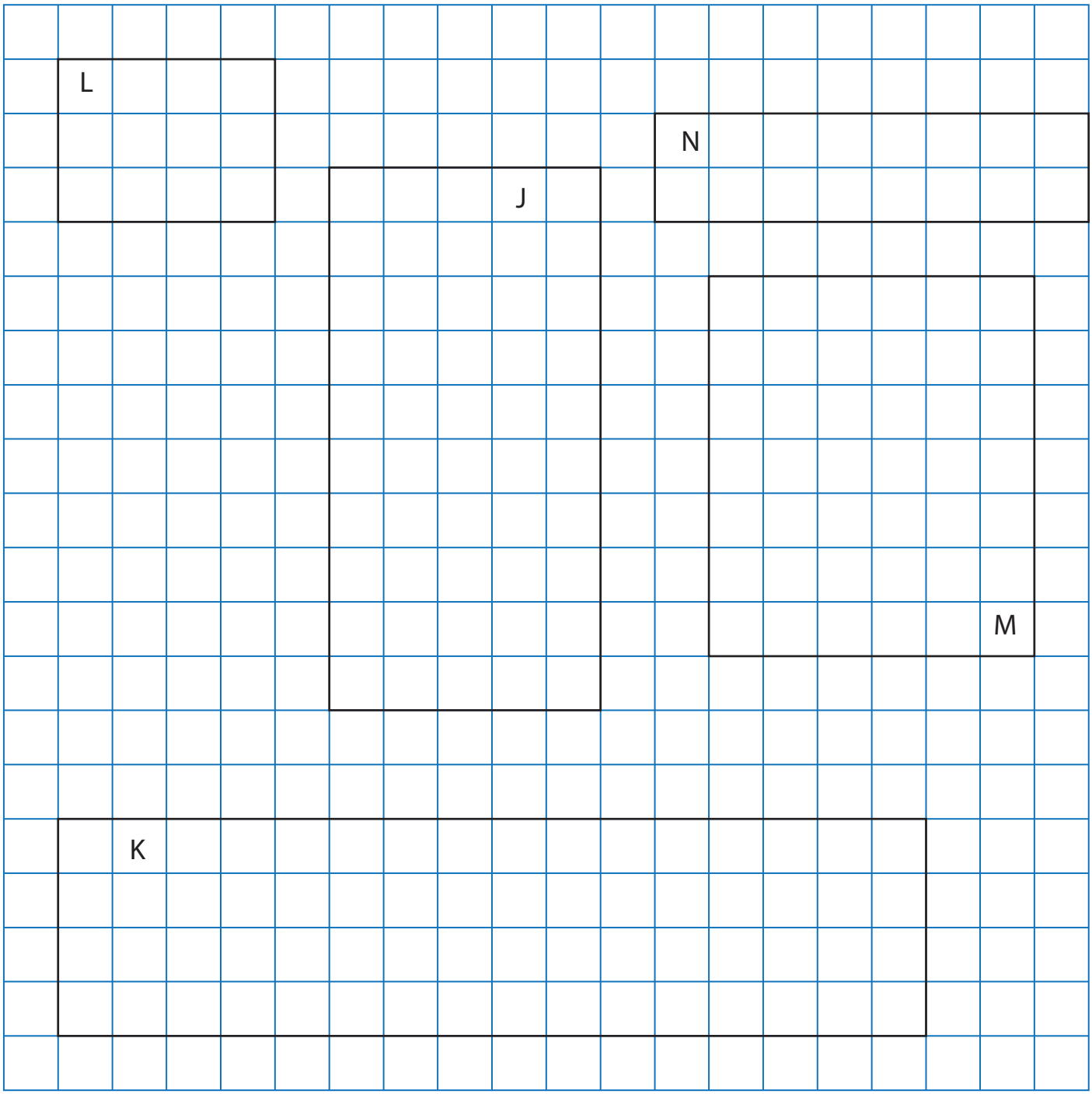

	Rectangle J	Rectangle K	Rectangle L	Rectangle M	Rectangle N
Perimeter					

Perimeter of Rectangles

Name _____

Score _____

Answer key

PR:06

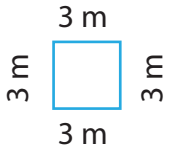

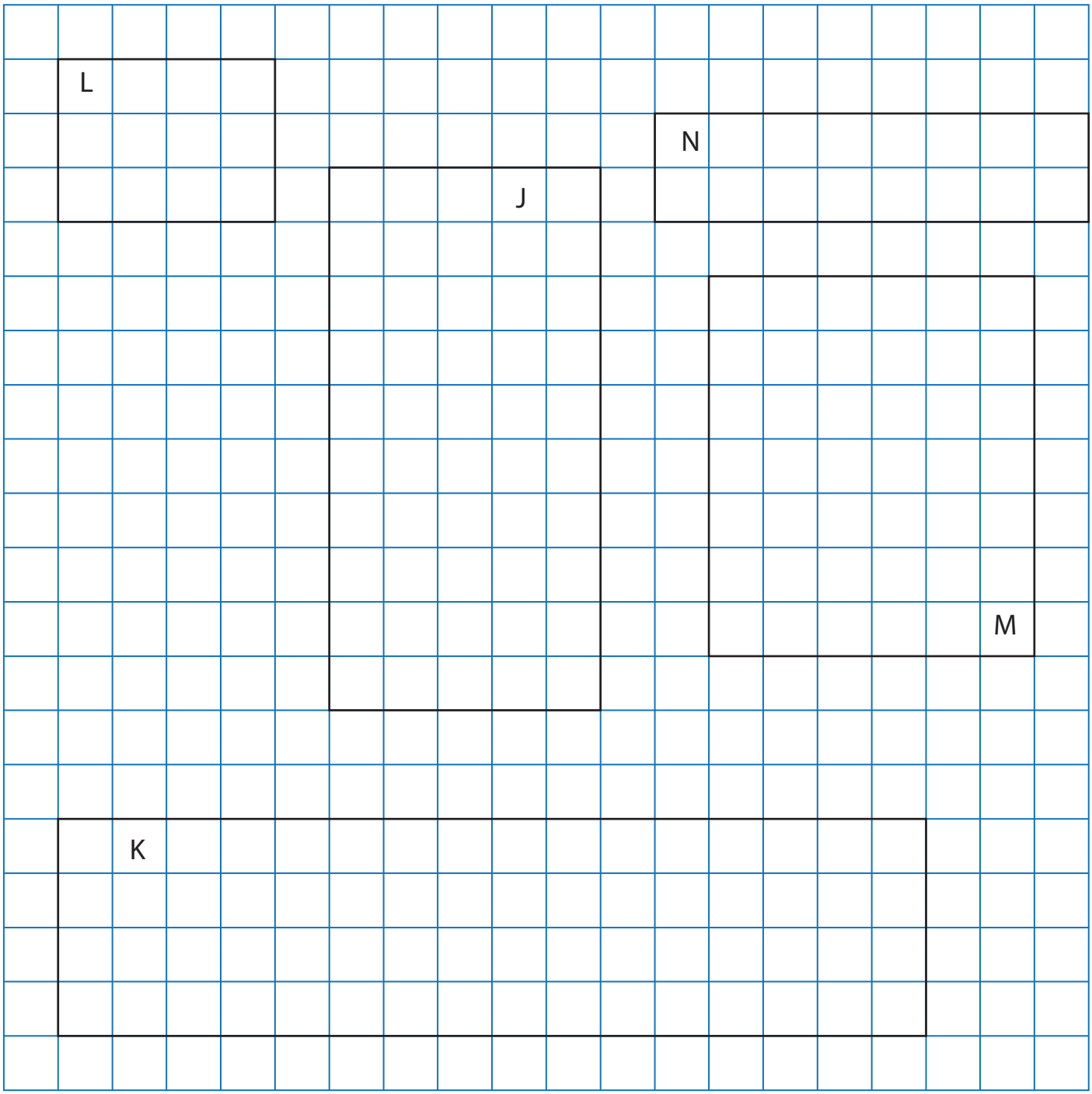

Find the perimeter of each rectangle.

	Rectangle J	Rectangle K	Rectangle L	Rectangle M	Rectangle N
Perimeter	**90 m**	**120 m**	**42 m**	**78 m**	**60 m**