Perimeter of Rectangles

Name _____

Score _____

PR:05

1 cm
1 cm 1 cm
1 cm

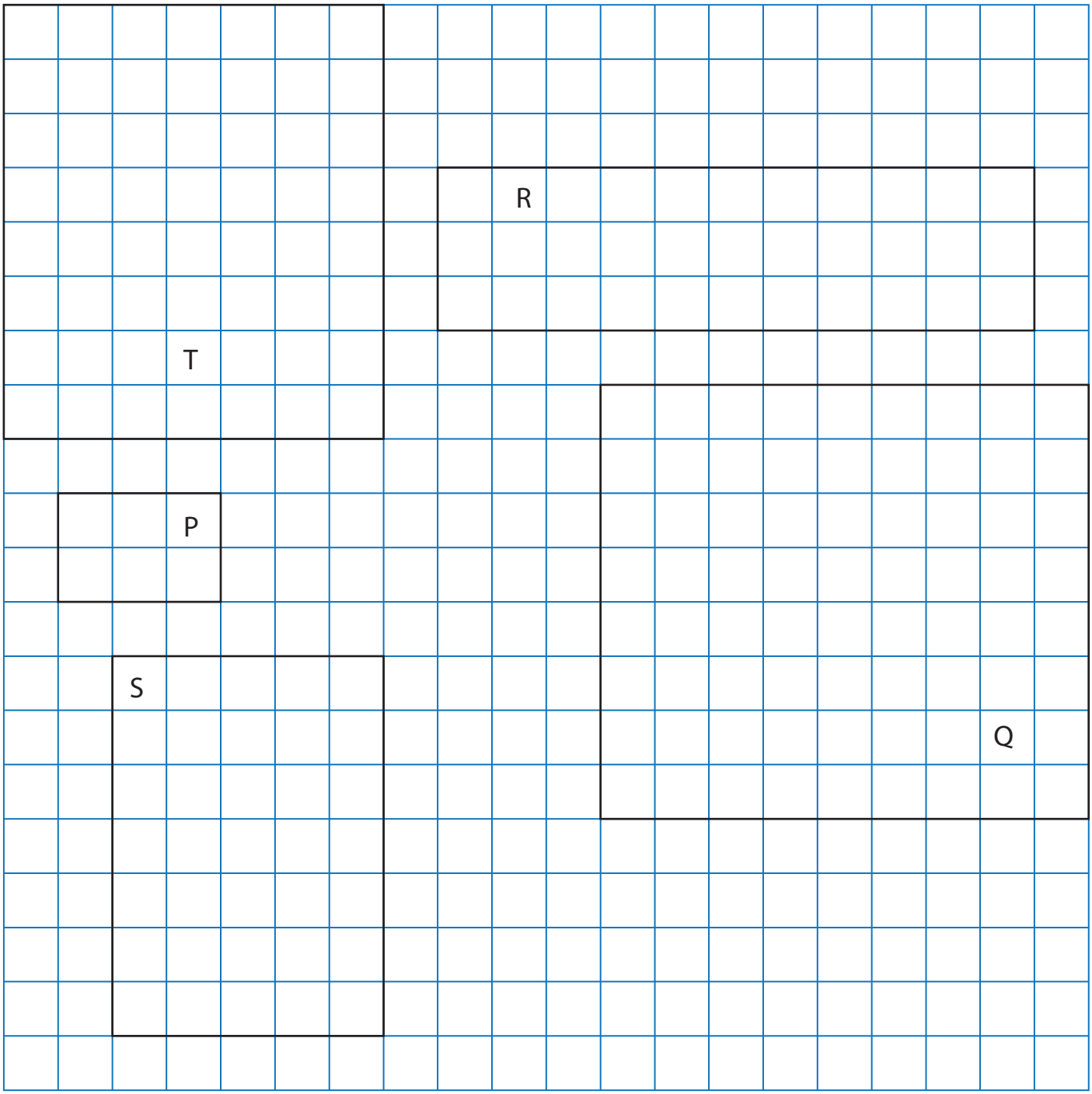

Find the perimeter of each rectangle.

	Rectangle P	Rectangle Q	Rectangle R	Rectangle S	Rectangle T
Perimeter					

Perimeter of Rectangles

Name _____

Score _____

Answer key

PR:05

1 cm
1 cm 1 cm
1 cm

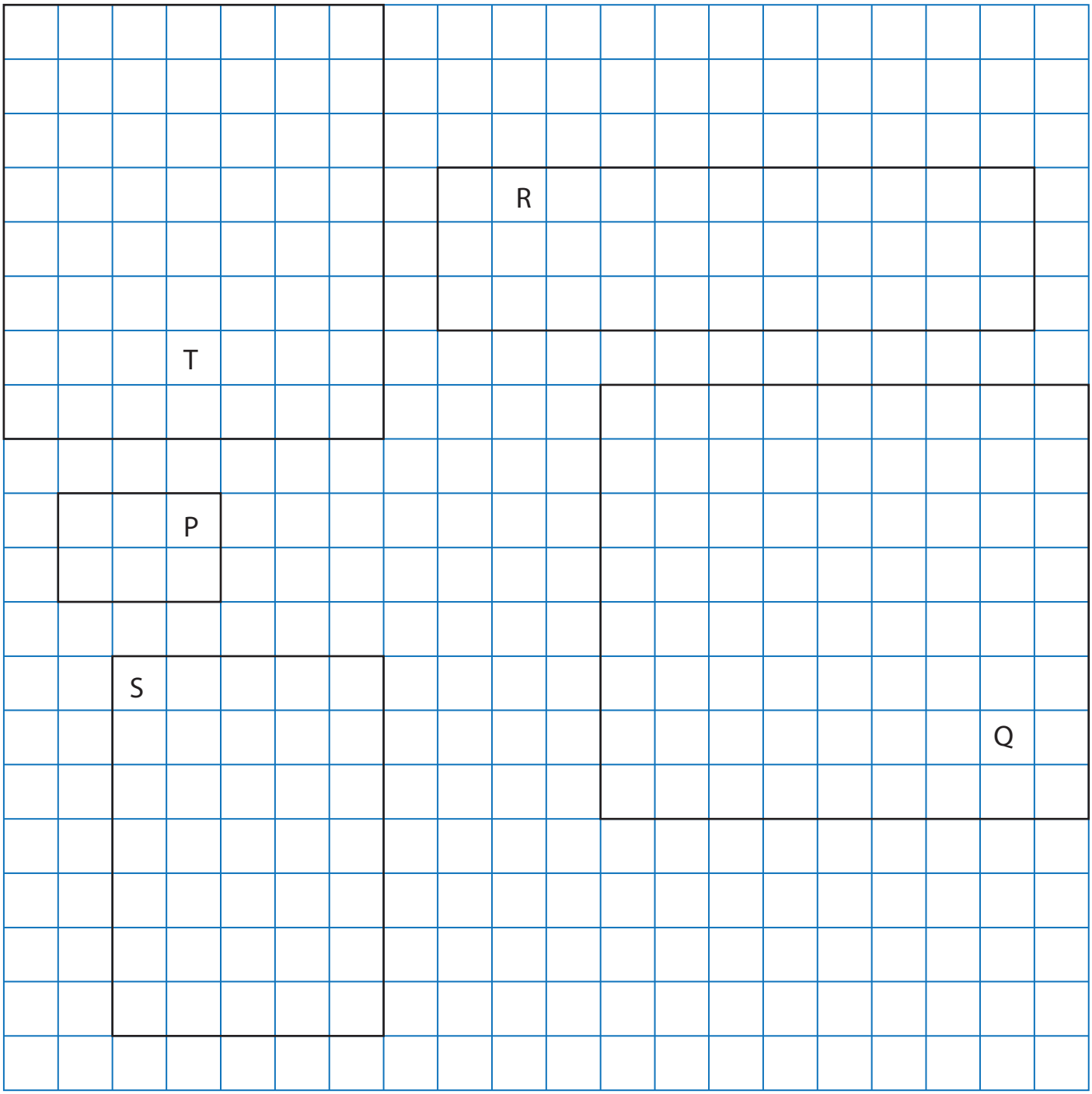

Find the perimeter of each rectangle.

	Rectangle P	Rectangle Q	Rectangle R	Rectangle S	Rectangle T
Perimeter	**10 cm**	**34 cm**	**28 cm**	**24 cm**	**30 cm**