Perimeter of Rectangles

Name _____

Score _____

PR:02

Find the perimeter of each rectangle.

1)

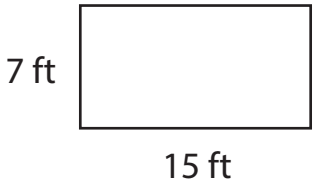

Perimeter = _____

2)

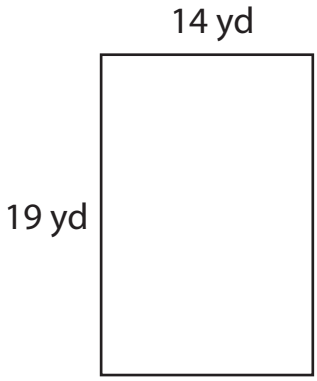

Perimeter = _____

3)

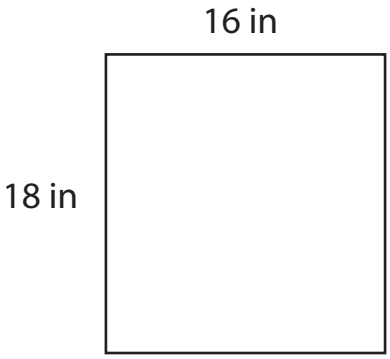

Perimeter = _____

4)

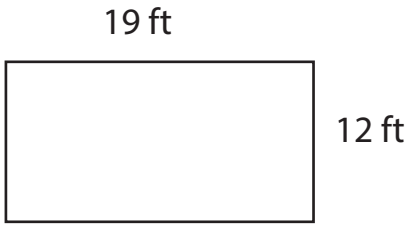

Perimeter = _____

5)

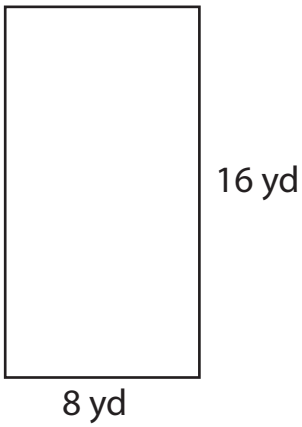

Perimeter = _____

6)

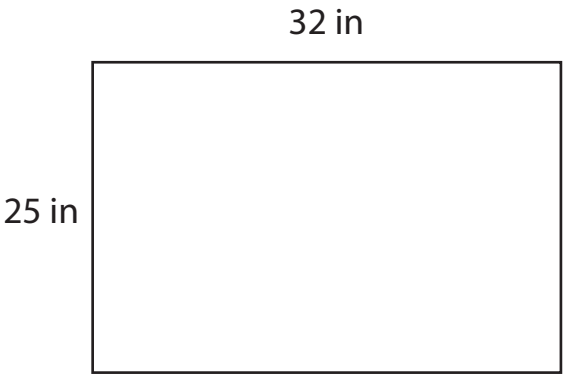

Perimeter = _____

Perimeter of Rectangles

Answer key

Name _____

Score _____

PR:02

Find the perimeter of each rectangle.

1)

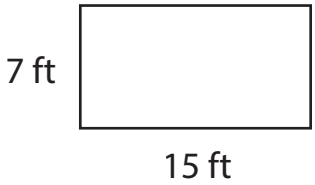

Perimeter = **44 ft**

2)

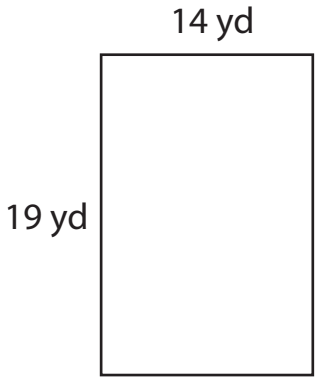

Perimeter = **66 yd**

3)

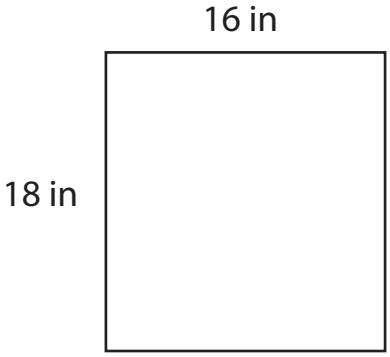

Perimeter = **68 in**

4)

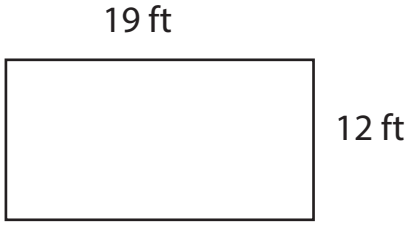

Perimeter = **62 ft**

5)

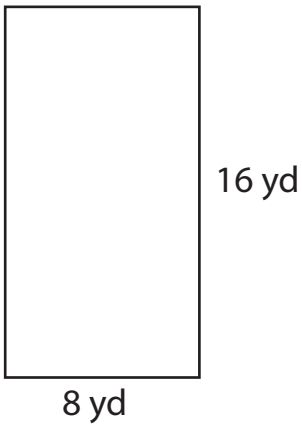

Perimeter = **48 yd**

6)

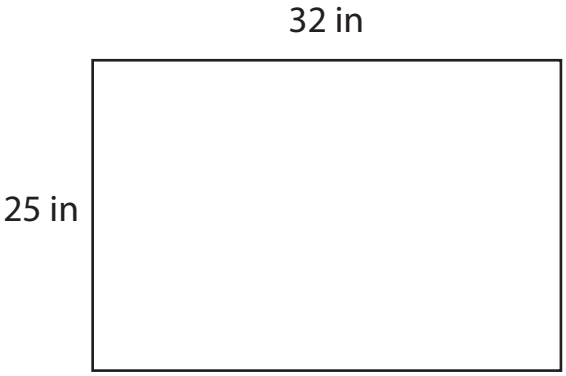

Perimeter = **114 in**