Perimeter of Rectangles

Name _____

Score _____

PR:01

Find the perimeter of each rectangle.

1)

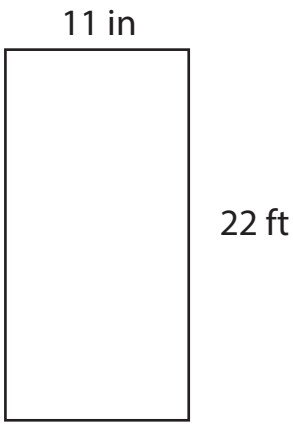

Perimeter = _____

2)

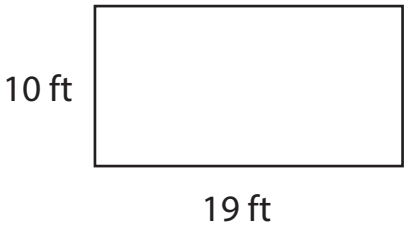

Perimeter = _____

3)

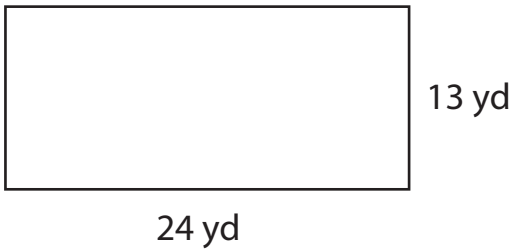

Perimeter = _____

4)

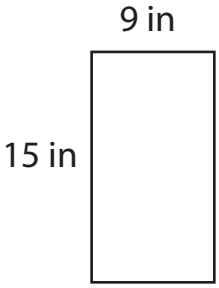

Perimeter = _____

5)

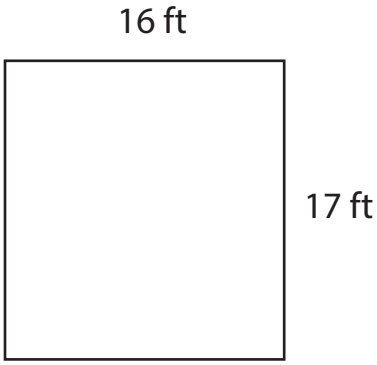

Perimeter = _____

6)

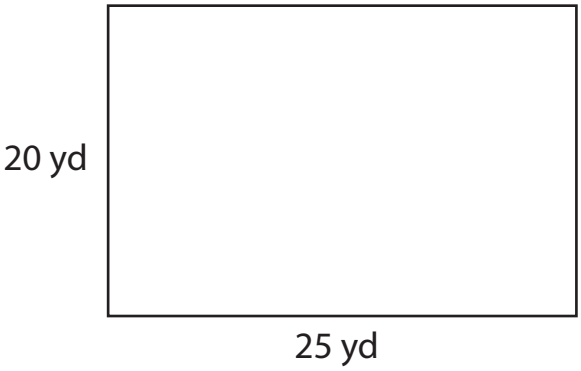

Perimeter = _____

Perimeter of Rectangles

Name _____

Score _____

Answer key

PR:01

Find the perimeter of each rectangle.

1)

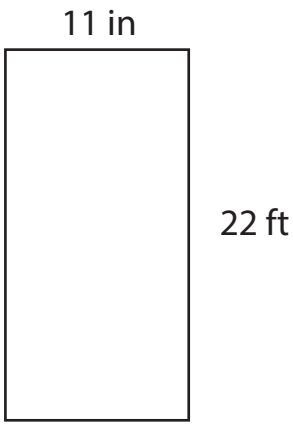

Perimeter = **66 ft**

2)

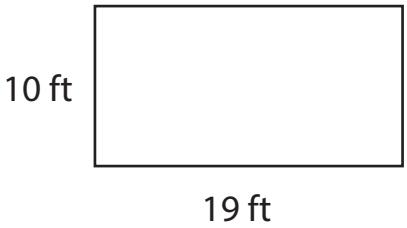

Perimeter = **58 ft**

3)

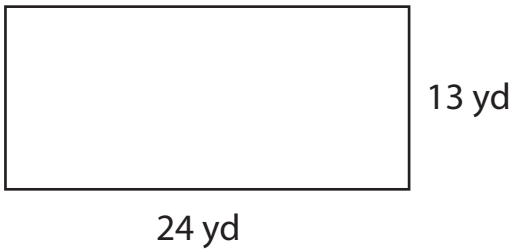

Perimeter = **74 yd**

4)

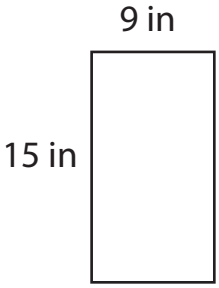

Perimeter = **48 in**

5)

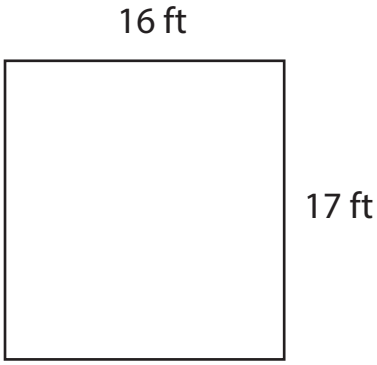

Perimeter = **66 ft**

6)

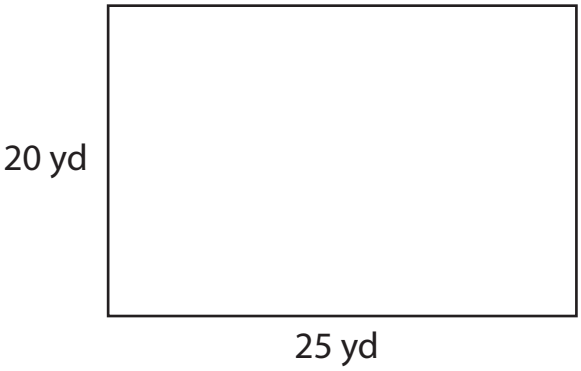

Perimeter = **90 yd**