# Odd / Even Numbers

Name _____

Score _____

OES:11

Count the pictures. Determine the count as odd or even.

1) 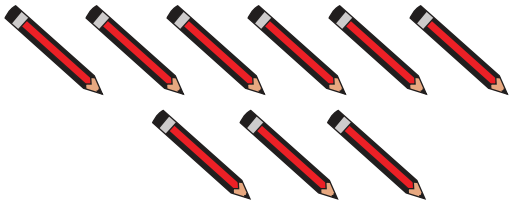

Odd / Even

2) 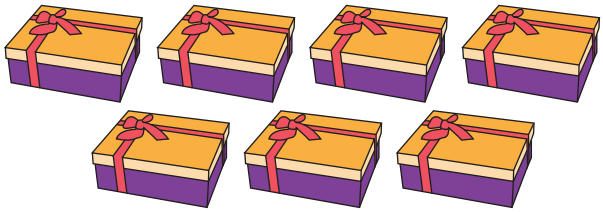

Odd / Even

3) 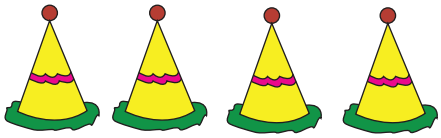

Odd / Even

4) 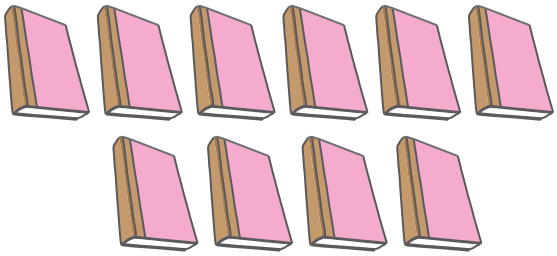

Odd / Even

5) 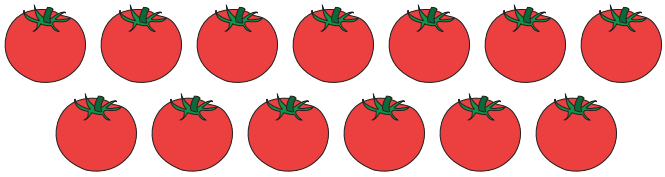

Odd / Even

# Odd / Even Numbers

Name _____

Score _____

**Answer key**

OES:11

Count the pictures. Determine the count as odd or even.

1) 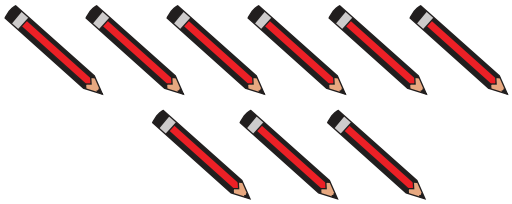

Odd / Even

2) 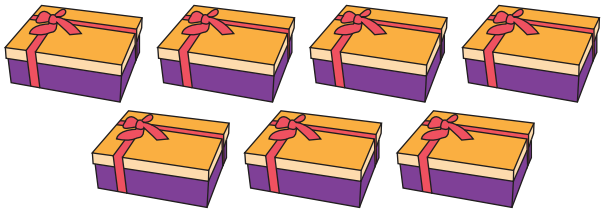

Odd / Even

3) 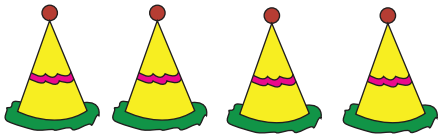

Odd / Even

4) 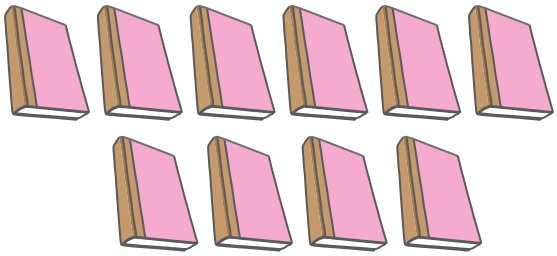

Odd / Even

5) 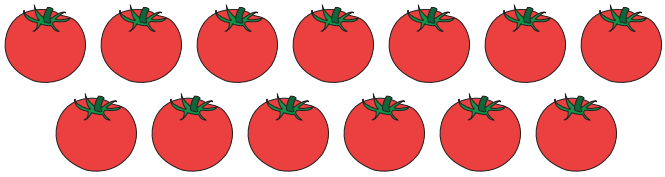

Odd / Even