Multiplication Sentence

Name _____

Score _____

MS:III:08

Find the number of groups and the number of objects in each group to form a multiplication sentence.

1)

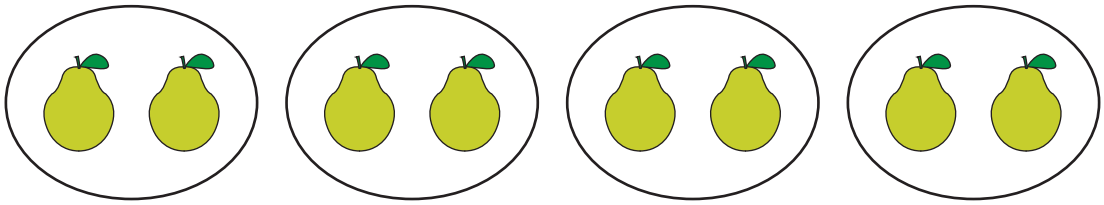

_____

2)

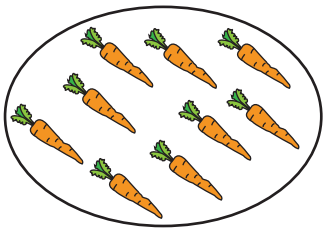

_____

3)

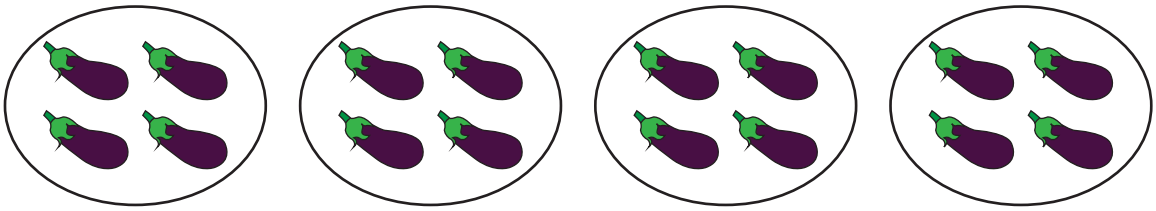

_____

4)

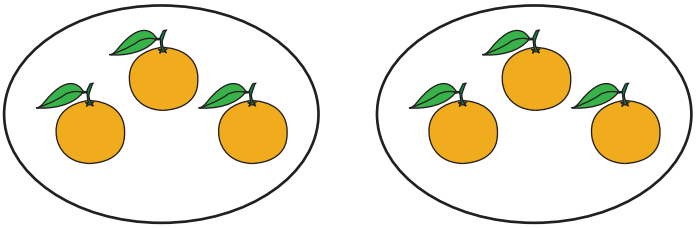

_____

5)

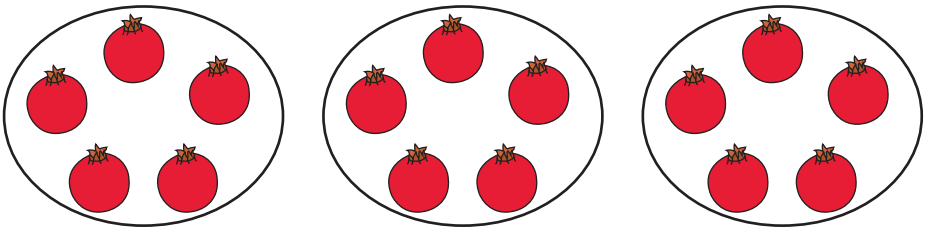

_____

Multiplication Sentence

Name _____

Score _____

Answer key

MS:III:08

Find the number of groups and the number of objects in each group to form a multiplication sentence.

1)

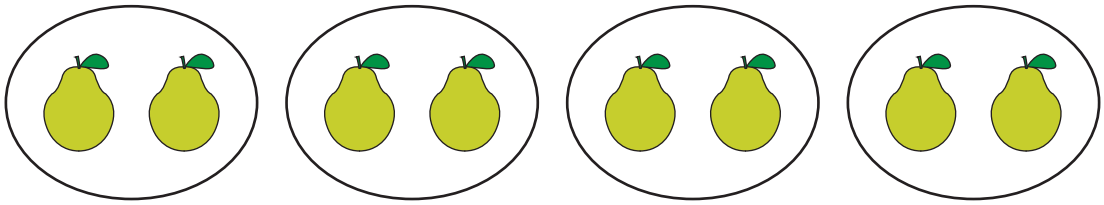

2 × 4 = 8

2)

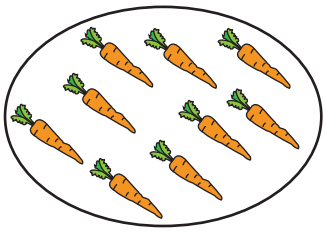

9 × 1 = 9

3)

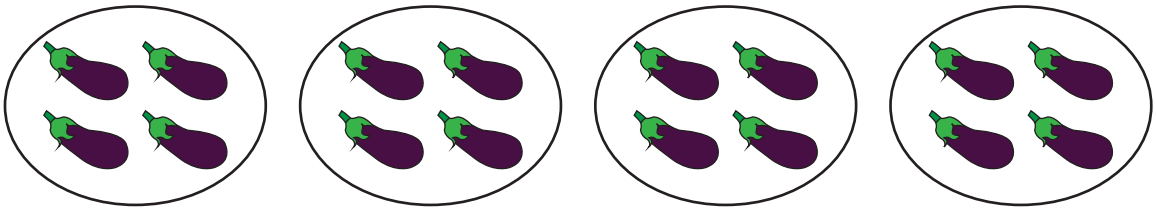

4 × 4 = 16

4)

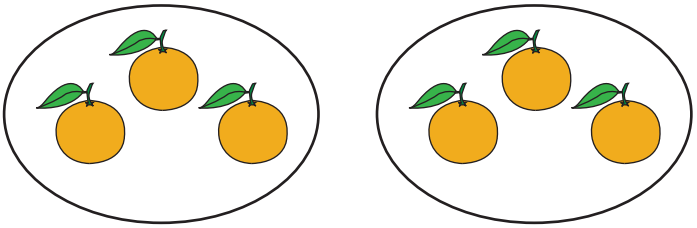

3 × 2 = 6

5)

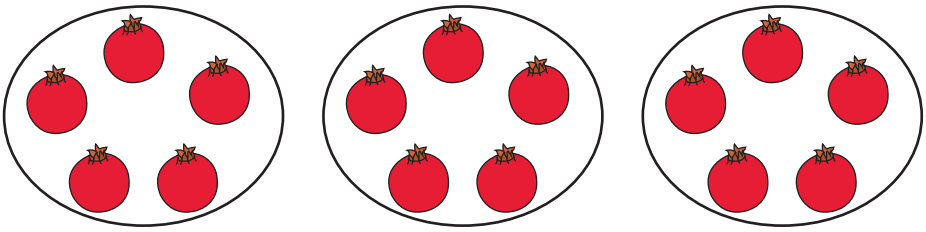

5 × 3 = 15