Identifying Quadrilaterals

Name _____

Score _____

IQ:02

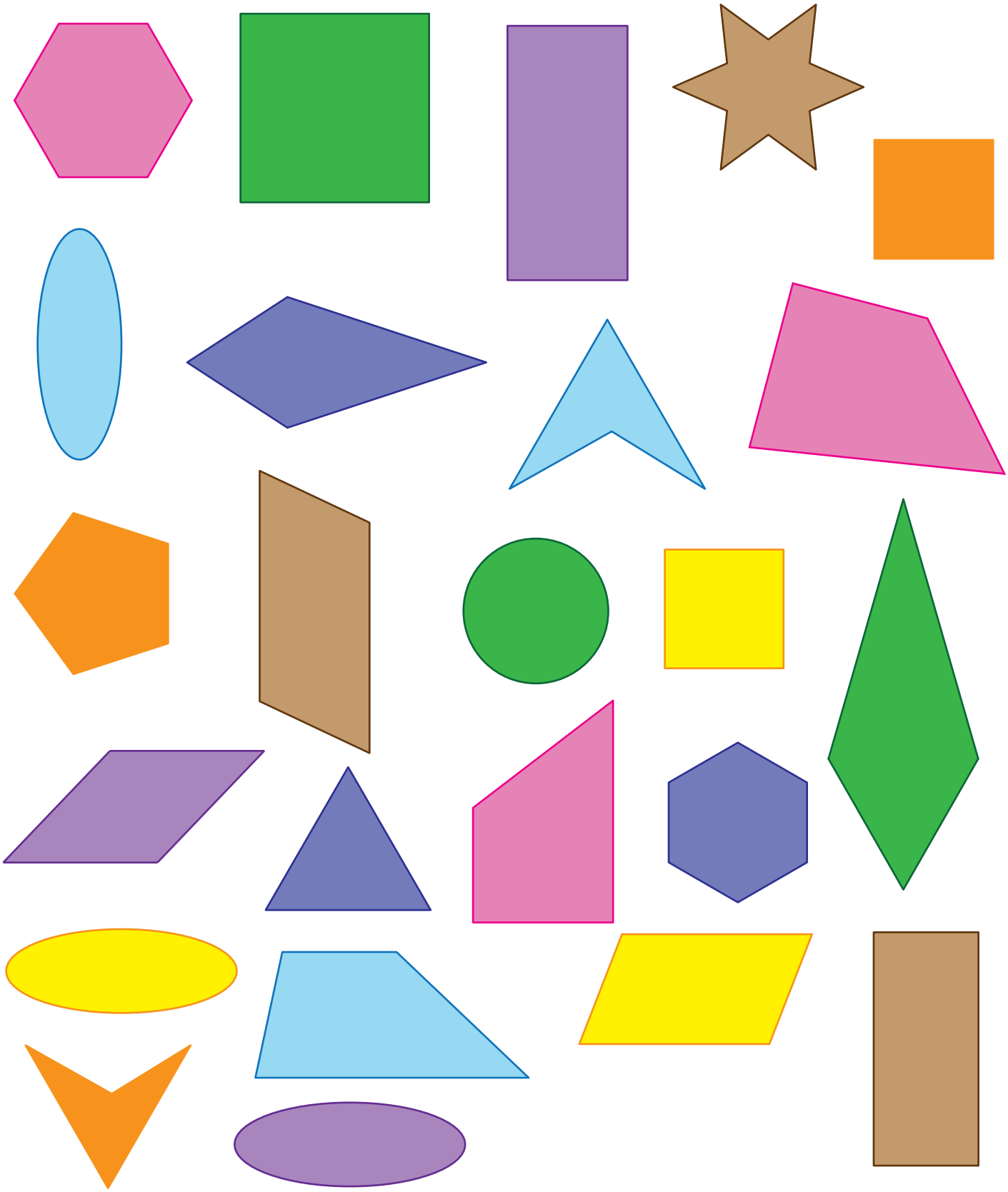

Count and write the number of quadrilateral shapes. _____

Identifying Quadrilaterals

Answer key

Name _____

Score _____

IQ:02

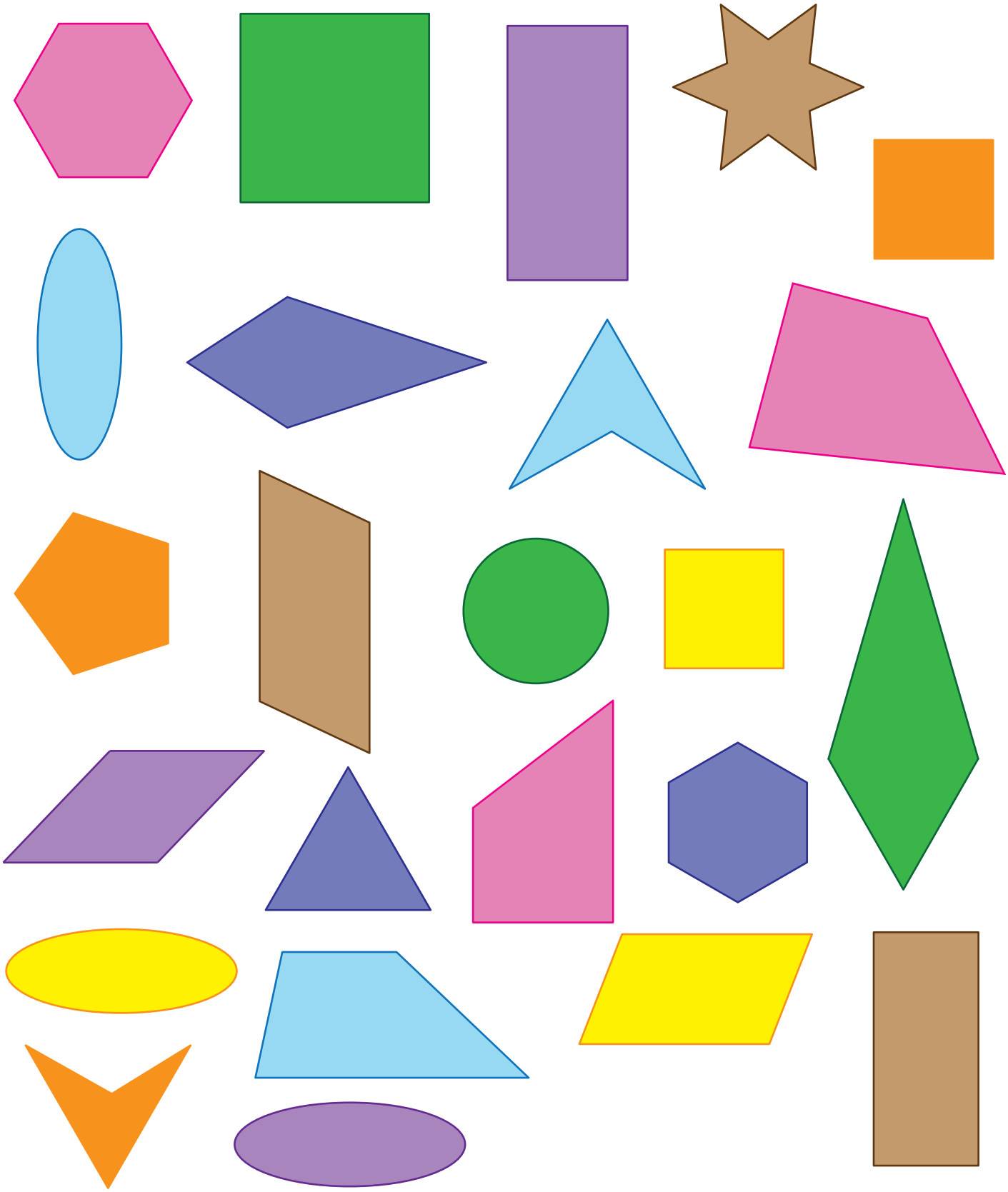

Count and write the number of quadrilateral shapes. 15