Halloween - Puzzle

Name _____

Score _____

HD:16

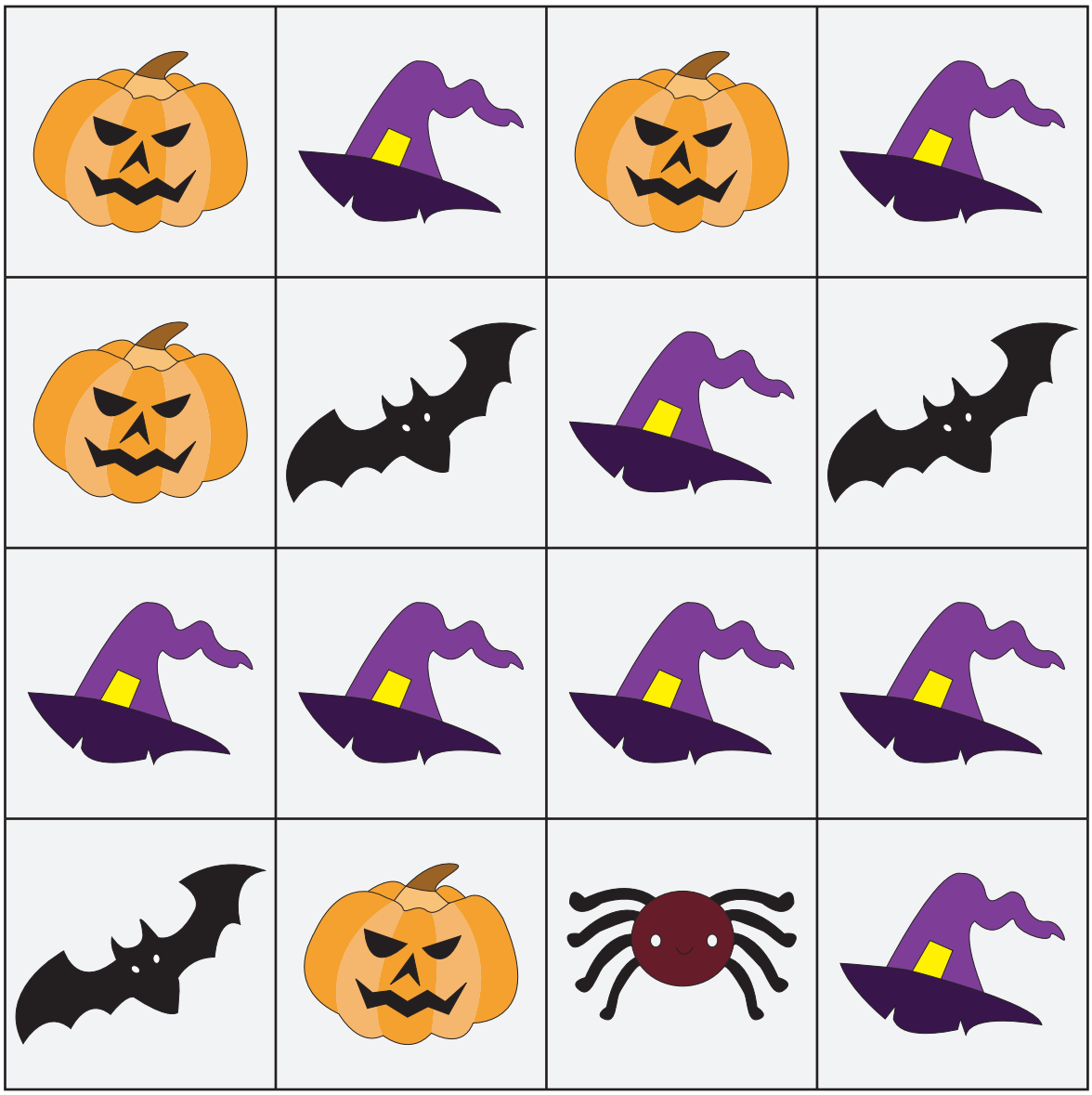

Each Halloween picture lies a different value from 2 to 9. Use the row totals to find out the value of each picture.

= 30

= 25

= 36

= 24

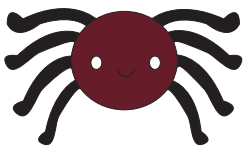

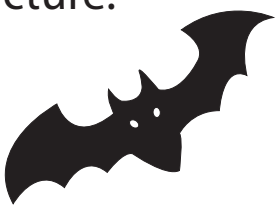

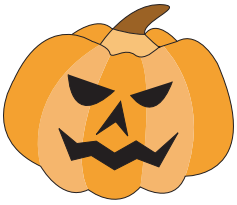

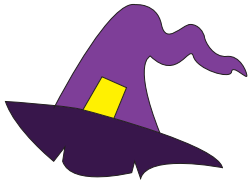

Write the value of each Halloween picture.

Halloween - Puzzle

Answer key

Name _____

Score _____

HD:16

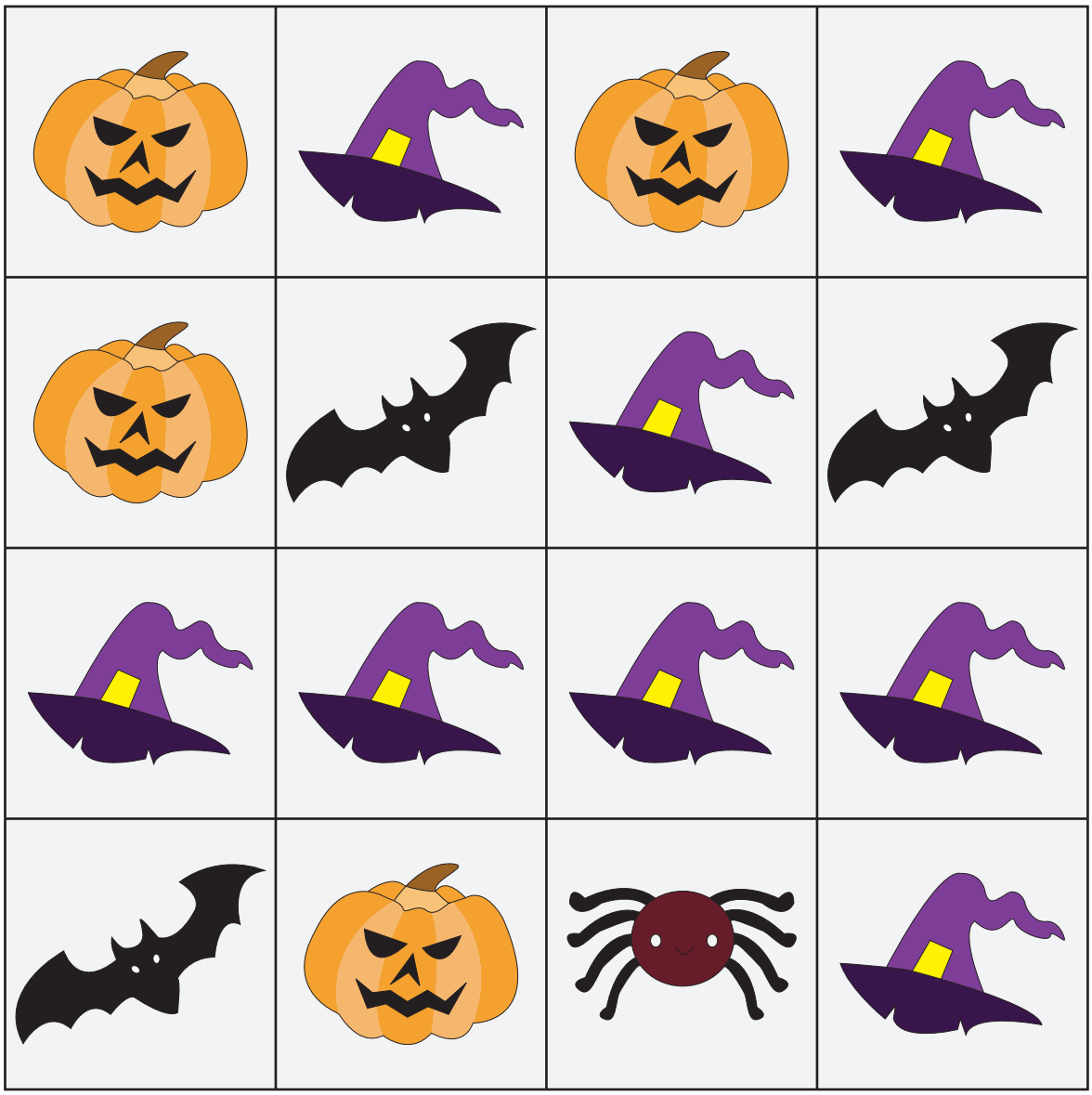

Each Halloween picture lies a different value from 2 to 9. Use the row totals to find out the value of each picture.

= 30

= 25

= 36

= 24

Write the value of each Halloween picture.

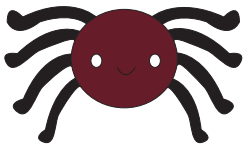

4

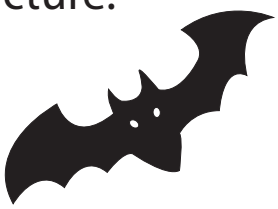

5

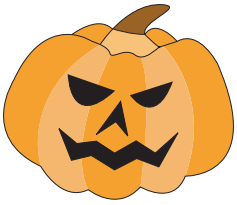

6

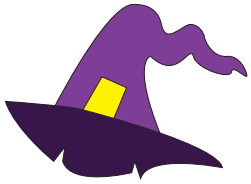

9