Actual Count Vs The Estimate

Name _____

Score _____

EN:09

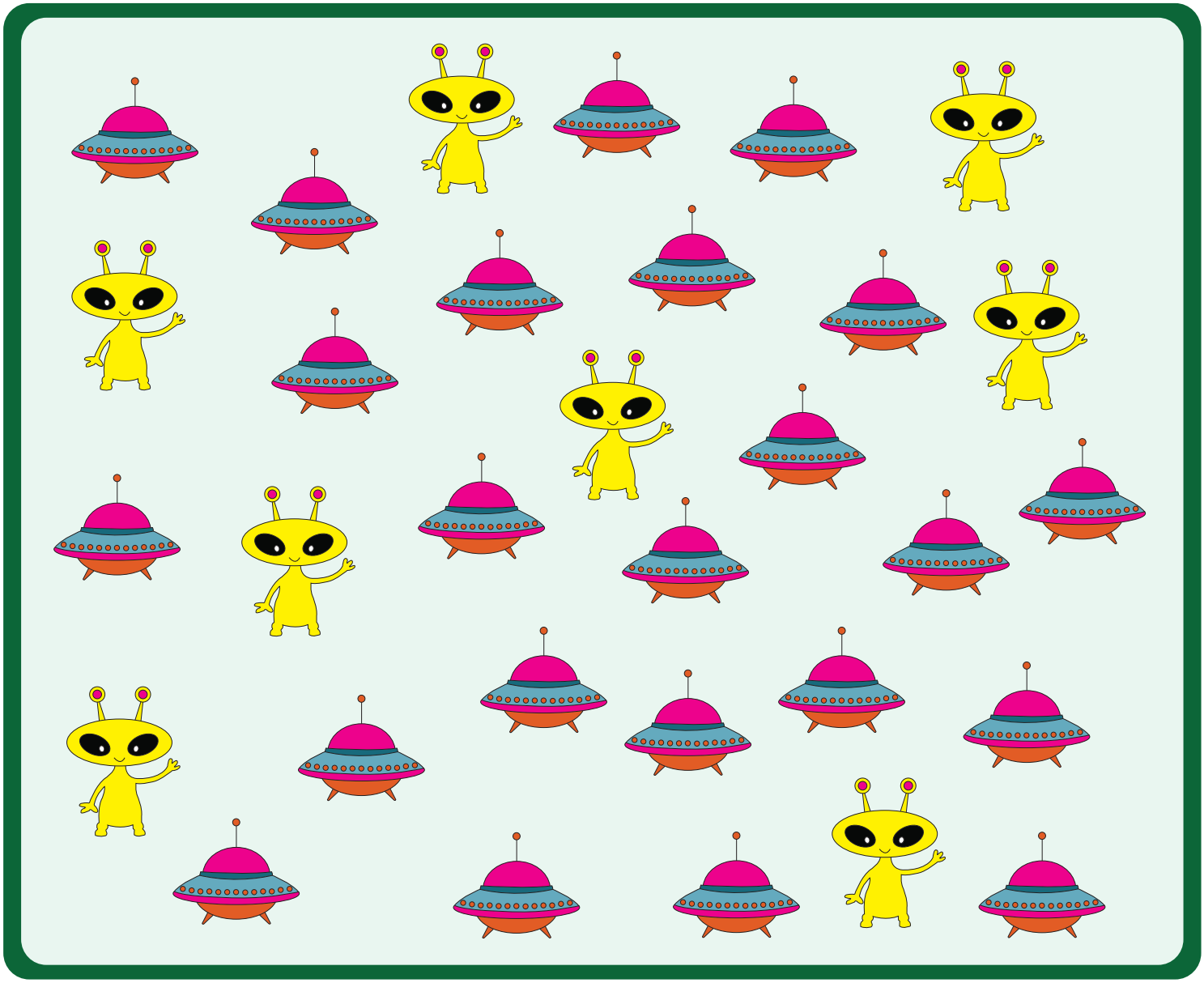

1) What is the estimate of 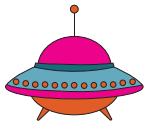 ? a) about 10 b) about 20

2) What is the actual count of 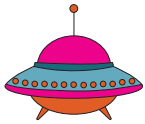 ? _____

3) What is the estimate of 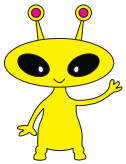 ? a) about 10 b) about 20

4) What is the actual count of 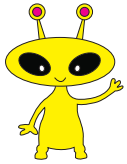 ? _____

Actual Count Vs The Estimate

Name _____

Score _____

Answer key

EN:09

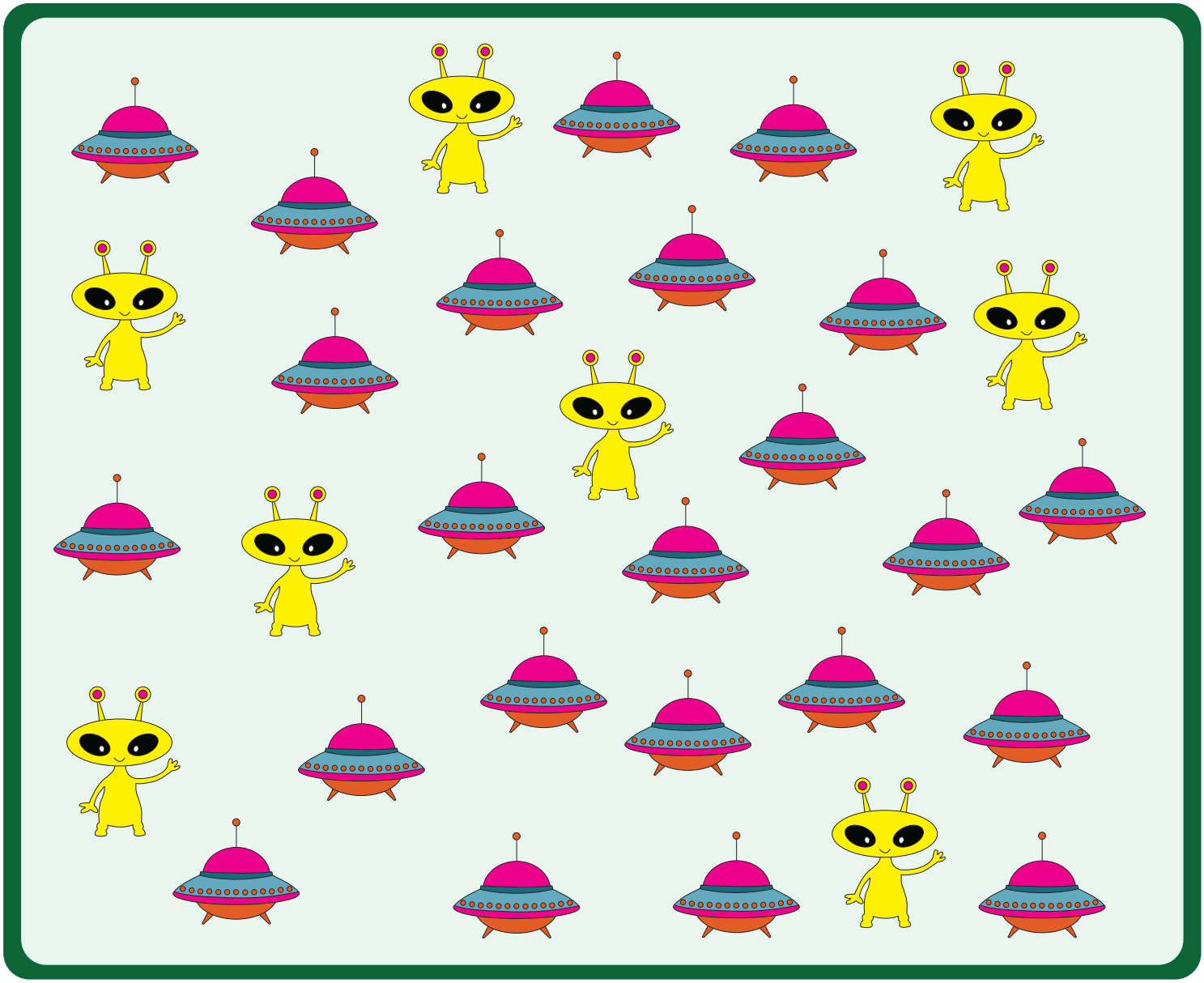

1) What is the estimate of 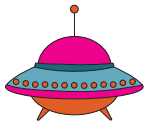 ?

a) about 10 b) about 20 ✓

2) What is the actual count of 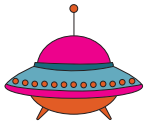 ?

23

3) What is the estimate of 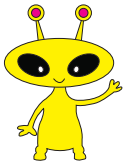 ?

a) about 10 ✓ b) about 20

4) What is the actual count of 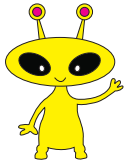 ?

8