Actual Count Vs The Estimate

Name _____

Score _____

EN:08

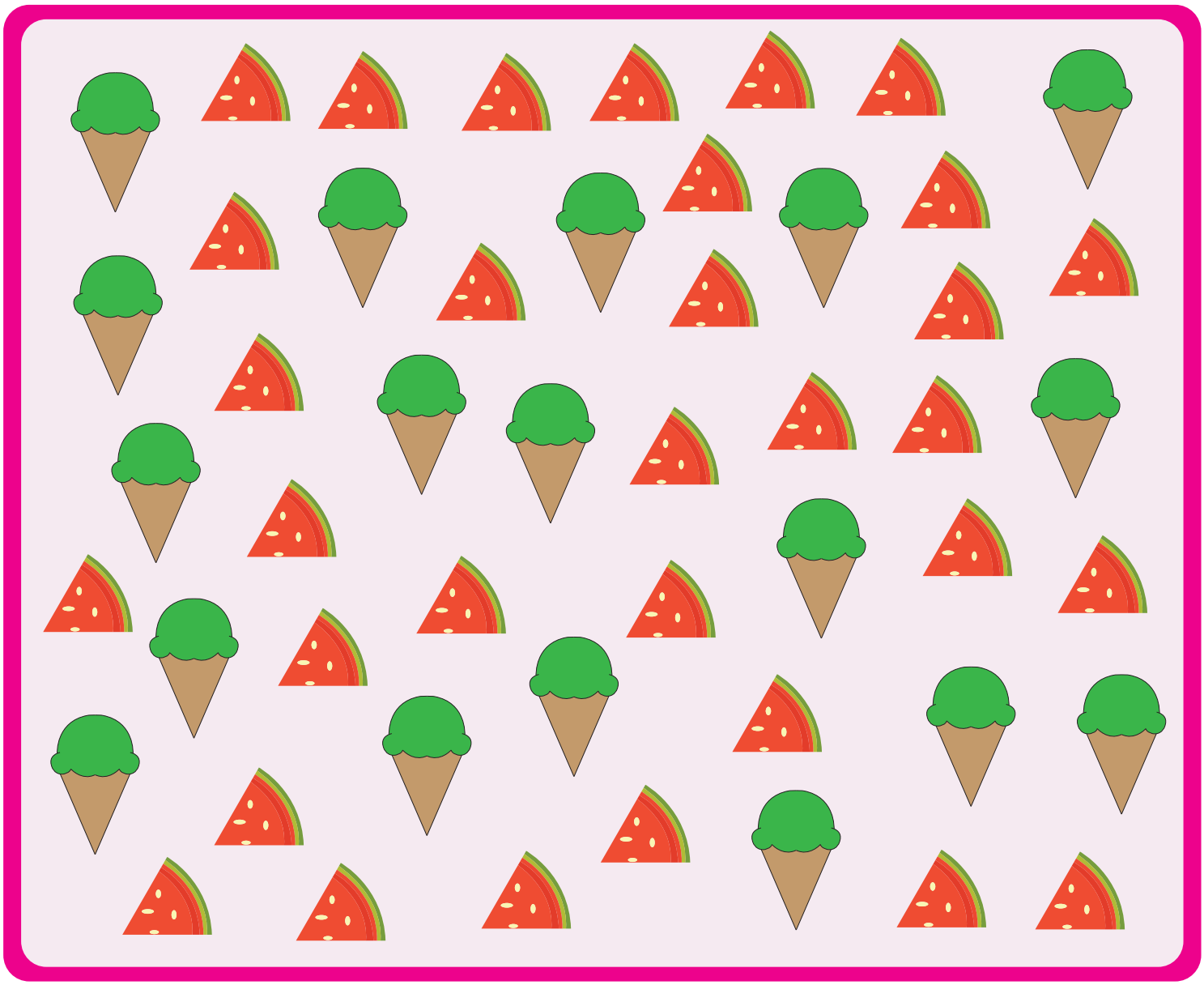

1) What is the estimate of 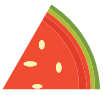 ? a) about 20 b) about 30

2) What is the actual count of 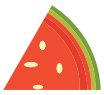 ? _____

3) What is the estimate of 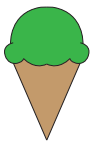 ? a) about 20 b) about 30

4) What is the actual count of 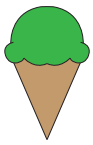 ? _____

Actual Count Vs The Estimate

Name _____

Score _____

Answer key

EN:08

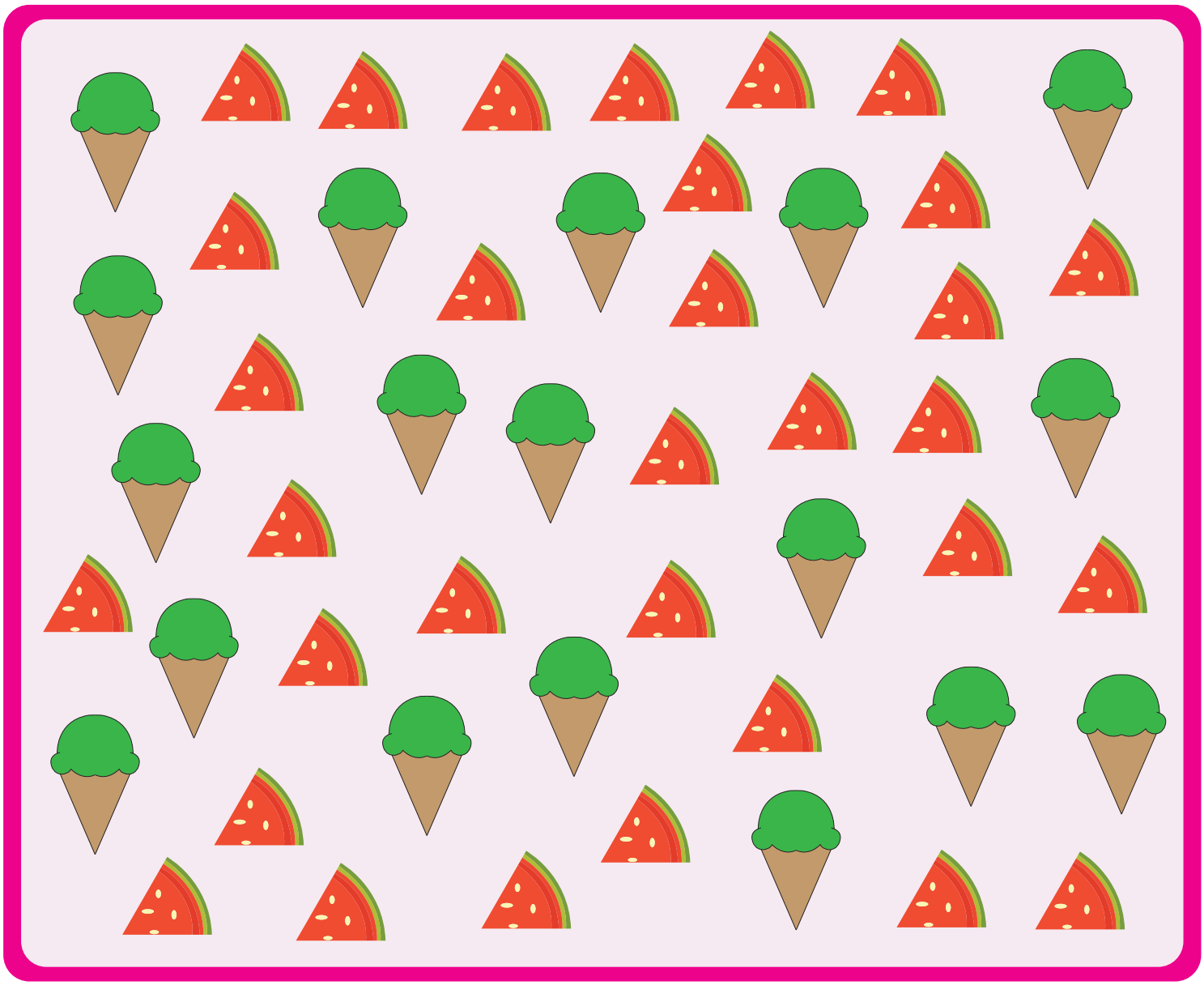

1) What is the estimate of 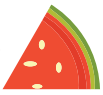 ?

a) about 20 b) about 30 ✓

2) What is the actual count of 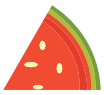 ?

32

3) What is the estimate of 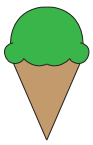 ?

a) about 20 ✓ b) about 30

4) What is the actual count of 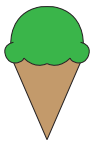 ?

18