Estimate the Objects

Name _____

Score _____

EN:04

Estimate the objects shown in each box.

1)

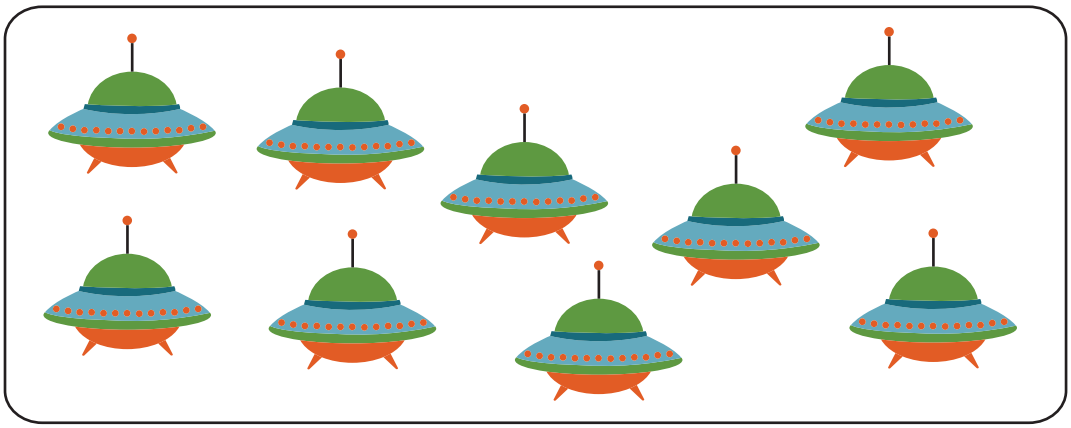

a) about 10

b) about 20

2)

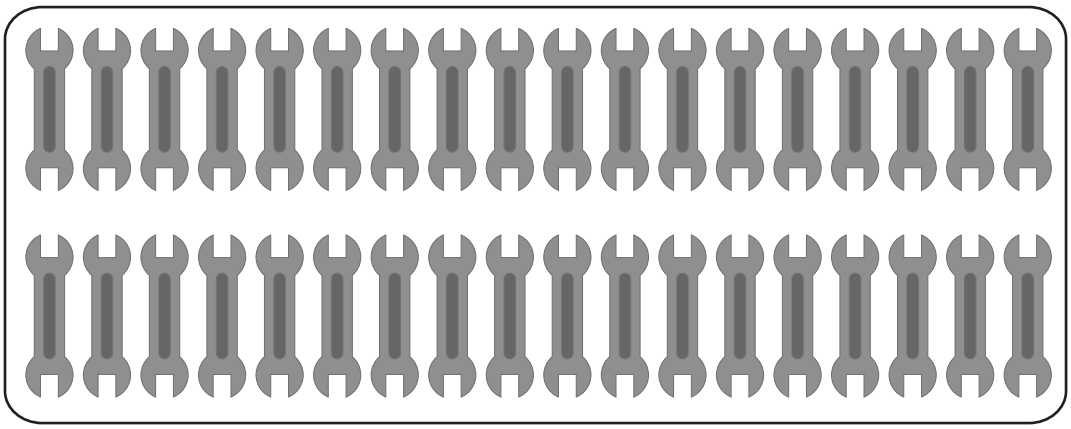

a) about 30

b) about 40

3)

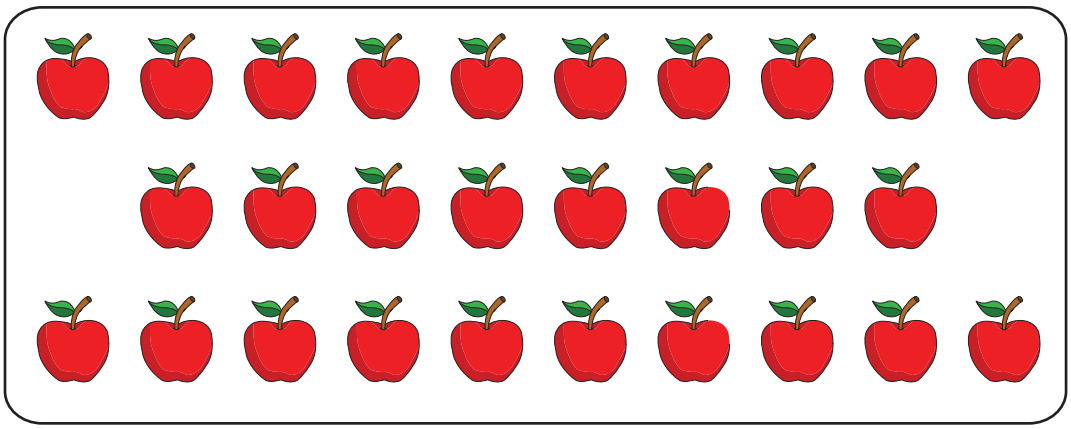

a) about 10

b) about 30

4)

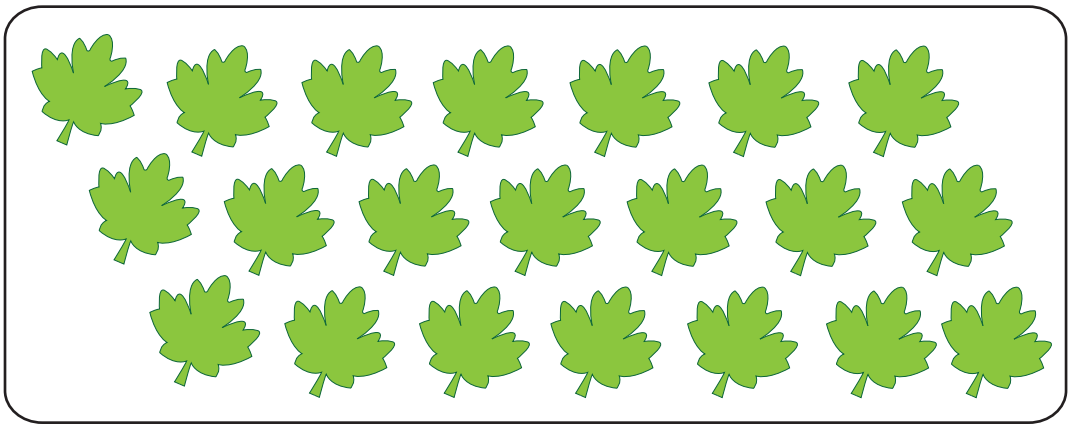

a) about 20

b) about 30

Estimate the Objects

Name _____

Score _____

Answer key

EN:04

Estimate the objects shown in each box.

1)

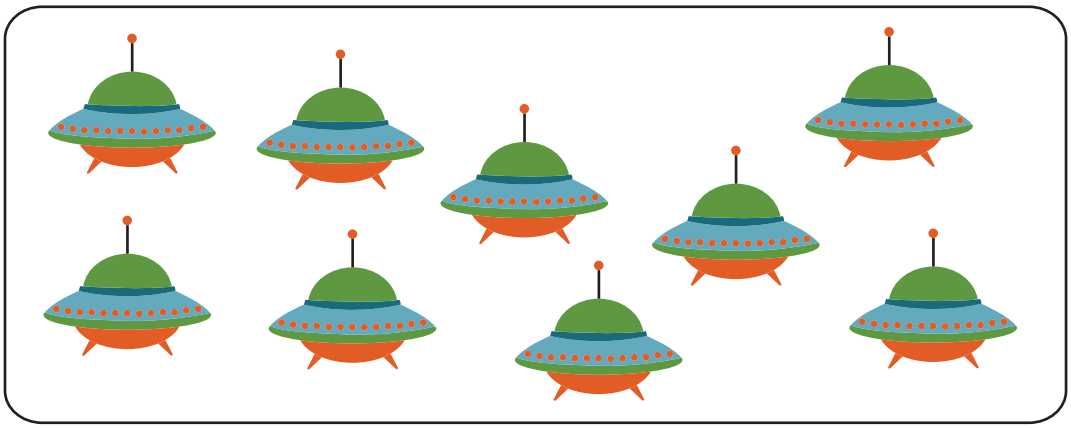

a) about 10 ✓

b) about 20

2)

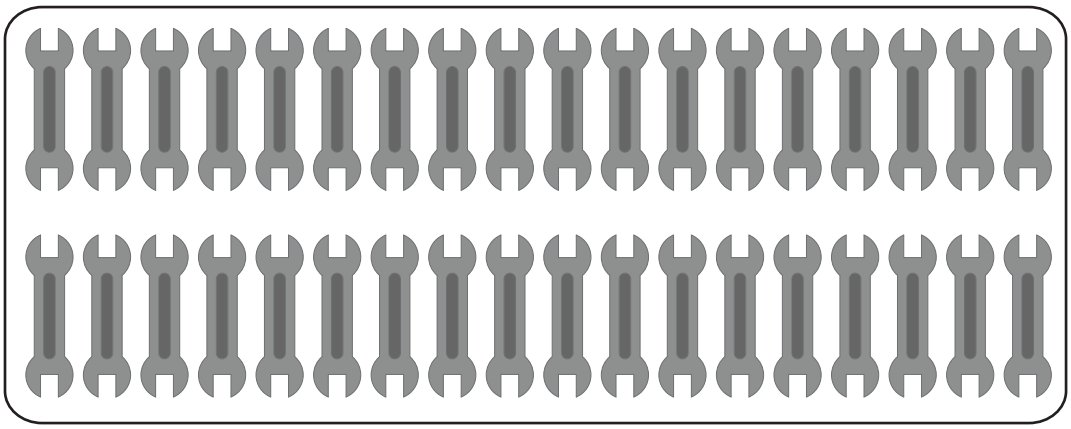

a) about 30

b) about 40 ✓

3)

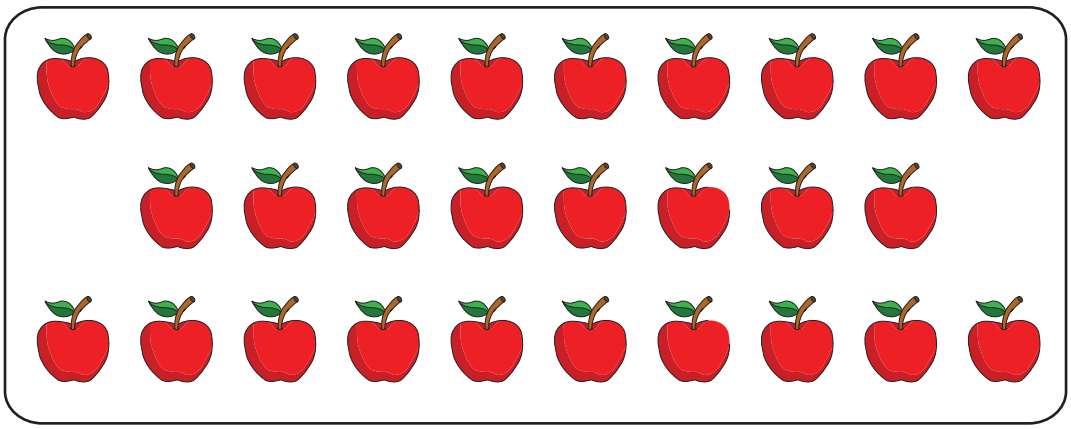

a) about 10

b) about 30 ✓

4)

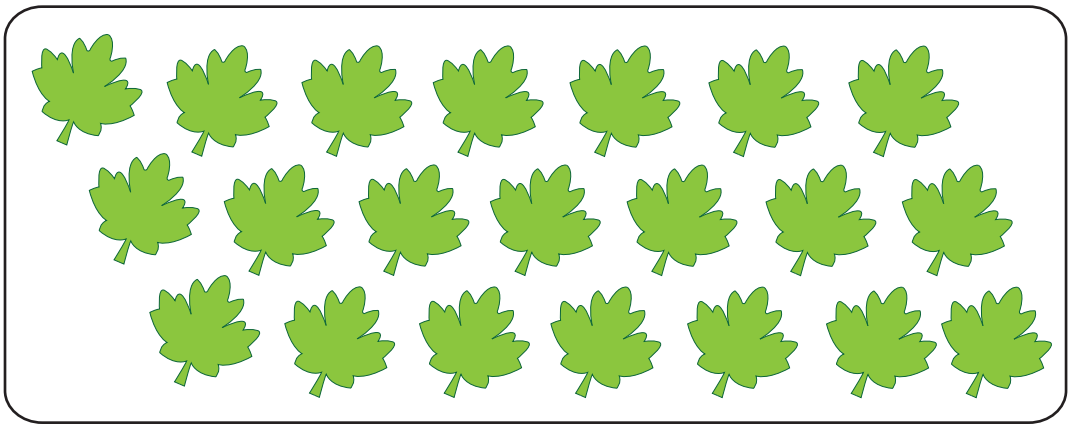

a) about 20 ✓

b) about 30