Estimate and Actual Count

Name _____

Score _____

EN:01

Estimate the number of shapes given in each box. Also count the actual number of shapes.

1)

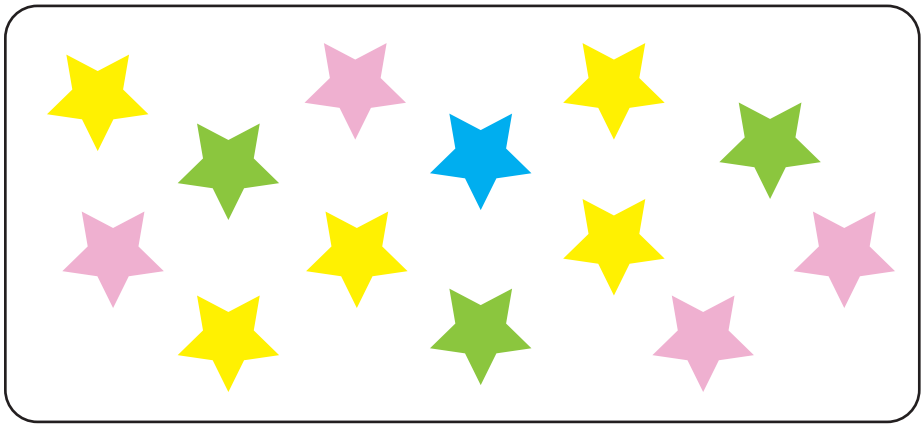

Estimate : _____

Actual : _____

2)

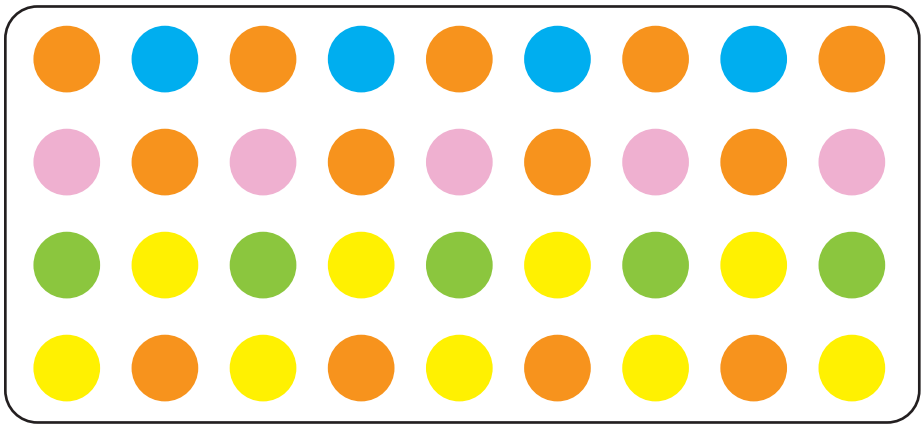

Estimate : _____

Actual : _____

3)

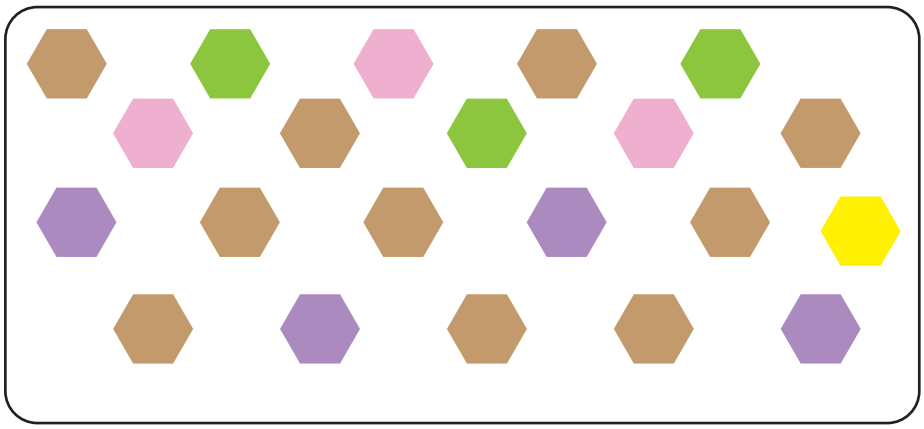

Estimate : _____

Actual : _____

4)

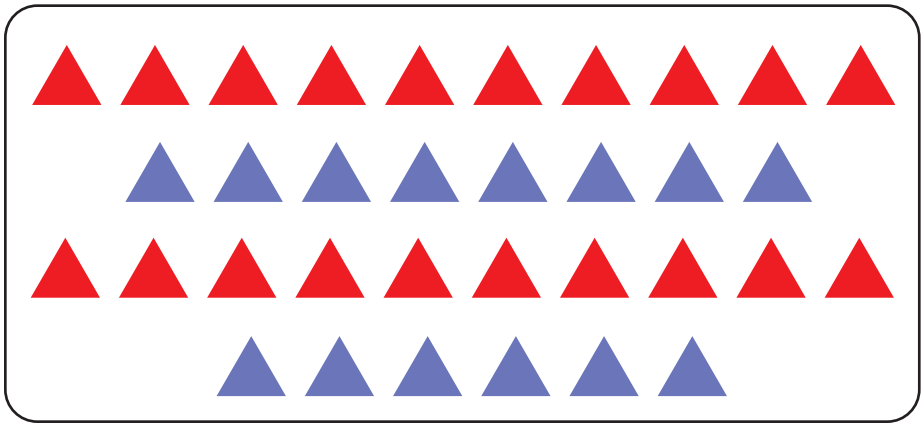

Estimate : _____

Actual : _____

Estimate and Actual Count

Answer key

Name _____

Score _____

EN:01

Estimate the number of shapes given in each box. Also count the actual number of shapes.

1)

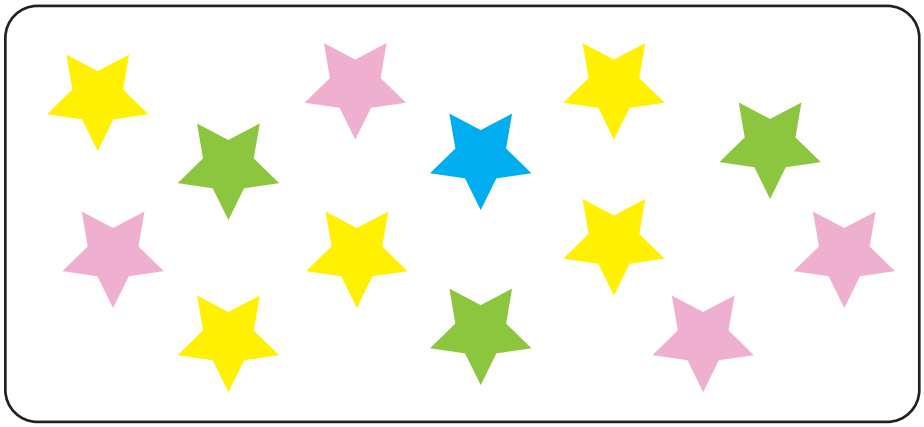

Estimate : **about 10**

Actual : **13**

2)

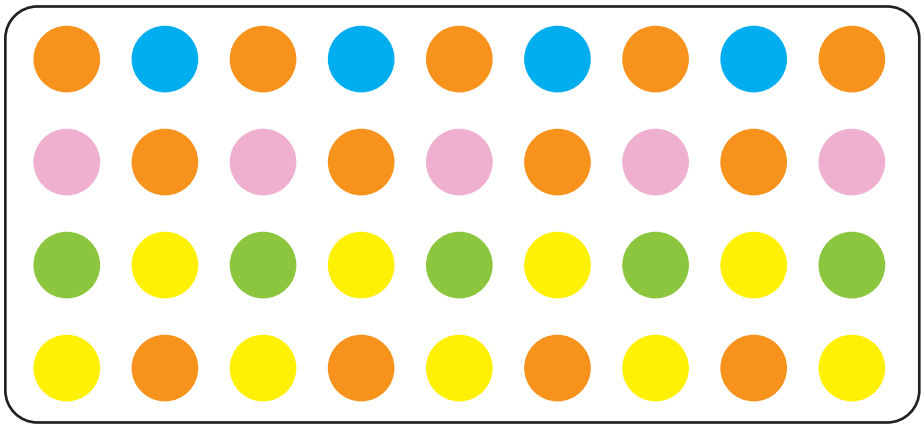

Estimate : **about 40**

Actual : **36**

3)

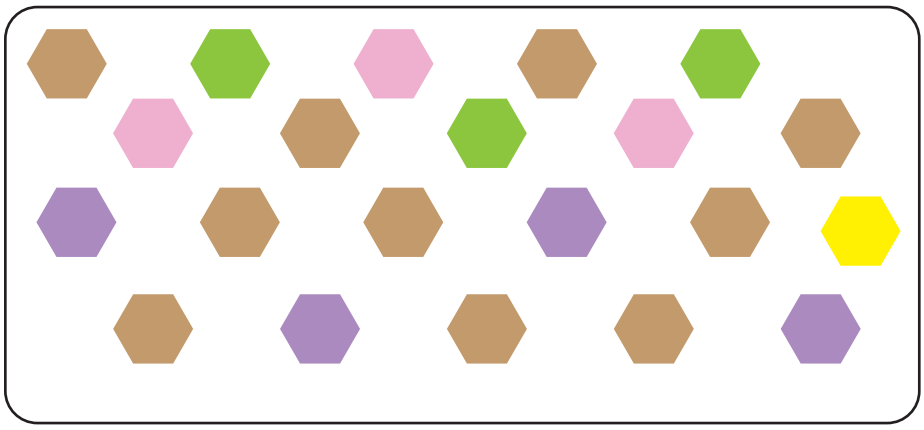

Estimate : **about 20**

Actual : **21**

4)

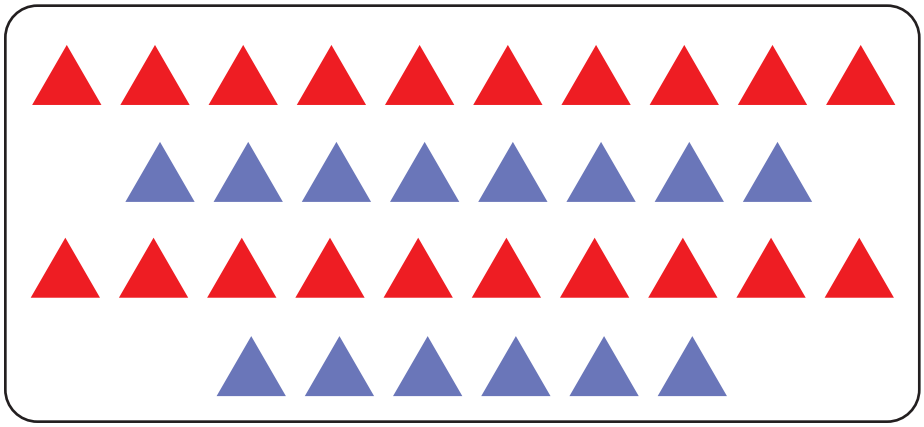

Estimate : **about 30**

Actual : **34**