Easter Day - Picture Addition

Name _____

Score _____

ED:13

Count and add the objects. Write the sum in the boxes given below.

1) 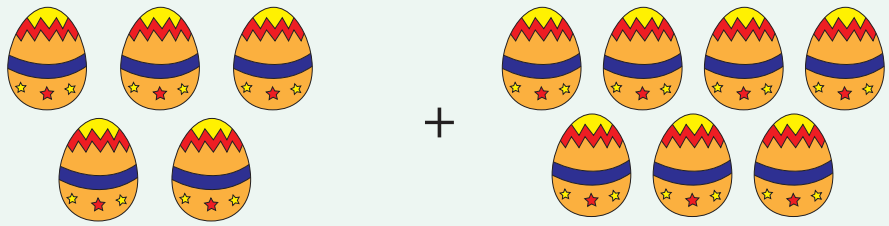

2) 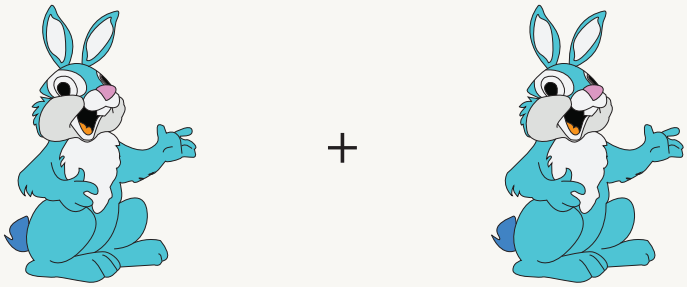

3) 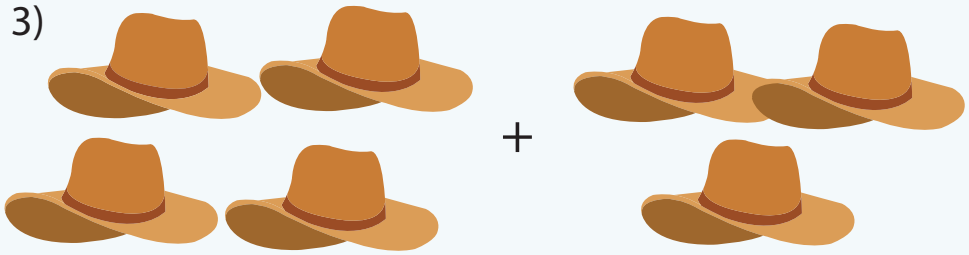

4) 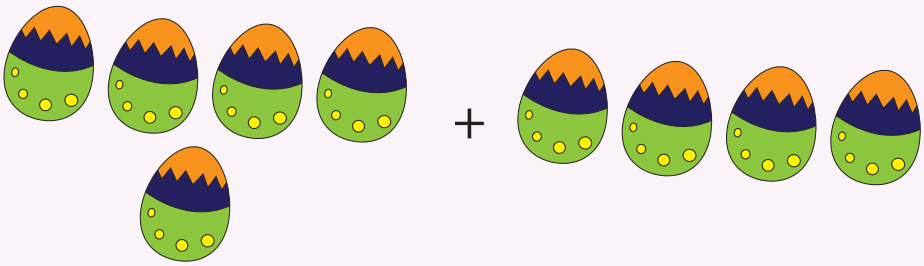

5) 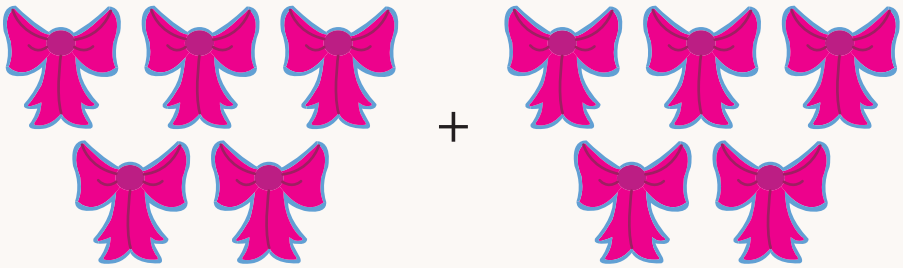

Easter Day - Picture Addition

Answer key

Name _____

Score _____

ED:13

Count and add the objects. Write the sum in the boxes given below.

1) 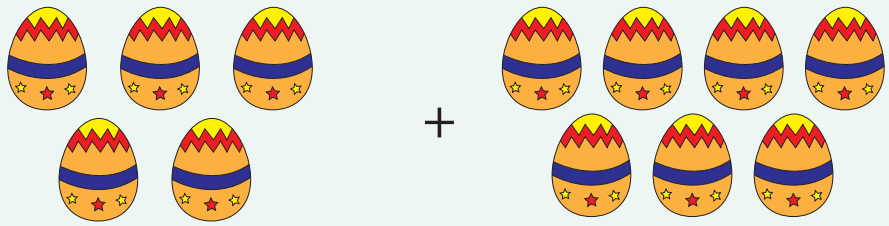 = **12**

2) 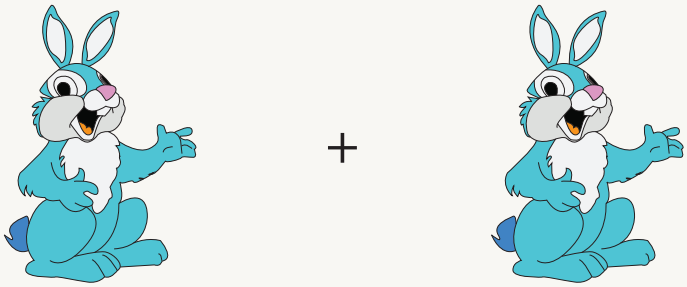 = **2**

3) 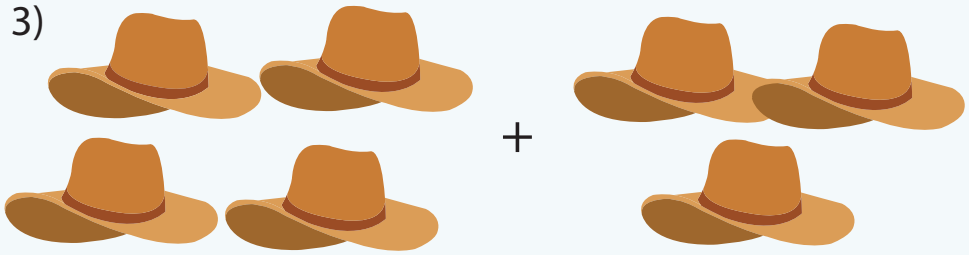 = **7**

4) 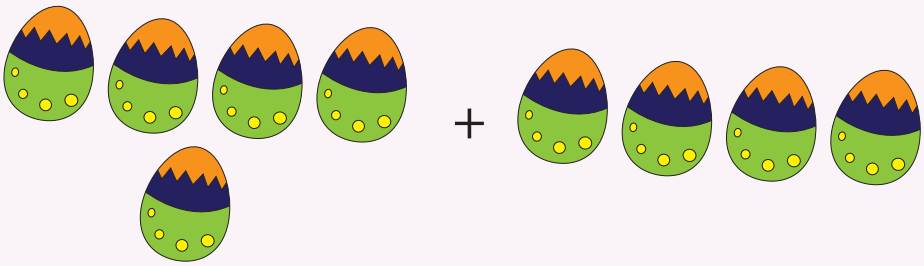 = **9**

5) 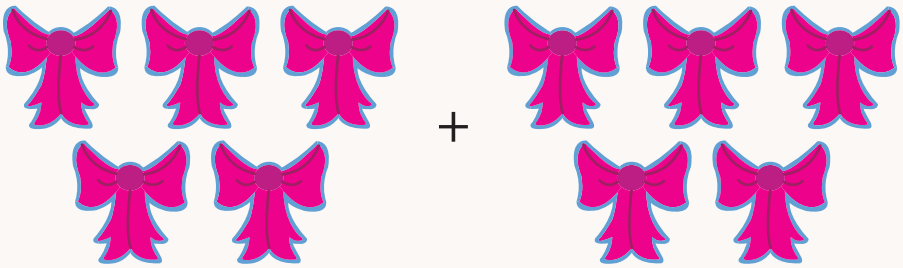 = **10**