TYPES OF TRIANGLES

Name _____

Score _____

CT:33

Complete the table.

Triangle	Equilateral	Isosceles	Scalene	Acute	Right	Obtuse
1) 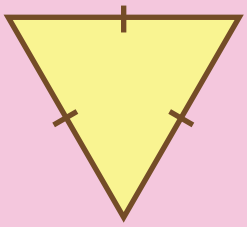	✓			✓		
2) 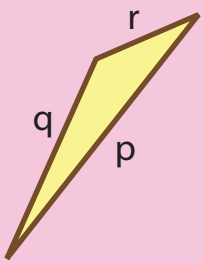						
3) 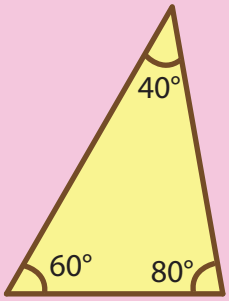						
4) 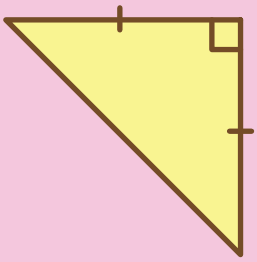						
5) 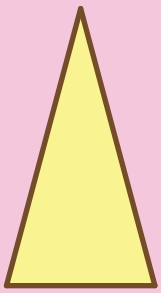						

TYPES OF TRIANGLES

Answer key

Name _____

Score _____

CT:33

Complete the table.

Triangle	Equilateral	Isosceles	Scalene	Acute	Right	Obtuse
1) 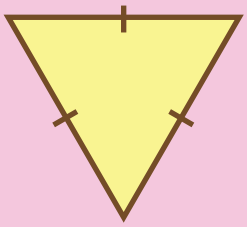	✓			✓		
2) 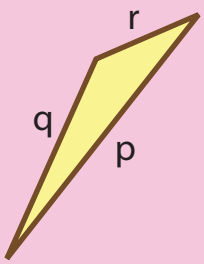			✓			✓
3) 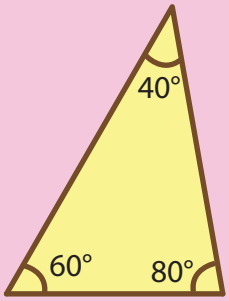			✓	✓		
4) 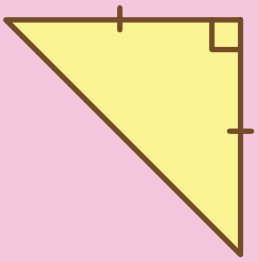		✓			✓	
5) 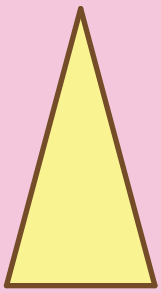		✓		✓		