TYPES OF TRIANGLES

Name _____

Score _____

CT:31

Complete the table.

Triangle	Equilateral	Isosceles	Scalene	Acute	Right	Obtuse
1) 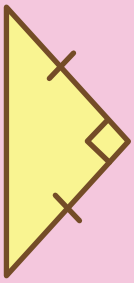		✓			✓	
2) 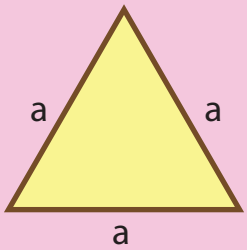						
3) 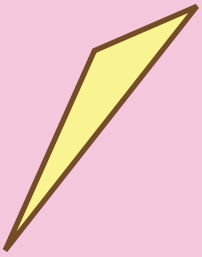						
4) 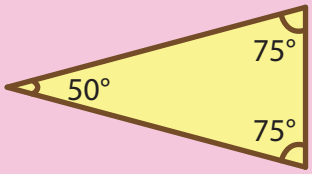						
5) 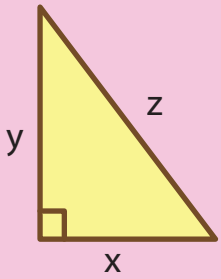						

TYPES OF TRIANGLES

Answer key

Name _____

Score _____

CT:31

Complete the table.

Triangle	Equilateral	Isosceles	Scalene	Acute	Right	Obtuse
1) 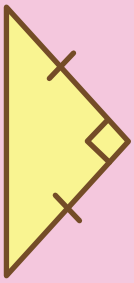		✓			✓	
2) 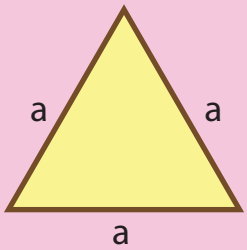	✓			✓		
3) 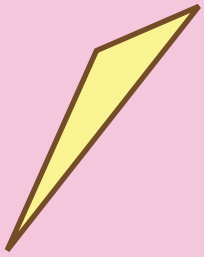			✓			✓
4) 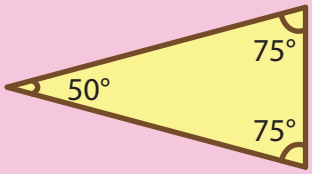		✓		✓		
5) 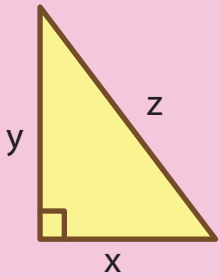			✓		✓	