TYPES OF TRIANGLES

Name _____

Score _____

CT:30

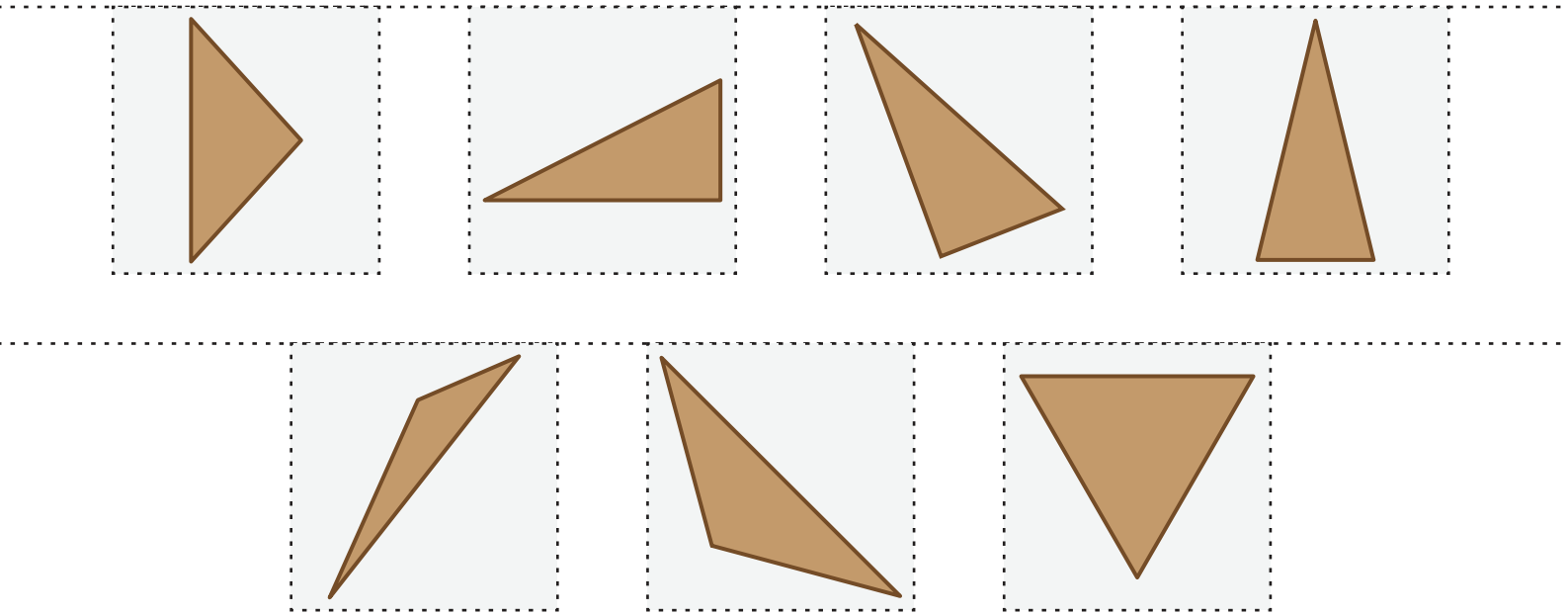

Cut the triangles given below and paste them in the right boxes.

	ACUTE	RIGHT	OBTUSE
EQUILATERAL			
ISOSCELES			
SCALENE			

TYPES OF TRIANGLES

Answer key

Name _____

Score _____

CT:30

Cut the triangles given below and paste them in the right boxes.

	ACUTE	RIGHT	OBTUSE
EQUILATERAL	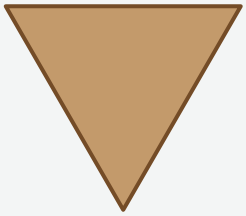		
ISOSCELES	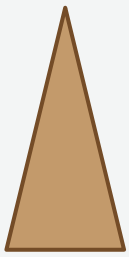	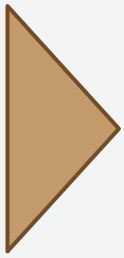	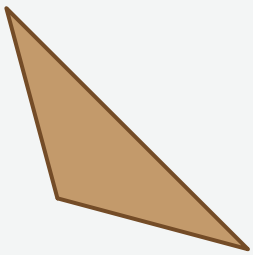
SCALENE	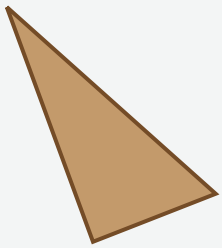	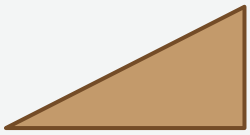	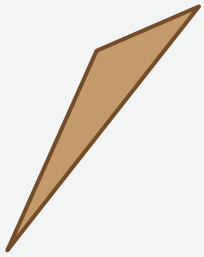

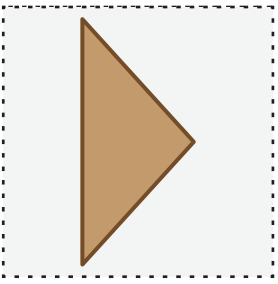
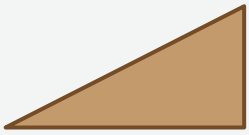
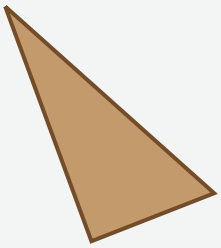
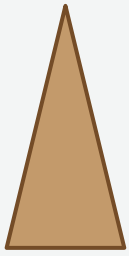
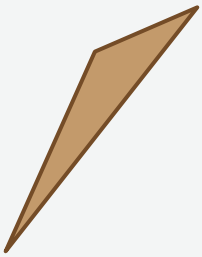
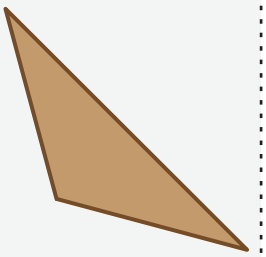
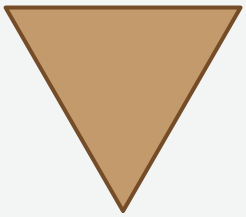