SYMMETRY

Name _____

Score _____

CS:21

Draw the lines of symmetry for the objects shown below.

1)

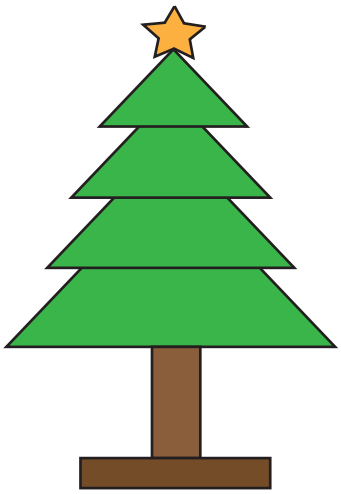

2)

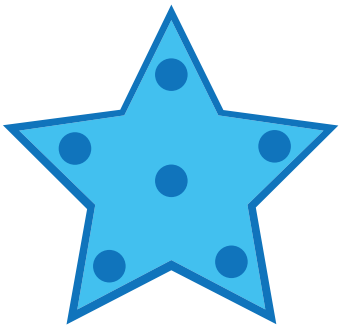

3)

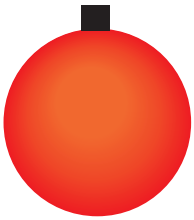

4)

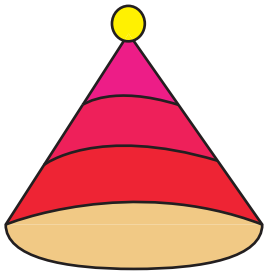

5)

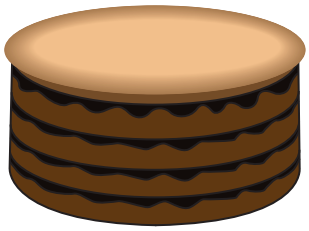

6)

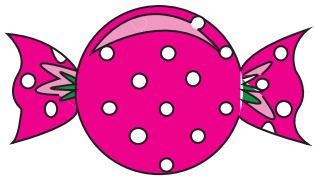

SYMMETRY

Answer key

Name _____

Score _____

CS:21

Draw the lines of symmetry for the objects shown below.

1)

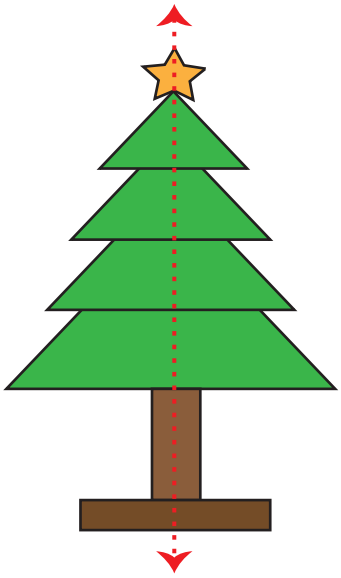

2)

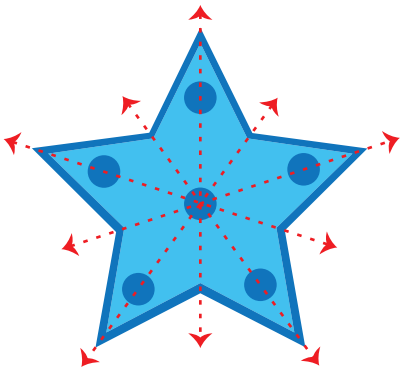

3)

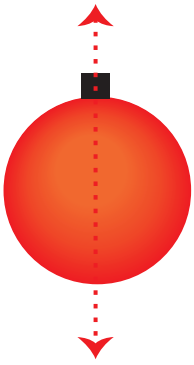

4)

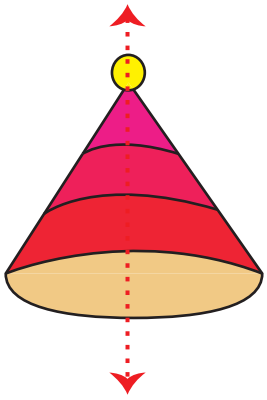

5)

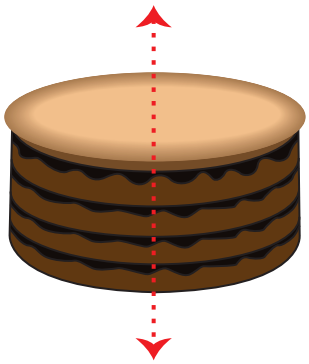

6)

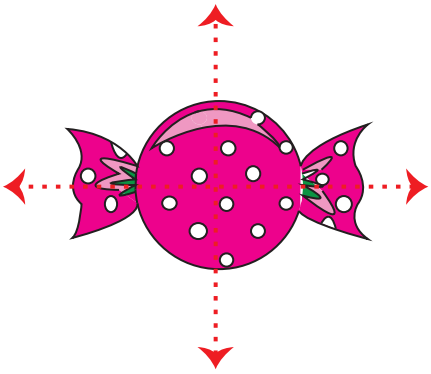