Matching 3D Shapes

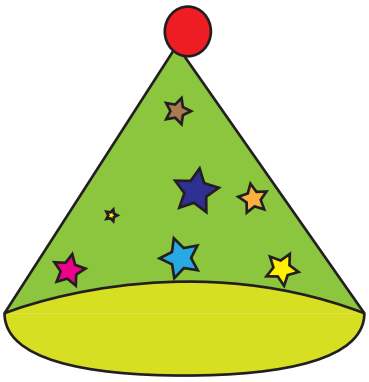

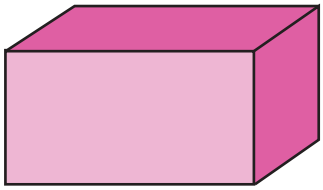

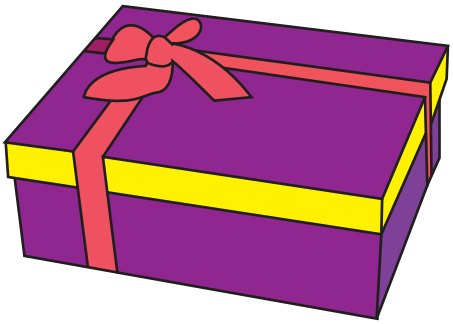

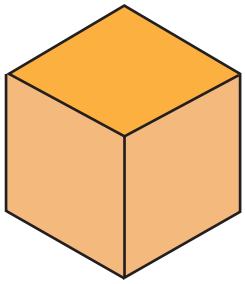

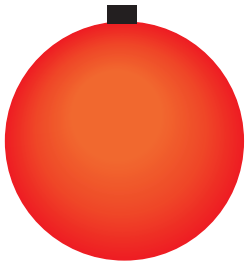

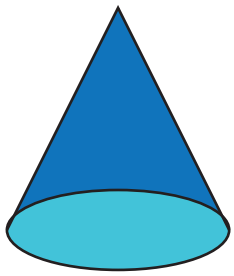

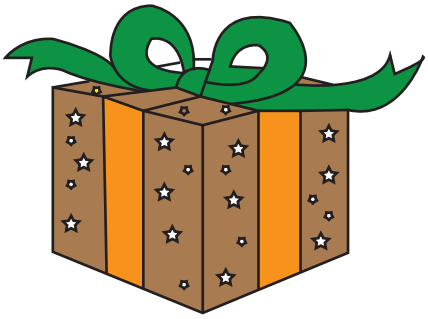

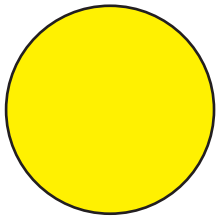

Name _____

Score _____

CS:20

Matching 3D Shapes

Name _____

Score _____

Answer key

CS:20

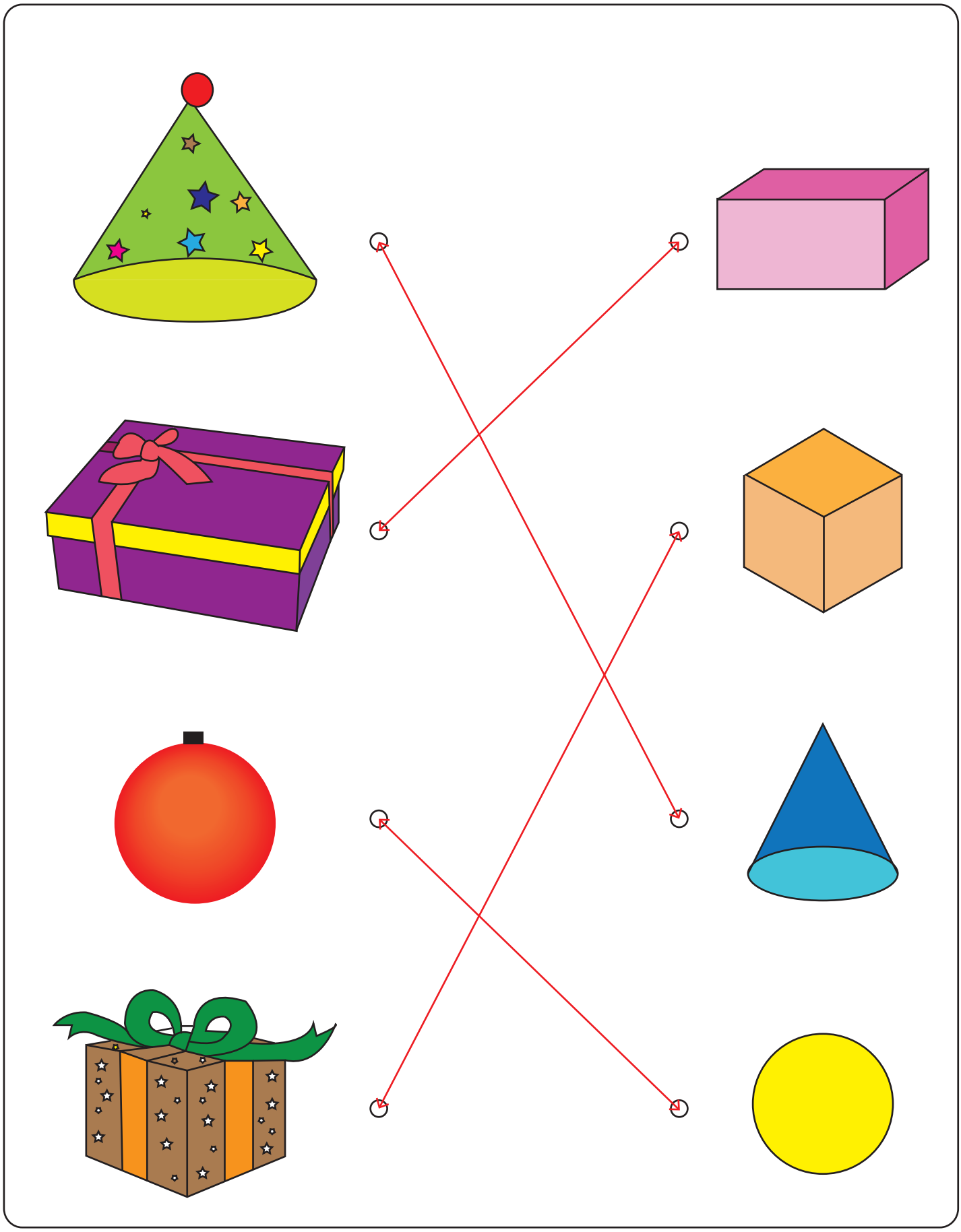