2 D-SHAPES

Name _____

Score _____

CS:19

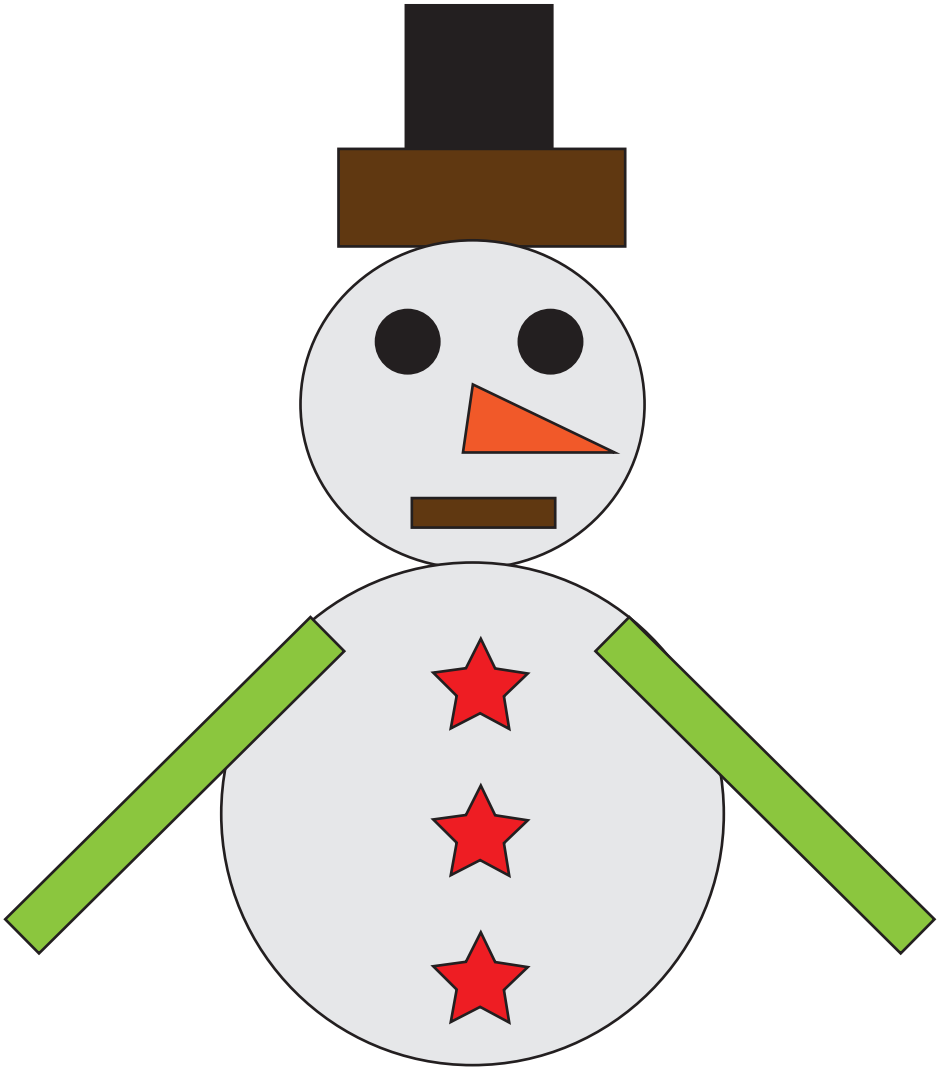

Count the number of shapes of each kind used in the snowman.

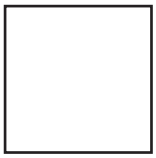 _____

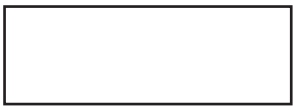 _____

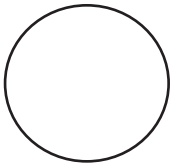 _____

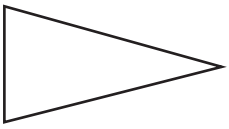 _____

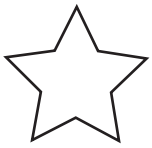 _____

Name _____

Score _____

2 D-SHAPES

Answer key

CS:19

Count the number of shapes of each kind used in the snowman.

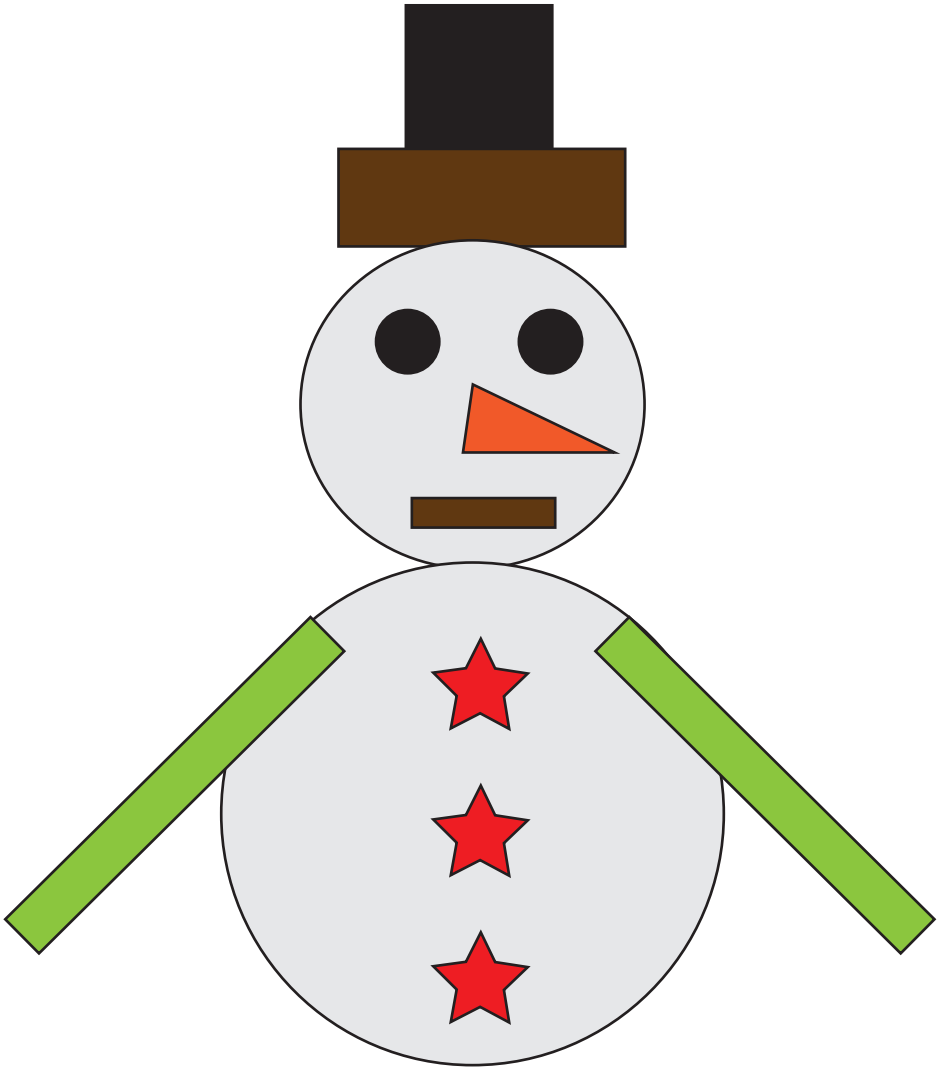

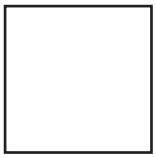

1

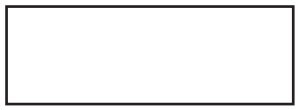

4

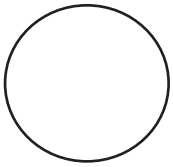

4

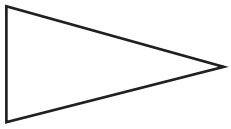

1

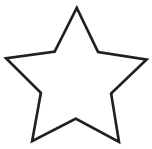

3