ODD OR EVEN

Name _____

Score _____

CS:16

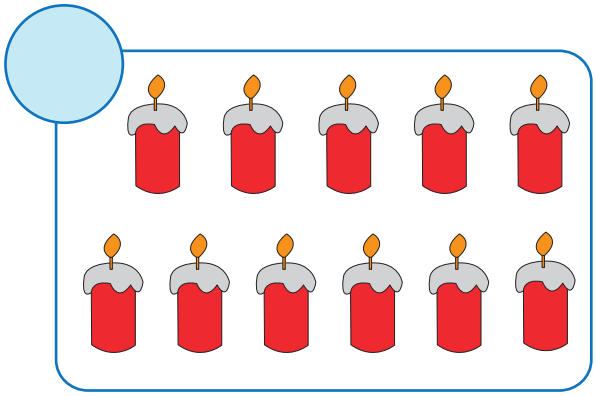

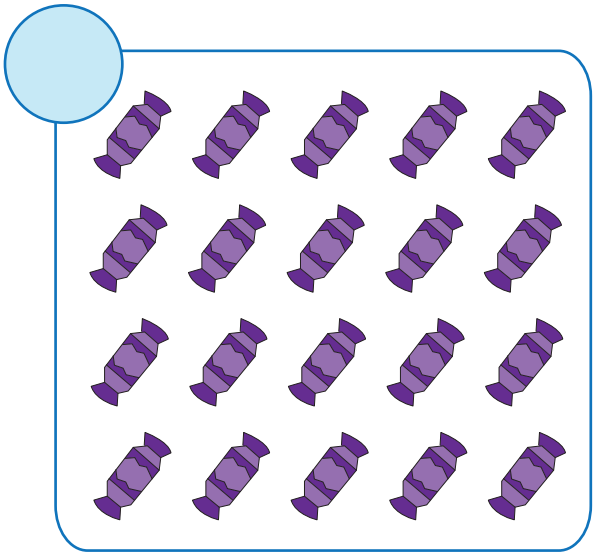

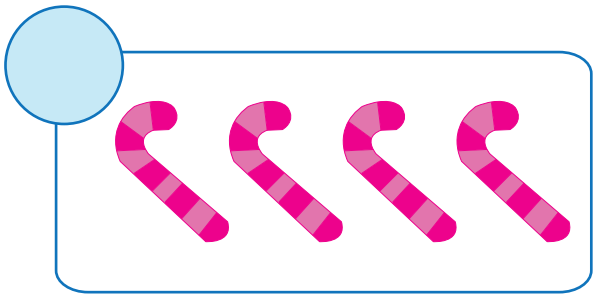

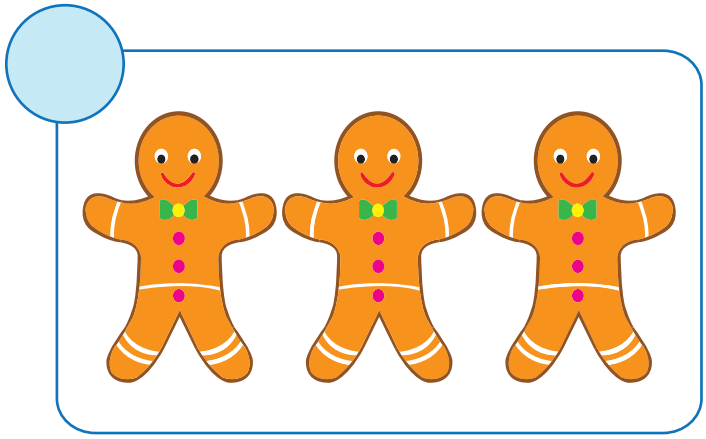

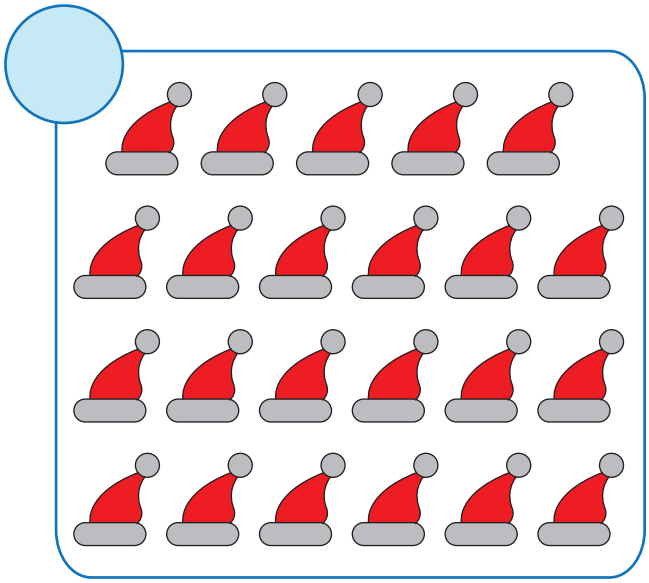

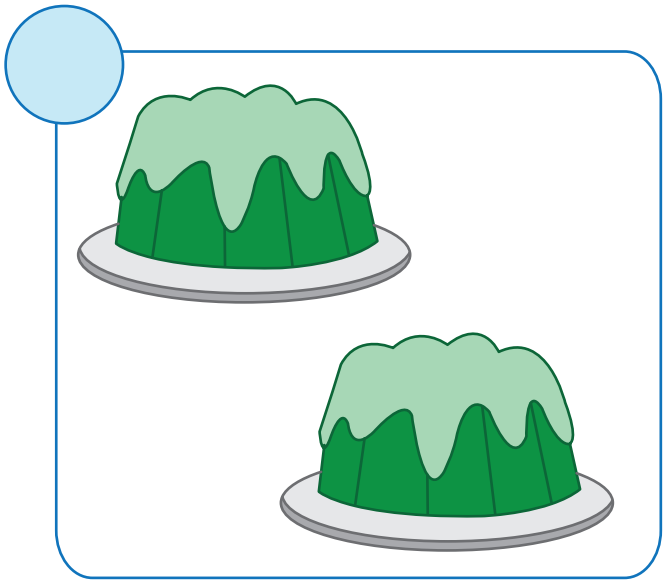

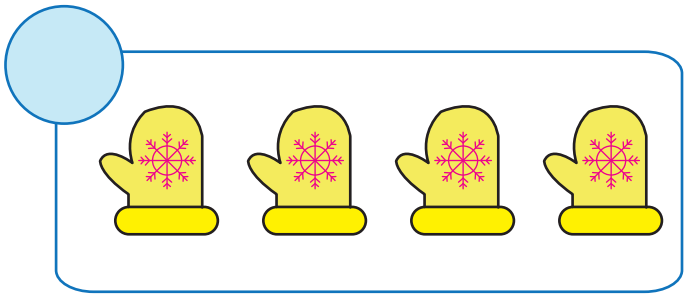

Count the number of objects and write as 'O' if the number of objects are odd or 'E' if even.

ODD OR EVEN

Name _____

Score _____

Answer key

CS:16

Count the number of objects and write as 'O' if the number of objects are odd or 'E' if even.

O

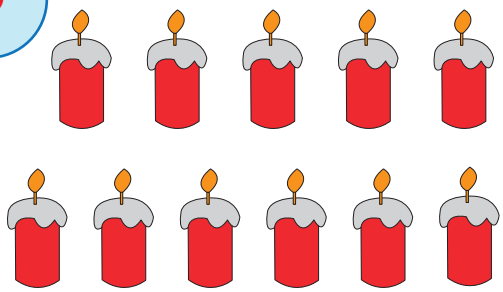

E

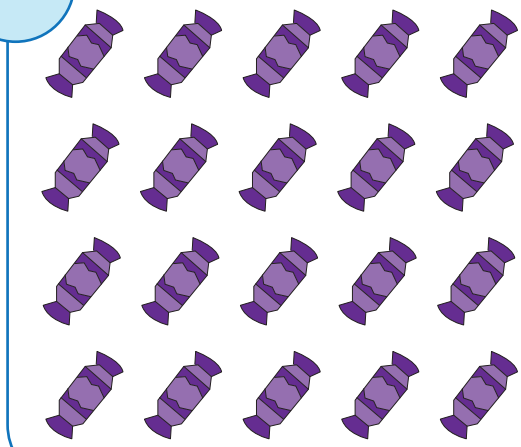

E

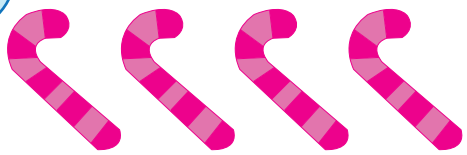

O

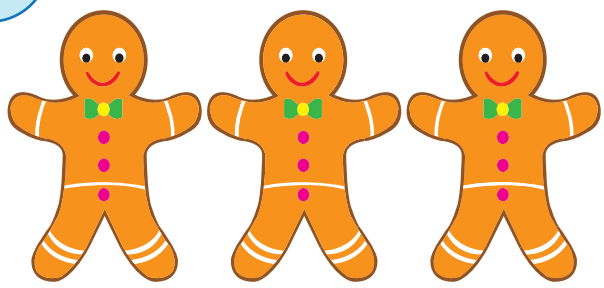

O

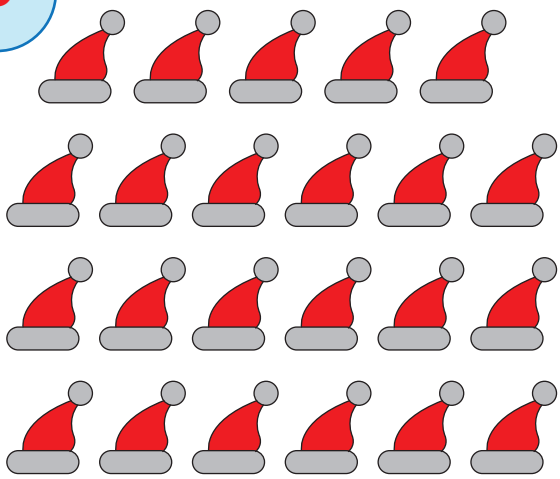

E

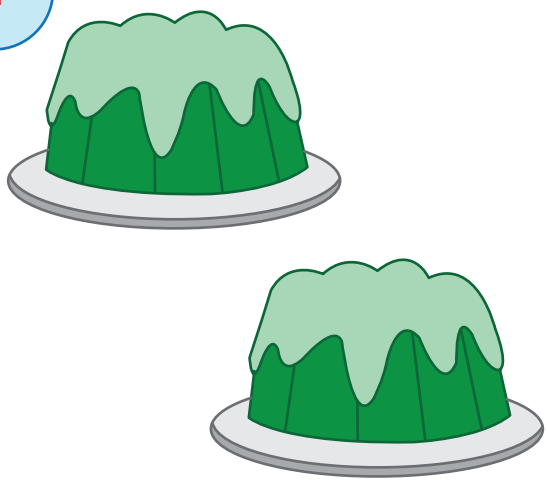

E

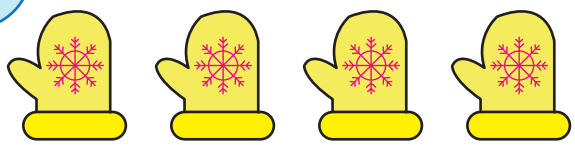