Division Sentence

Name _____

Score _____

CS:14

Complete the division sentence for each model.

1)

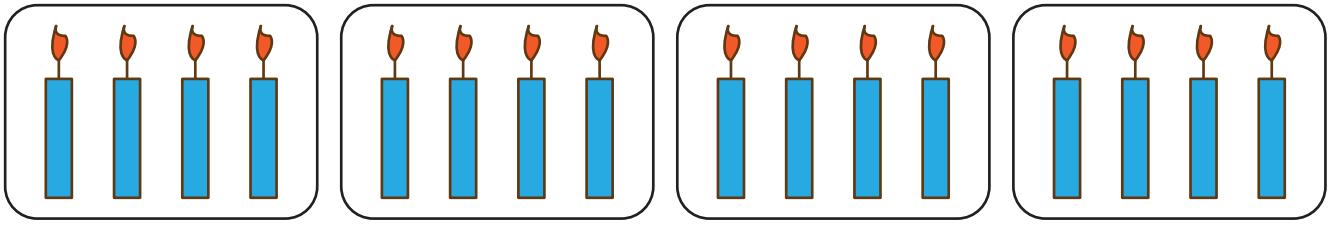

_____ ÷ _____ = _____

2)

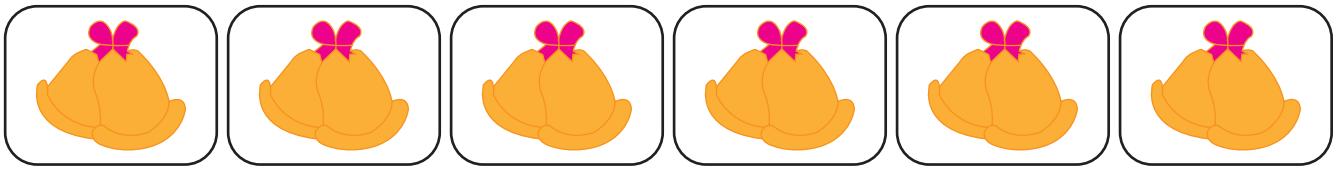

_____ ÷ _____ = _____

3)

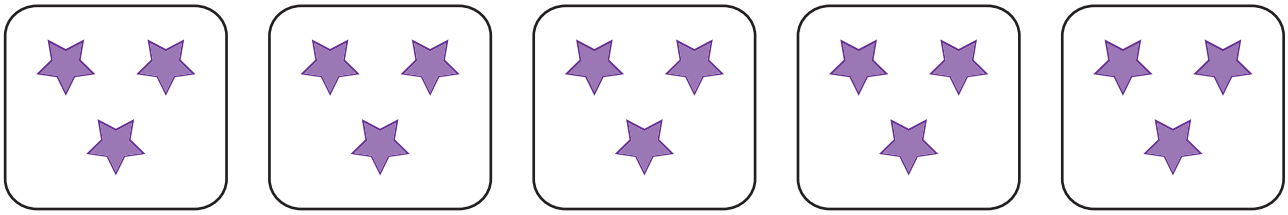

_____ ÷ _____ = _____

4)

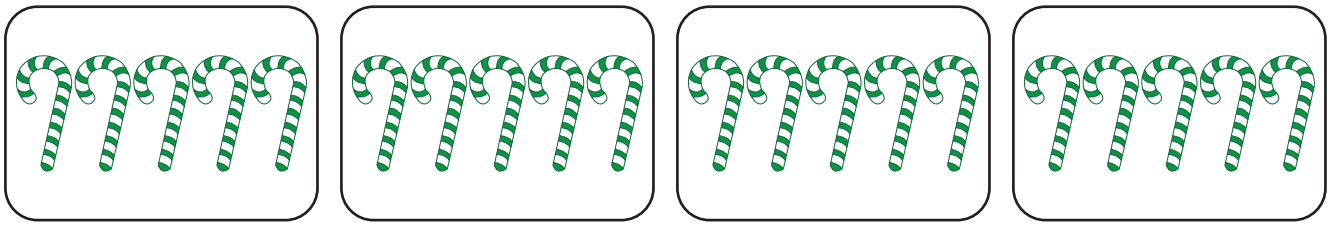

_____ ÷ _____ = _____

Division Sentence

Name _____

Score _____

Answer key

CS:14

Complete the division sentence for each model.

1)

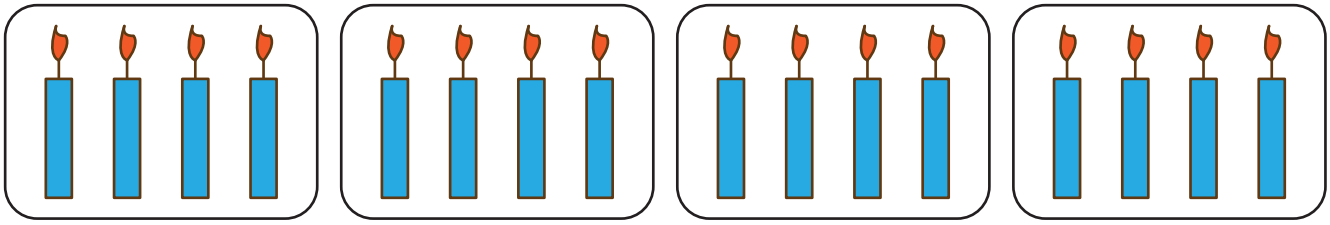

16 ÷ 4 = 4

2)

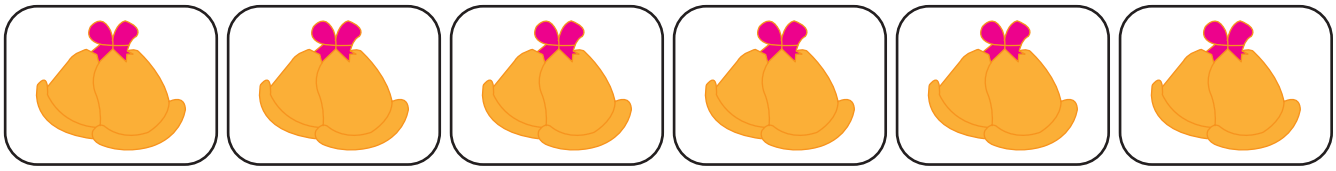

12 ÷ 2 = 6

3)

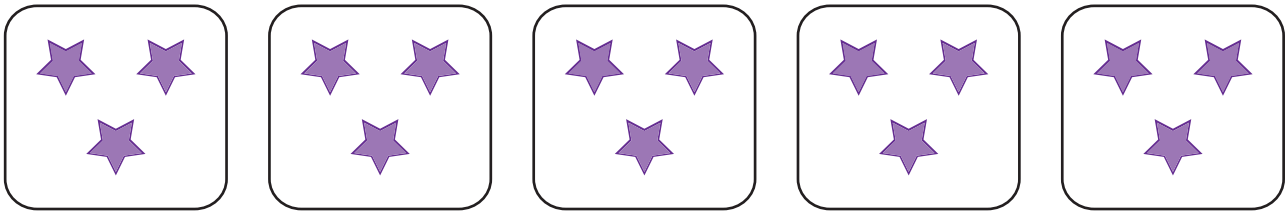

15 ÷ 3 = 5

4)

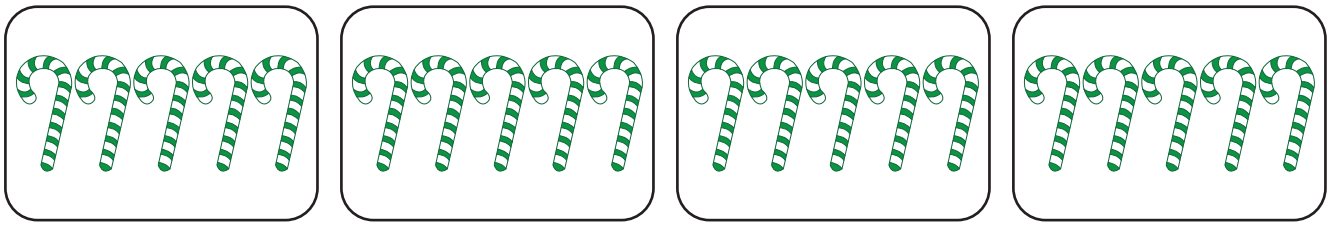

20 ÷ 5 = 4