



COUNT & MATCH


Name _____

Score _____

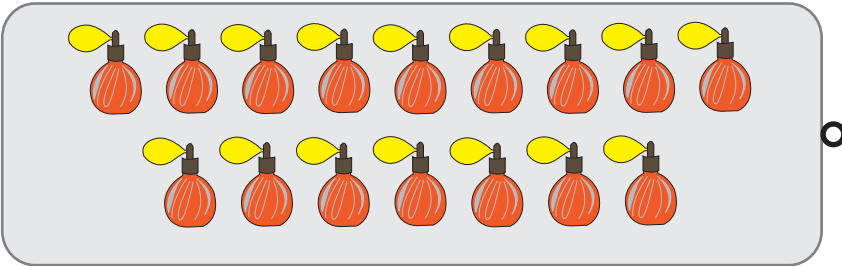
CN:11

Match the following.


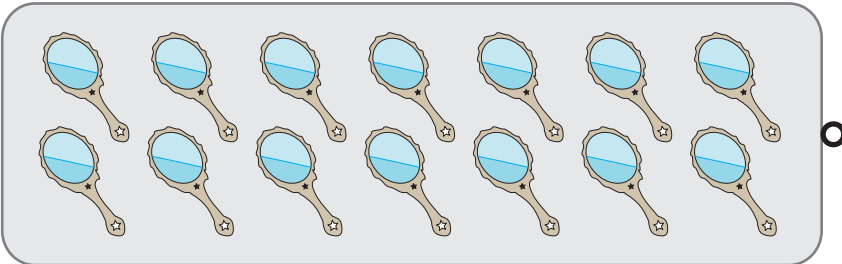
1)



2)



3)



4)



5)





COUNT & MATCH



Name _____



Score _____

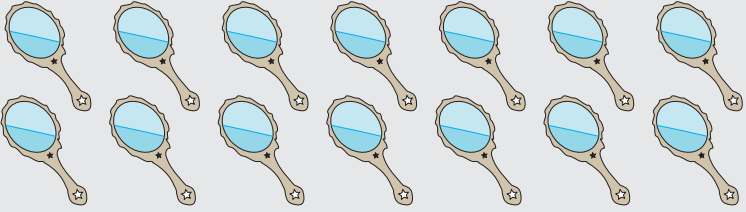

Answer key

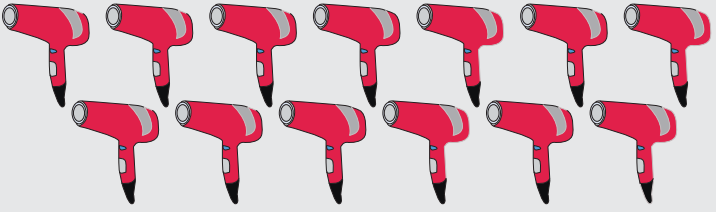
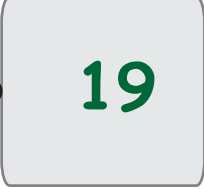
CN:11



Match the following.

1)  

2)  

3)  

4)  

5)  

Red lines connect the boxes to their corresponding numbers: 1 to 11, 2 to 13, 3 to 19, 4 to 14, and 5 to 16.