



COUNT & MATCH

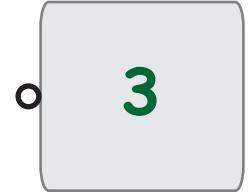

Name _____

Score _____

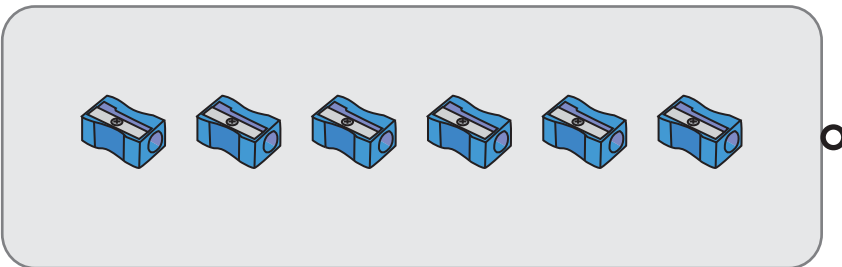
CN:10

Match the following.

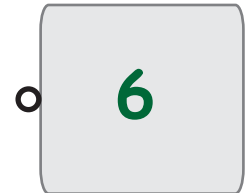
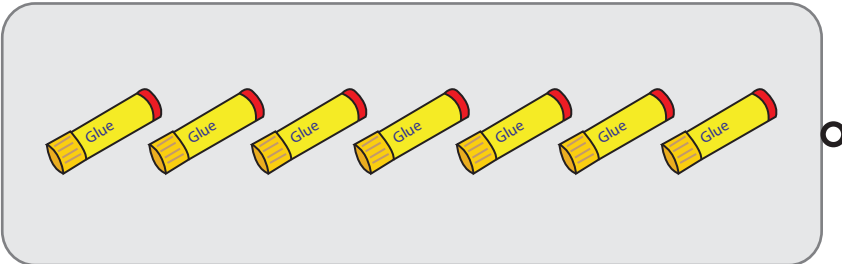
1)



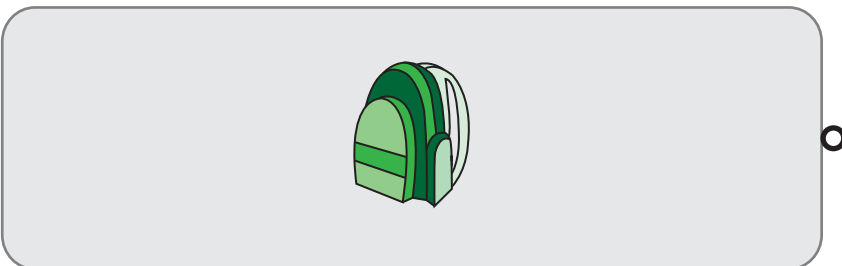
2)



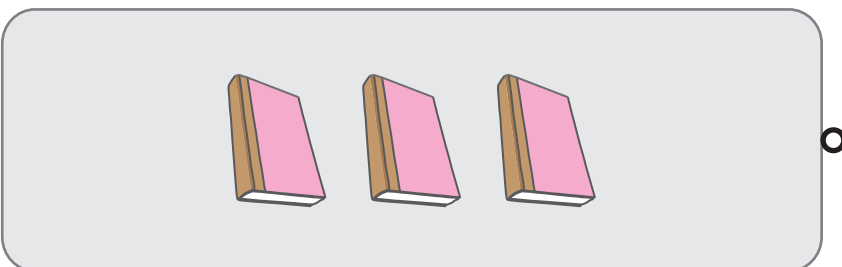
3)



4)



5)





COUNT & MATCH



Name _____

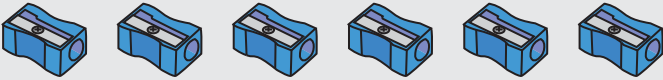

Score _____



Answer key



CN:10



Match the following.

1)  

2)  

3)  

4)  

5)  

The image shows a matching exercise with five numbered items on the left and five numbered boxes on the right. Red lines connect the items to their corresponding numbers: 1) 9 pencils to 9, 2) 6 sharpeners to 6, 3) 7 glue sticks to 7, 4) 1 backpack to 1, and 5) 3 books to 3.