Counting & Cardinality

Name _____

Score _____

CN:03

Count the number of objects and write them down.

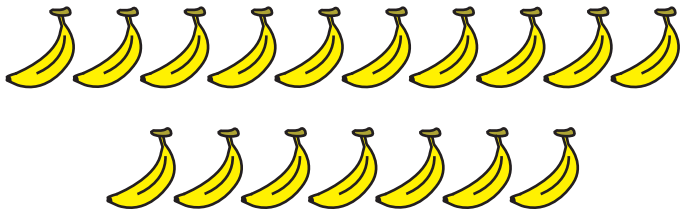	
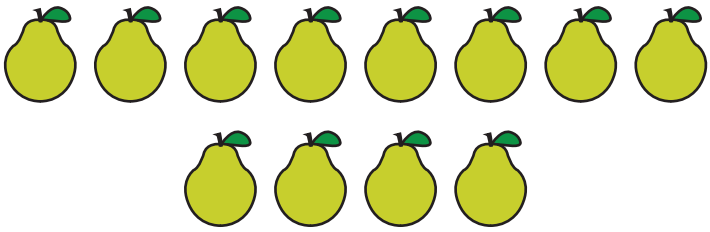	
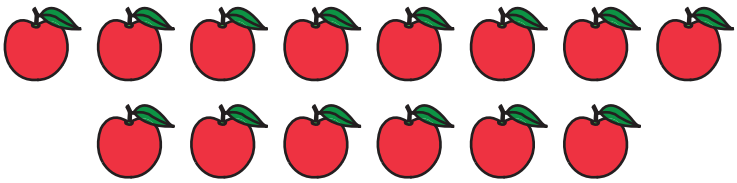	
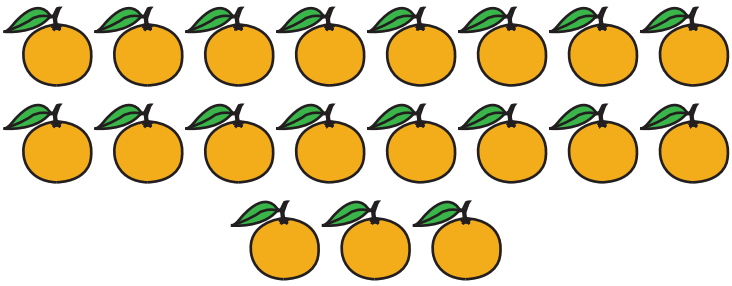	
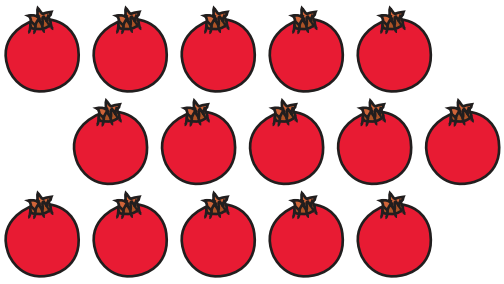	

Counting & Cardinality

Name _____

Score _____

Answer key

CN:03

Count the number of objects and write them down.

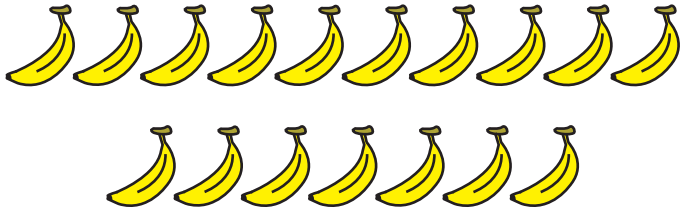	17
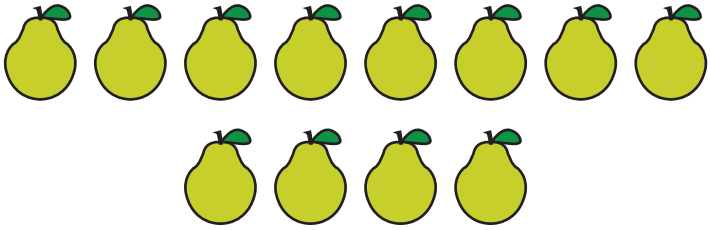	12
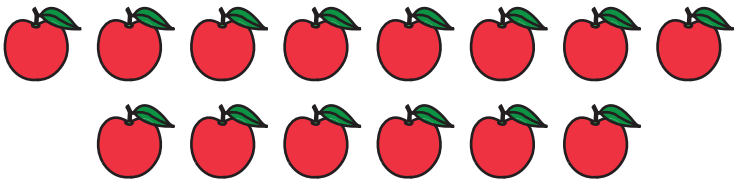	14
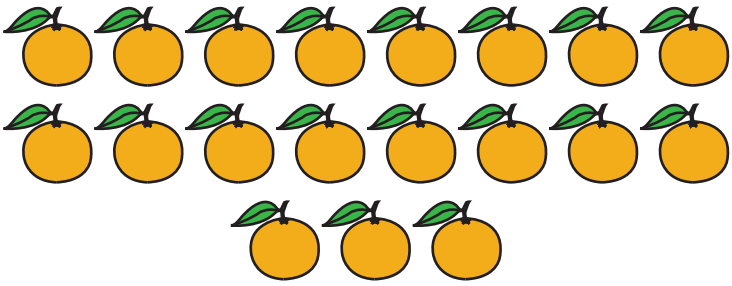	19
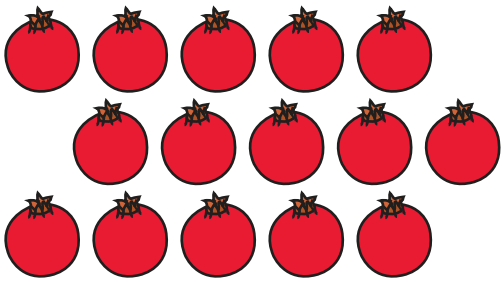	15