COMPARING NUMBERS

Name _____

Score _____

CN:27

Count the shapes and compare them using the correct symbol (>,< and =).

1)

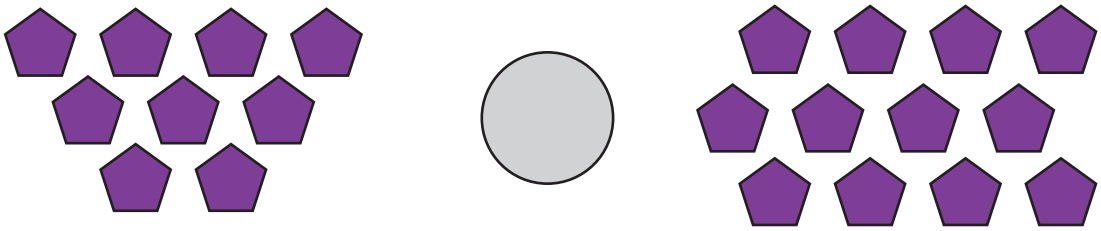

2)

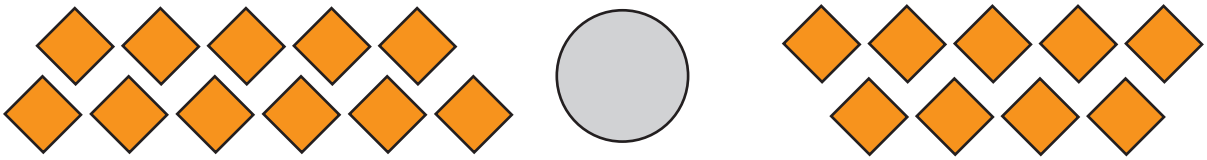

3)

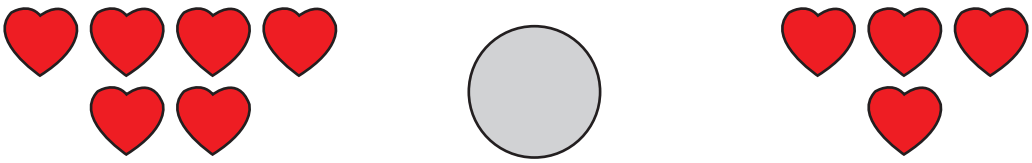

4)

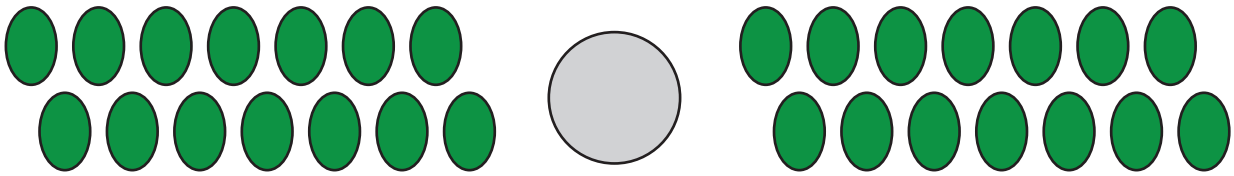

5)

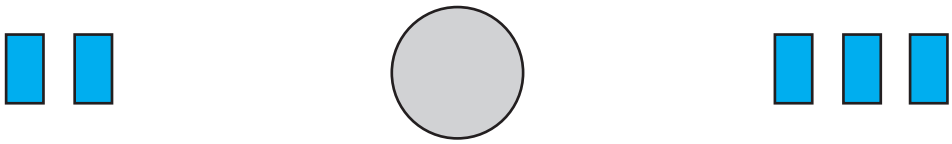

COMPARING NUMBERS

Name _____

Score _____

Answer key

CN:27

Count the shapes and compare them using the correct symbol (>,< and =).

1) 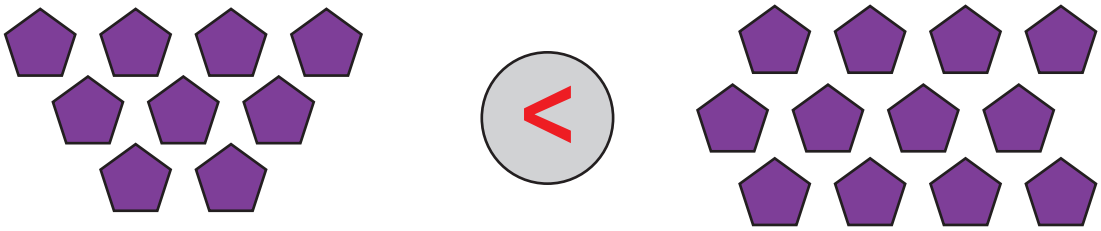

2) 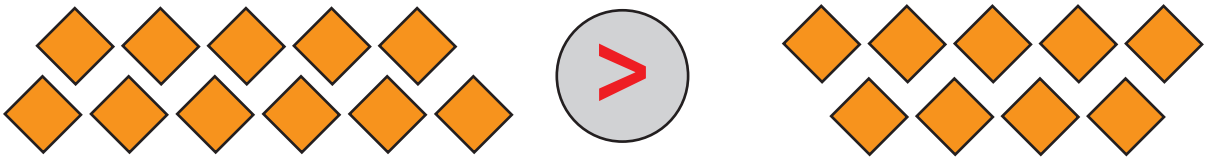

3) 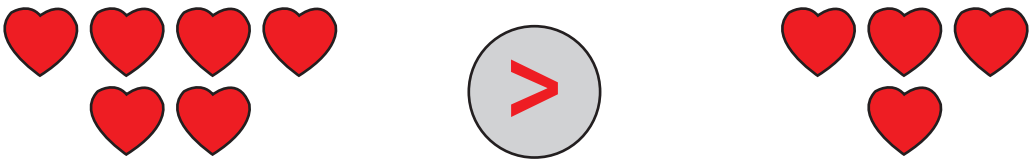

4) 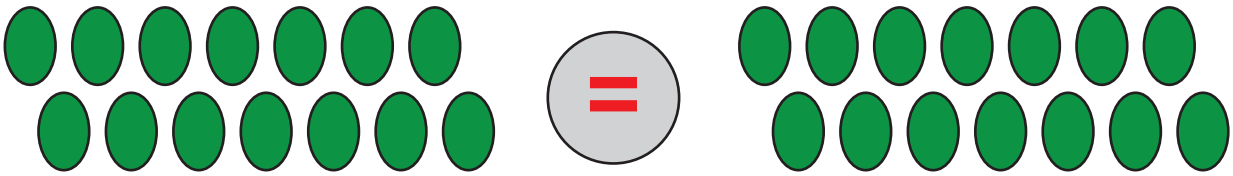

5) 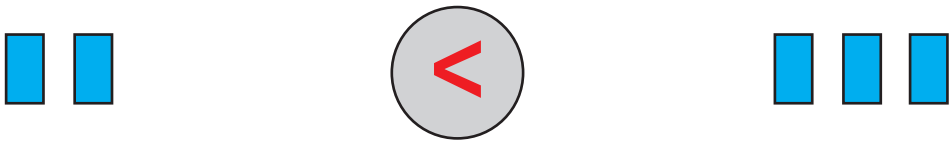