DECOMPOSING 2-D SHAPES

Name _____

Score _____

CD:12

Decompose each shape into four standard or regular shapes. (Answers may vary)

1)

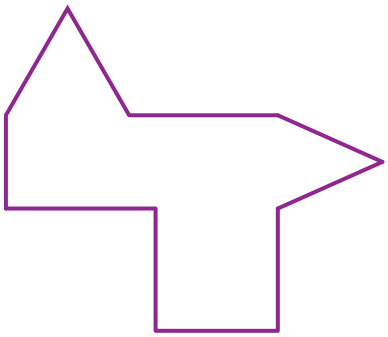

5)

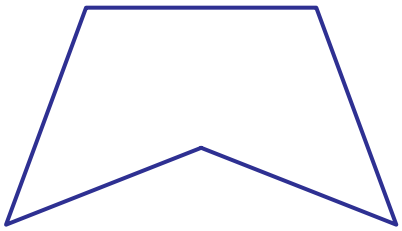

2)

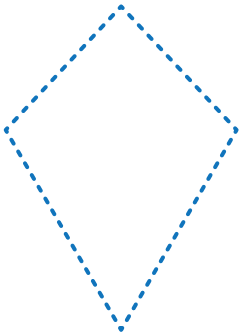

6)

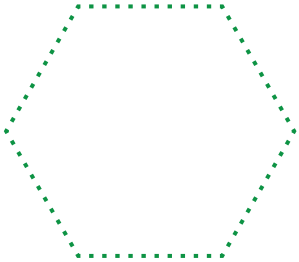

3)

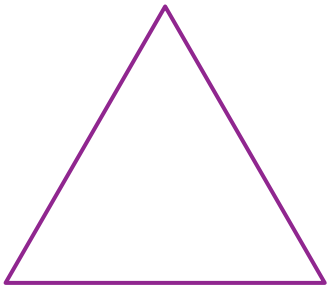

7)

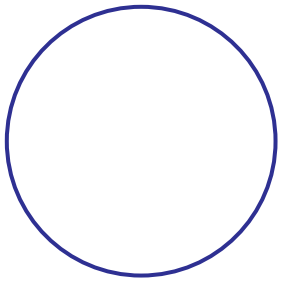

4)

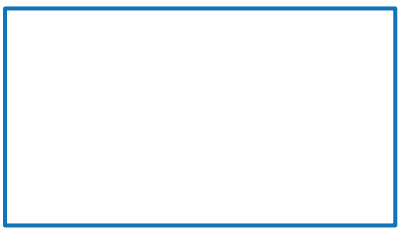

8)

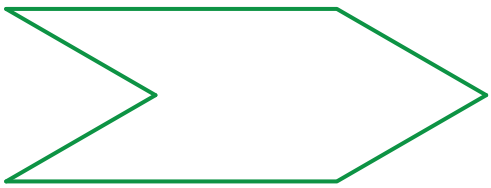

DECOMPOSING 2-D SHAPES

Name _____

Score _____

Answer key

CD:12

Decompose each shape into four standard or regular shapes. (Answers may vary)

1)

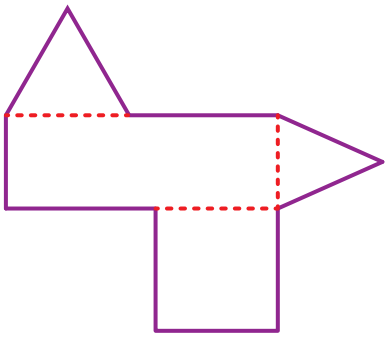

5)

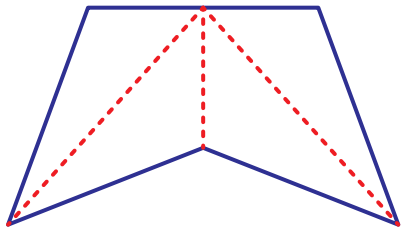

2)

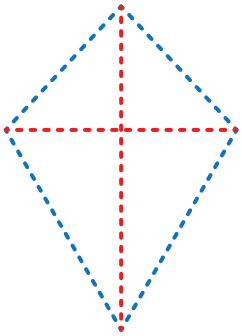

6)

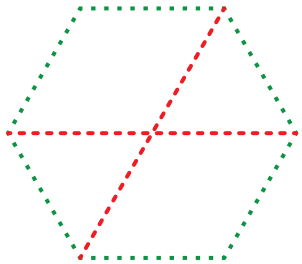

3)

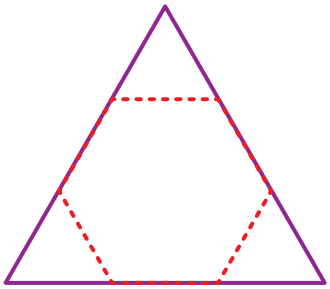

7)

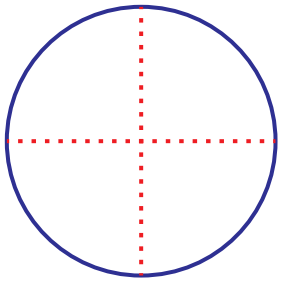

4)

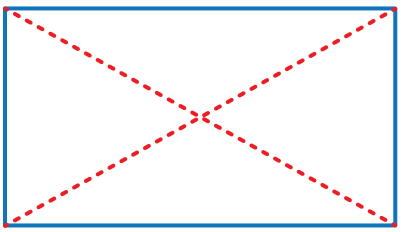

8)

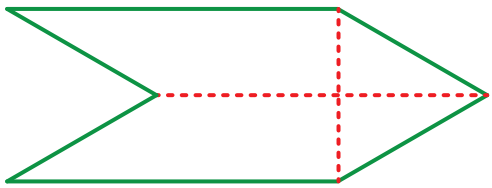